Kindergarten

Daily Math Practice Worksheets

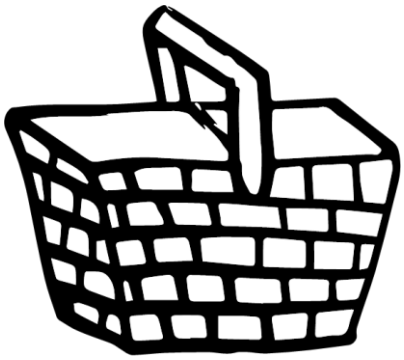

Thank you for downloading this free book!

For questions, corrections, or comments please email:

miniaturemasterminds@gmail.com

Miniature Masterminds

miniaturemasterminds.com

The Number One

Name: _____ Date: _____

Practice writing the number one.

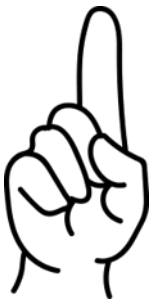

How Many Fingers?

Trace the word.

one

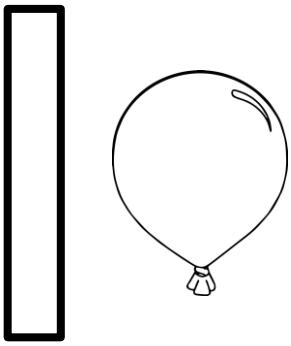

Color the correct number of items.

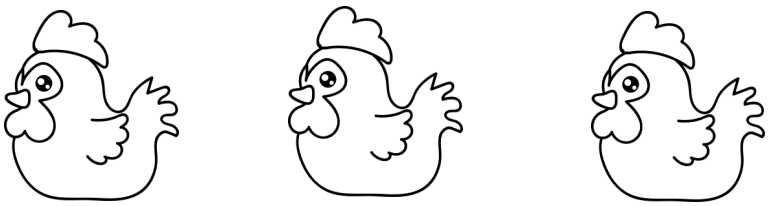

Color one chicken.

Review.

The Number Two

Name: _____ Date: _____

Practice writing the number.

2 2

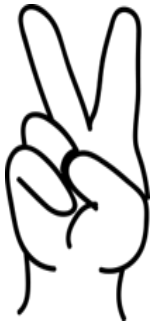

How Many Fingers?

Trace the word.

two

2

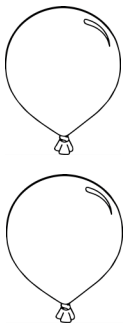

Color the correct number of items.

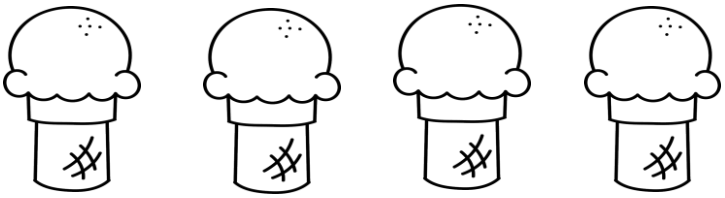

Color two ice creams.

Review.

2

The Number Three

Name: _____ Date: _____

Practice writing the number.

3 3

3 3

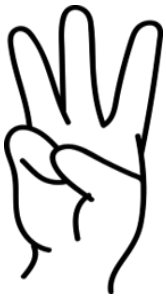

How Many Fingers?

Trace the word.

three

3

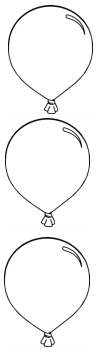

Color the correct number of items.

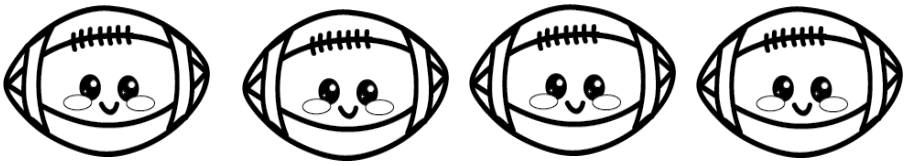

Color three footballs.

Review.

1 2 3

The Number Four

Name: _____ Date: _____

Practice writing the number.

4 4

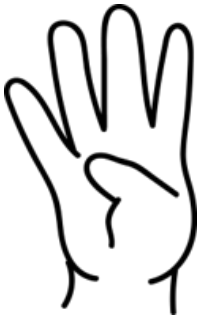

How Many Fingers?

Trace the word.

four

4

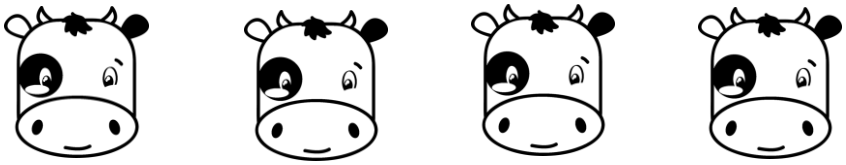

Color the correct number of items.

Review.

1 2 3 4

The Number Five

Name: _____ Date: _____

Practice writing the number.

5 5

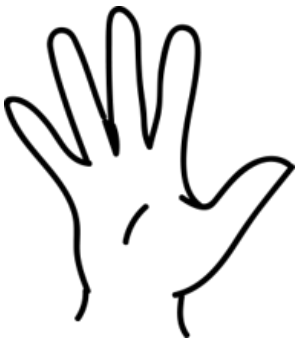

How Many Fingers?

Trace the word.

five

5

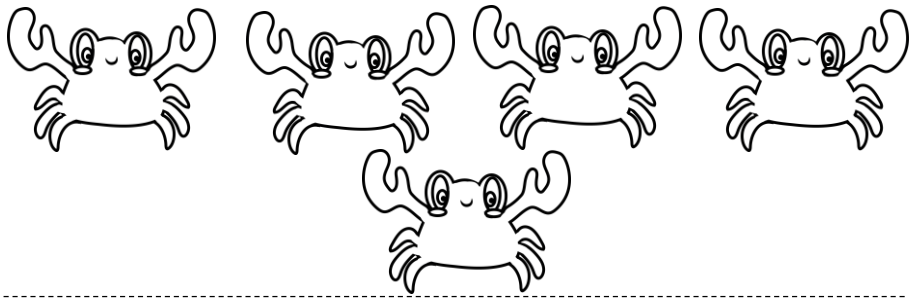

Color the correct number of items.

Review.

1 2 3 4 5

The Number Six

Name: _____ Date: _____

Practice writing the number.

6 6

Draw six circles.

Trace the word.

six

6

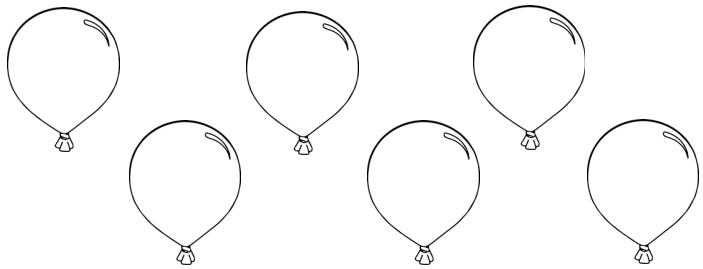

Count the images. Color them red.

Review.

1 2 3 4 5 6

The Number Seven

Name: _____ Date: _____

Practice writing the number.

7 7

Draw seven circles.

Trace the word.

seven

7

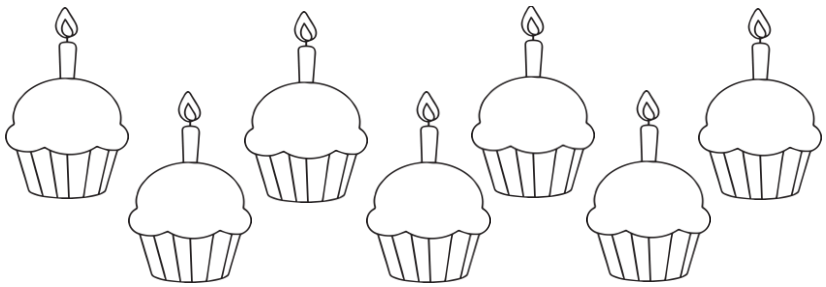

Count the images. Color them.

Review.

1 2 3 4 5 6 7

The Number Eight

Name: _____ Date: _____

Practice writing the number.

8 8

8 8

Draw eight squares. □

Trace the word.

eight

8

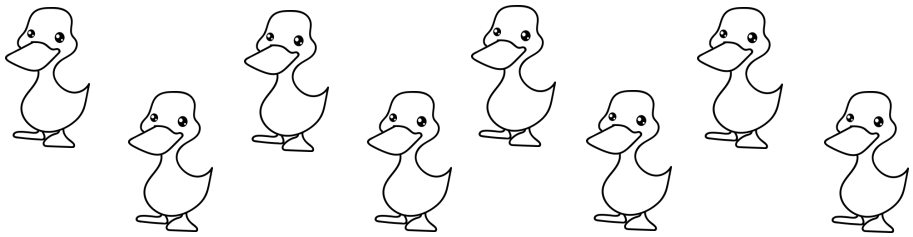

Count the images. Color them green.

Review.

1 2 3 4 5 6 7 8

The Number Nine

Name: _____ Date: _____

Practice writing the number.

9 9

Draw nine squares.

Trace the word.

nine

9

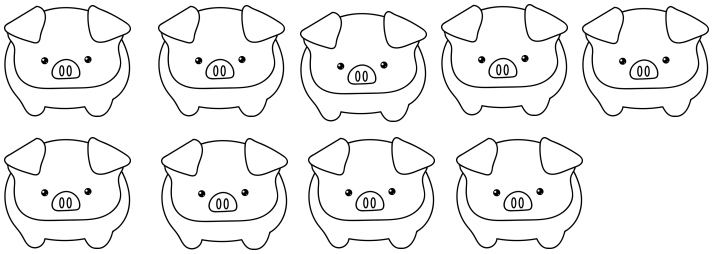

Count the images. Color them pink.

Review.

1 2 3 4 5 6 7 8

9

The Number Ten

Name: _____ Date: _____

Practice writing the number.

10 10

circle

Trace the word.

ten

10

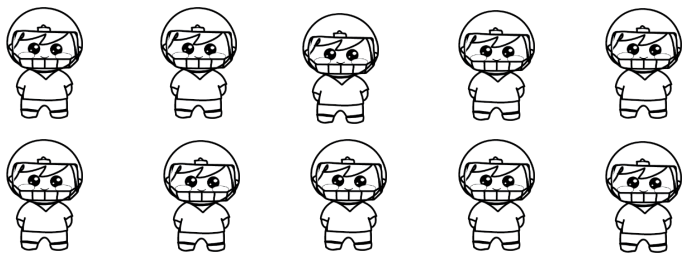

Count and color the images.

Review.

1 2 3 4 5 6 7 8

9 10

The Number Eleven

Name: _____ Date: _____

Practice writing the number.

11 11

square

Trace the word.

eleven

11 11

Count and color the images.

Review.

1 2 3 4 5 6 7 8

9 10 11

The Number Twelve

Name: _____ Date: _____

Practice writing the number.

12 12

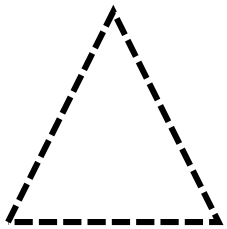

triangle

Trace the word.

twelve

12

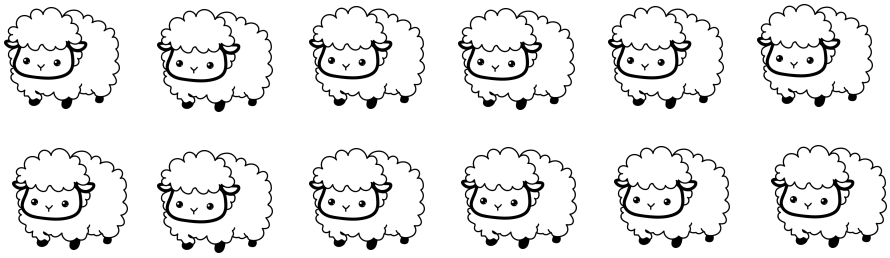

Count and color the images.

Review.

1 2 3 4 5 6 7 8

9 10 11 12

The Number Thirteen

Name: _____ Date: _____

Practice writing the number.

13 13

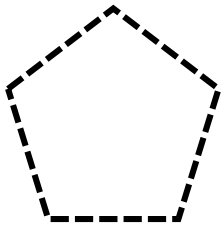

pentagon

Trace the word.

thirteen

13

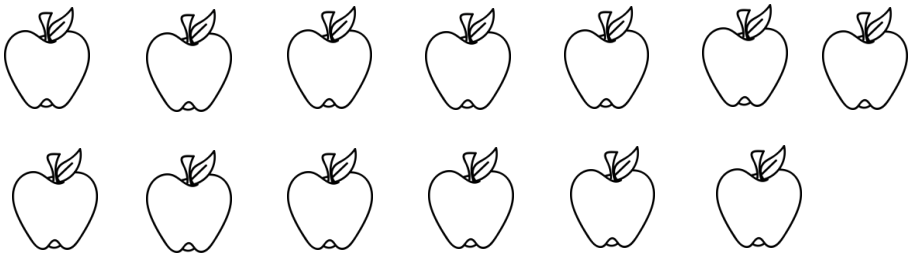

Count and color the images.

Review.

1 2 3 4 5 6 7 8

9 10 11 12 13

The Number Fourteen

Name: _____ Date: _____

Practice writing the number.

14 14

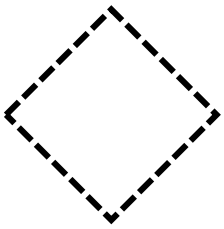

diamond

Trace the word.

fourteen

14

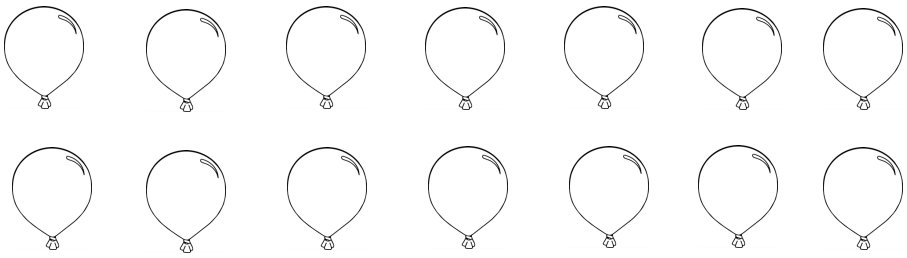

Count and color the images.

Review.

1 2 3 4 5 6 7 8

9 10 11 12 13 14

The Number Fifteen

Name: _____ Date: _____

Practice writing the number.

15 15

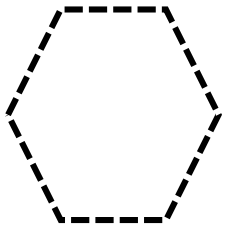

hexagon

Trace the word.

fifteen

15

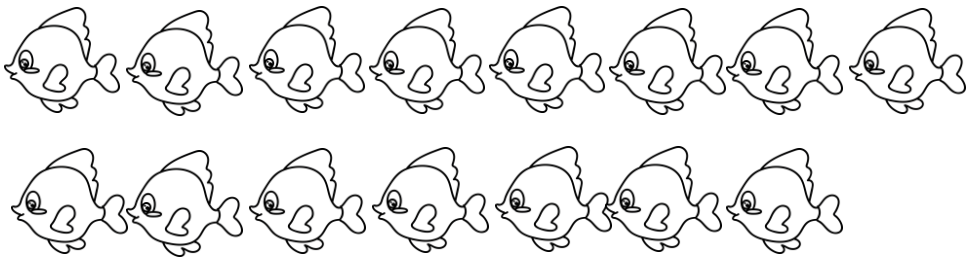

Count and color the images.

Review.

1 2 3 4 5 6 7 8

9 10 11 12 13 14 15

The Number Sixteen

Name: _____ Date: _____

Practice writing the number.

16 16

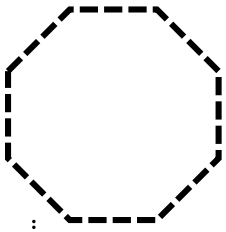

octagon

Trace the word.

sixteen

16

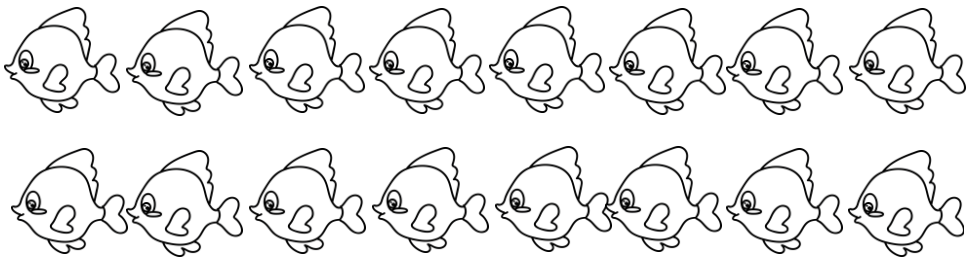

Count and color the images.

Review.

9 10 11 12 13 14 15

16

The Number Seventeen

Name: _____ Date: _____

Practice writing the number.

17 17

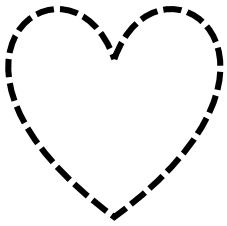

heart

Trace the word.

seventeen

17

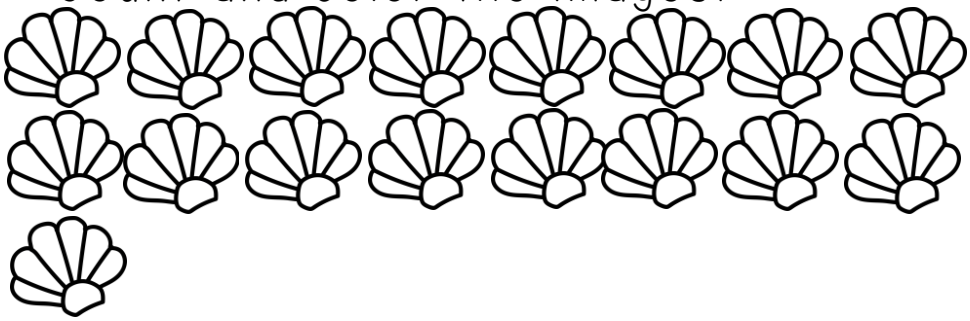

Count and color the images.

Review.

9 10 11 12 13 14 15

16 17

The Number Eighteen

Name: _____ Date: _____

Practice writing the number.

18 18

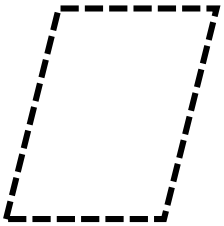

parallelogram

Trace the word.

eighteen

18

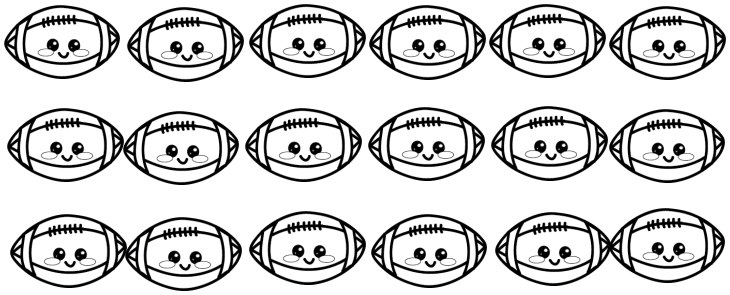

Count and color the images.

Review.

9 10 11 12 13 14 15

16 17 18

The Number Nineteen

Name: _____ Date: _____

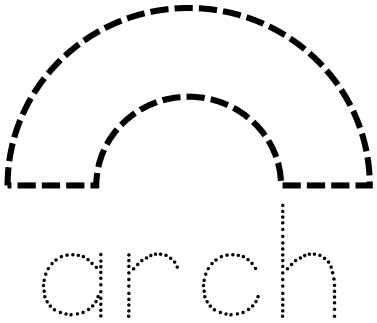

Practice writing the number.

19 19

Trace the word.

nineteen

19

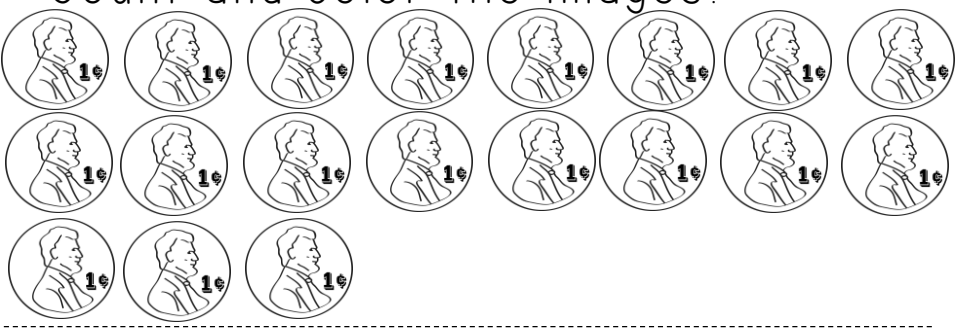

Count and color the images.

Review.

9 10 11 12 13 14 15

16 17 18 19

The Number Twenty

Name: _____ Date: _____

Practice writing the number.

20 20

rectangle

Trace the word.

twenty

20

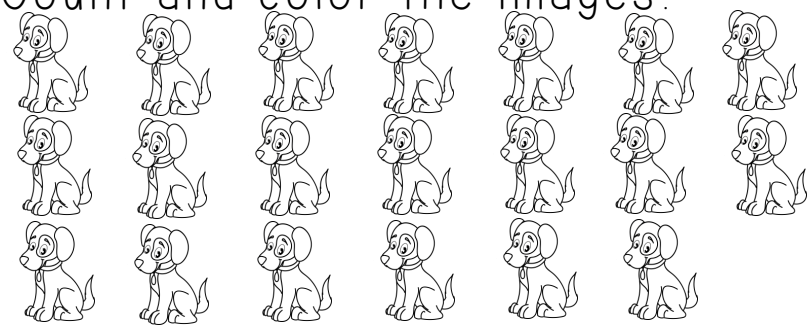

Count and color the images.

Review.

9 10 11 12 13 14 15

16 17 18 19 20

Counting to 10

Name: _____ Date: _____

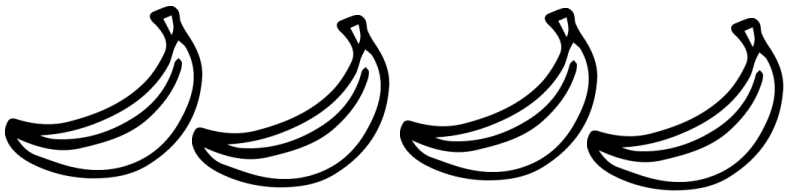

Count the items and write the number.

_____

_____

_____

What comes before?

○ 5

What comes next?

8 ○

Fill in the missing numbers.

1 0 3 0 5 0 6

Review. Draw 10 things.

Counting to 20

Name: _____ Date: _____

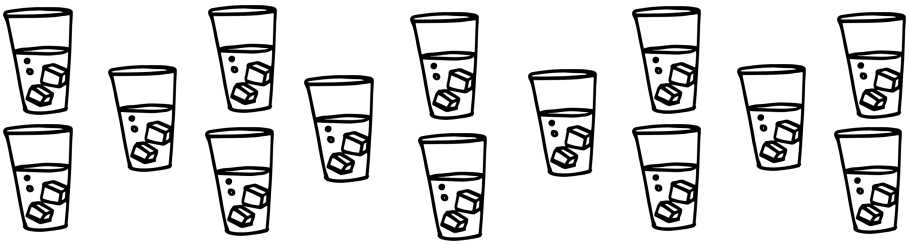

Count the items and write the number.

_____

_____

_____

What comes before?

○ 12

What comes next?

16 ○

Fill in the missing numbers.

10 ○ 13 ○ 15

Review. Draw 20 things.

Number Line to 10

Name: _____ Date: _____

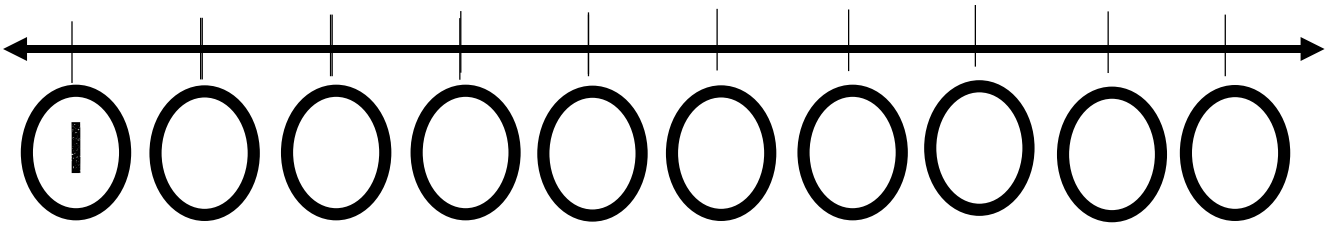

Fill in the number line.

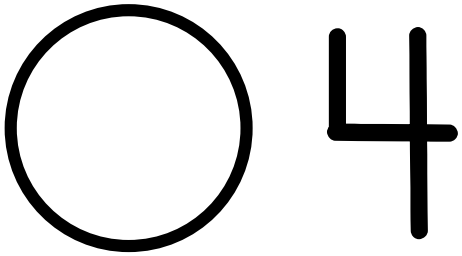

What comes before?

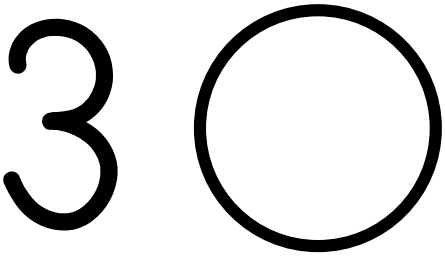

What comes next?

Draw your own number line to 5.

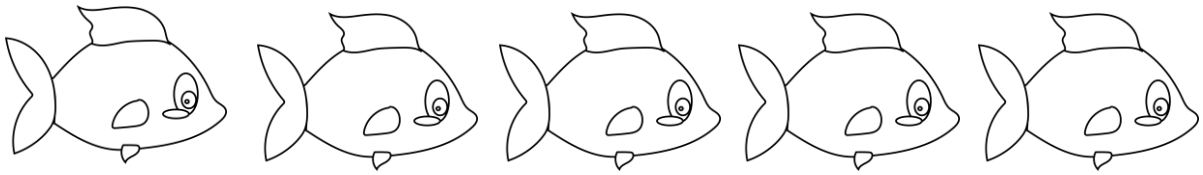

Review. Color 4.

Counting to 10

Name: _____ Date: _____

Count the items circle the correct number.

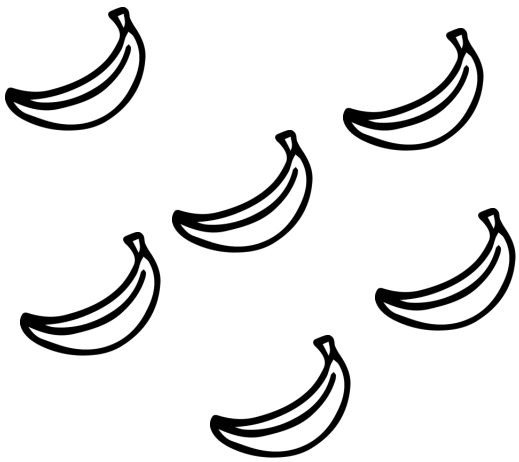

7 5 6

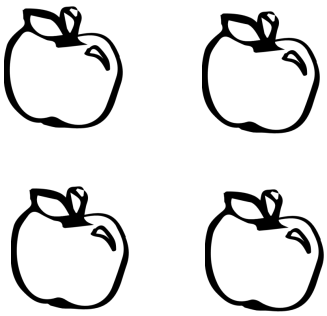

3 5 4

Fill in the missing numbers.

5 ○ 7 ○ 9

Review. Draw 5 bugs.

Counting to 20

Name: _____ Date: _____

Count the items circle the correct number.

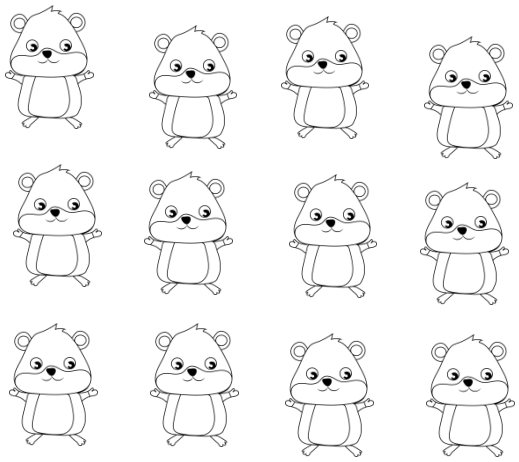

12 11 13

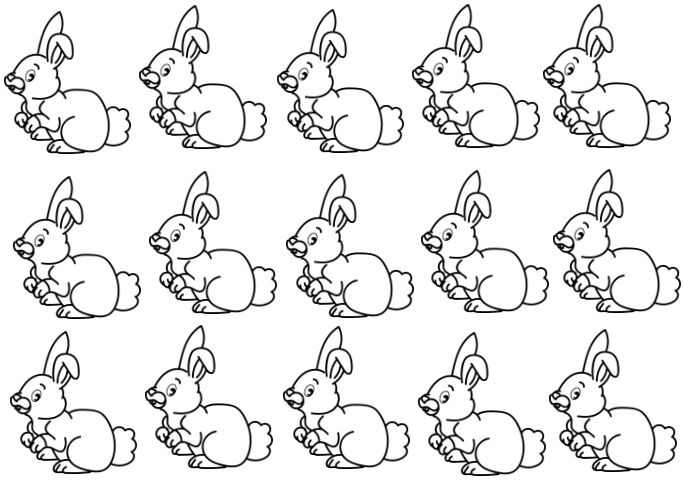

13 15 14

Fill in the missing numbers.

12 O 14 O 16

Review. Trace the numbers.

11 12 13 14

Counting to 20

Name: _____ Date: _____

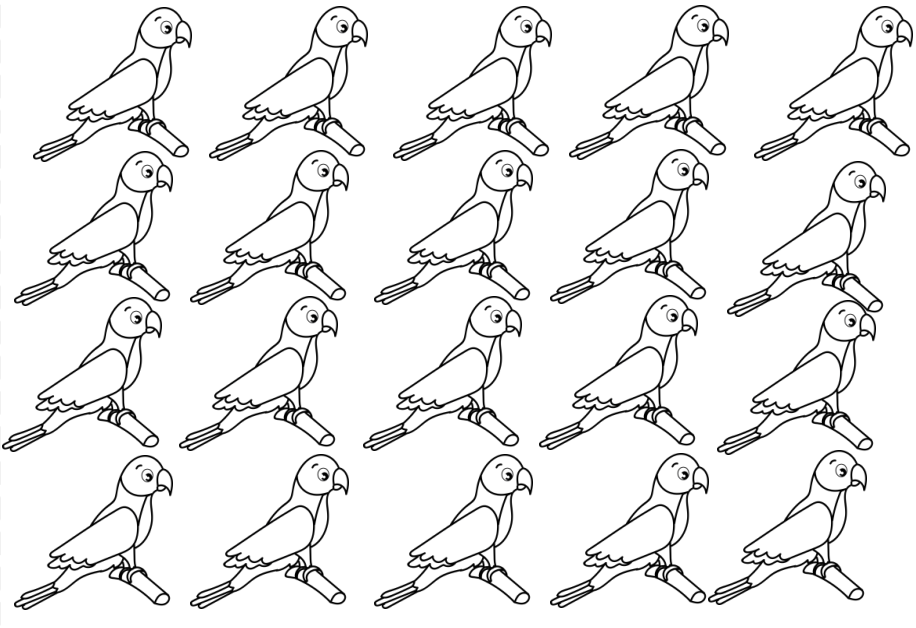

Count the items and trace the number.

20

twenty

Fill in the missing numbers.

16 ○ 18 ○ 20

Review. Trace the numbers.

15 16 17 18

Counting To 30

Name: _____ Date: _____

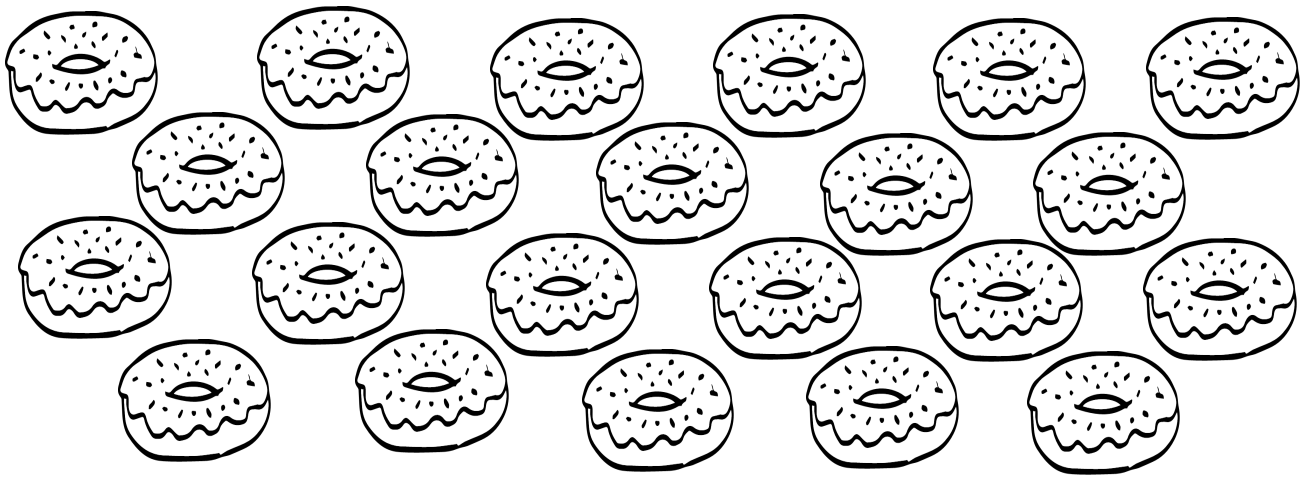

Count the items circle the correct number.

20 21 22 23 24 25 26 27 28 29 30

Fill in the missing numbers.

20 ○ 22 ○ 24

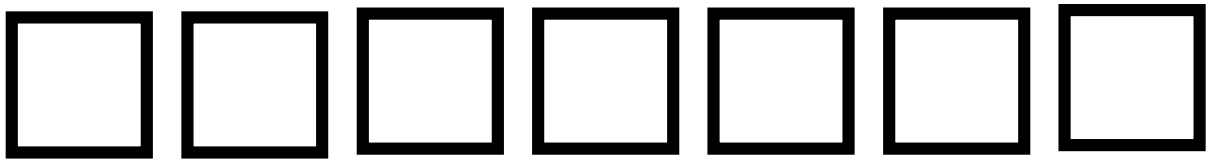

Review. Count the squares to yourself.

Counting to 40

Name: _____ Date: _____

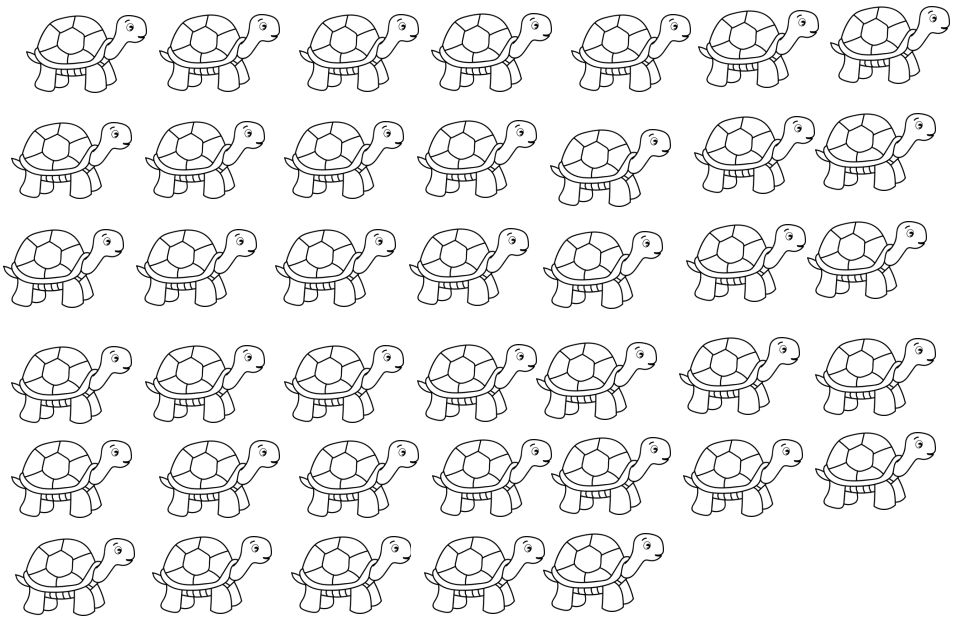

Count the items and trace the number.

40

forty

Fill in the missing numbers.

30 ○ 32 ○ 34

Review. Trace the numbers.

35 36 37 38 39

Counting to 50

Name: _____ Date: _____

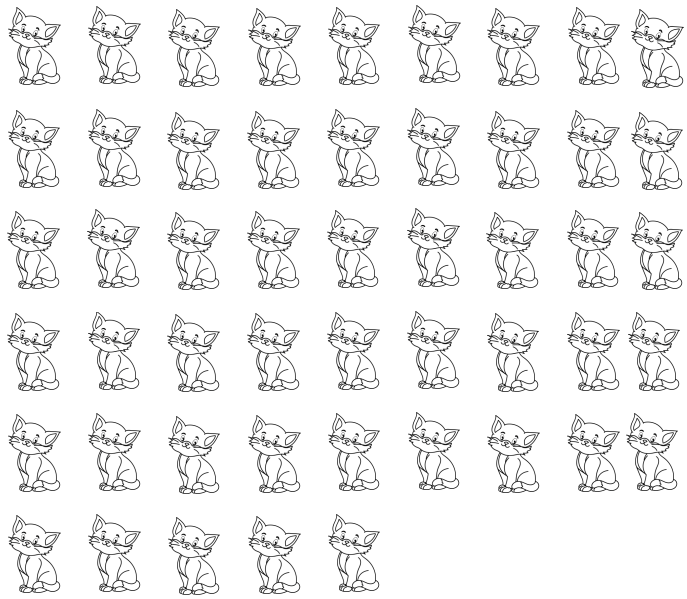

Count the items and trace the number.

50

fifty

Fill in the missing numbers.

41 43 45

Review. Trace the numbers.

46 47 48 49 50

Counting to 60

Name: _____ Date: _____

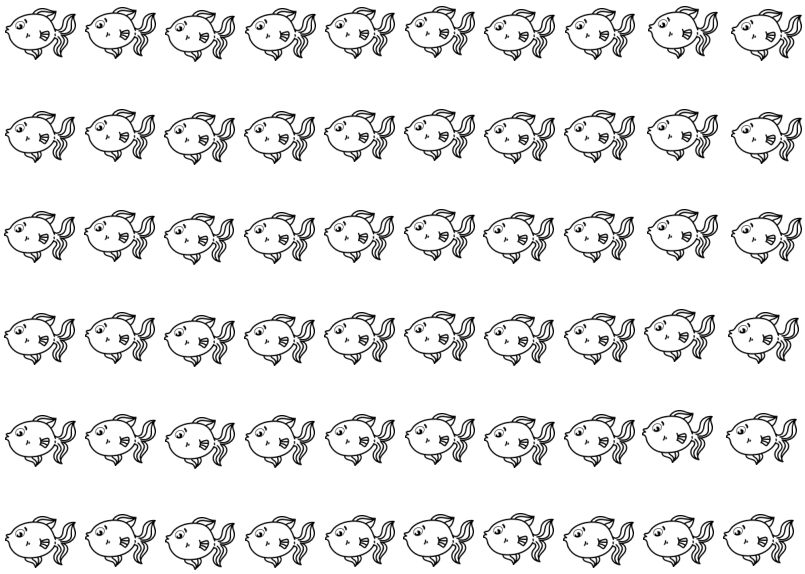

60

sixty

Fill in the missing numbers.

52 0 54 0 56

Review. Trace the numbers.

56 57 58 59 60

Counting to 70

Name: _____ Date: _____

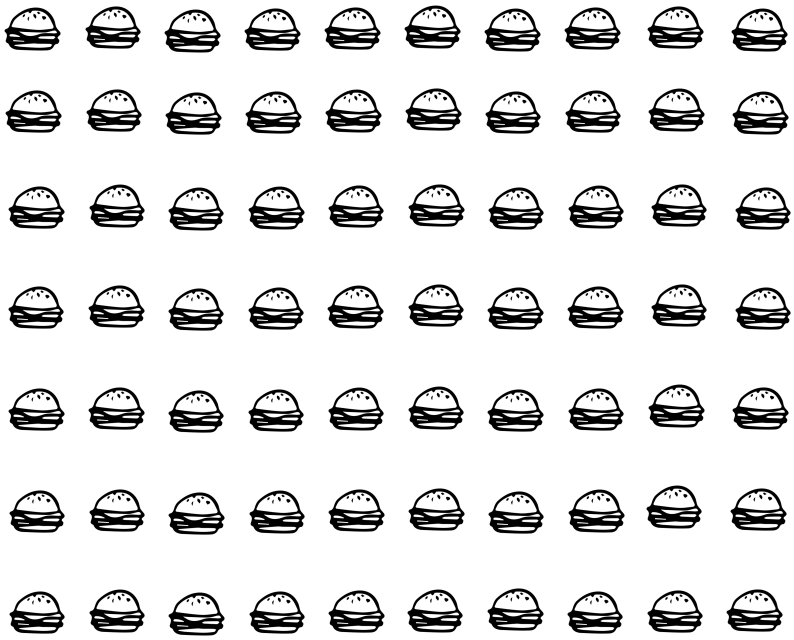

70

seventy

Fill in the missing numbers.

62 ○ 64 ○ 66

Review. Trace the numbers.

66 67 68 69 70

Counting to 80

Name: _____ Date: _____

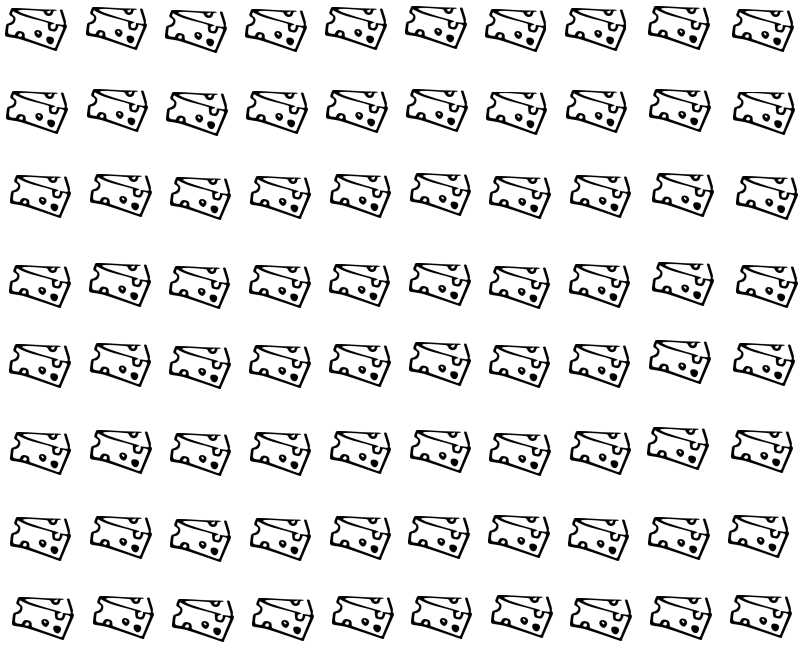

80

eighty

Fill in the missing numbers.

75 ○ 77 ○ 79

Review. Trace the numbers.

71 72 73 74 75

Counting to 90

Name: _____ Date: _____

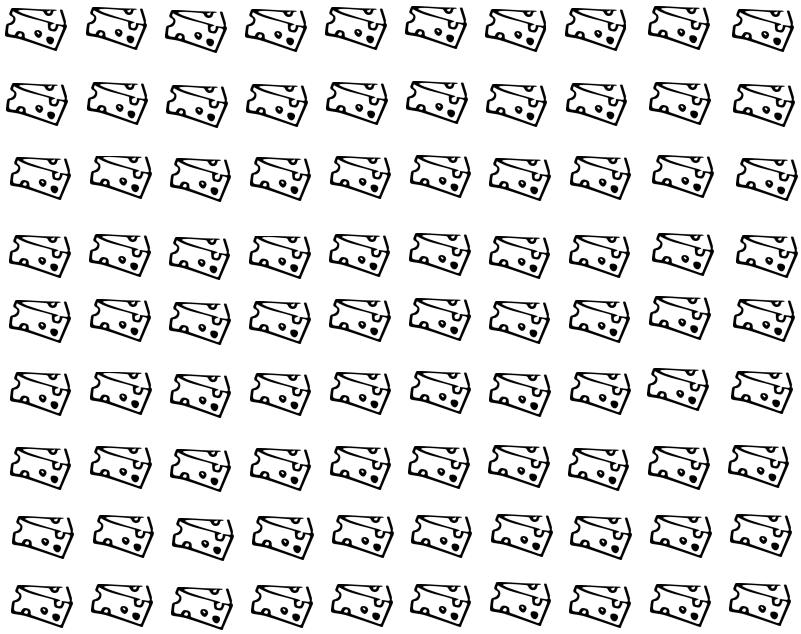

90

ninety

Fill in the missing numbers.

81 ◯ 83 ◯ 85

Review. Trace the numbers.

86 87 88 89 90

Counting to 100

Name: _____ Date: _____

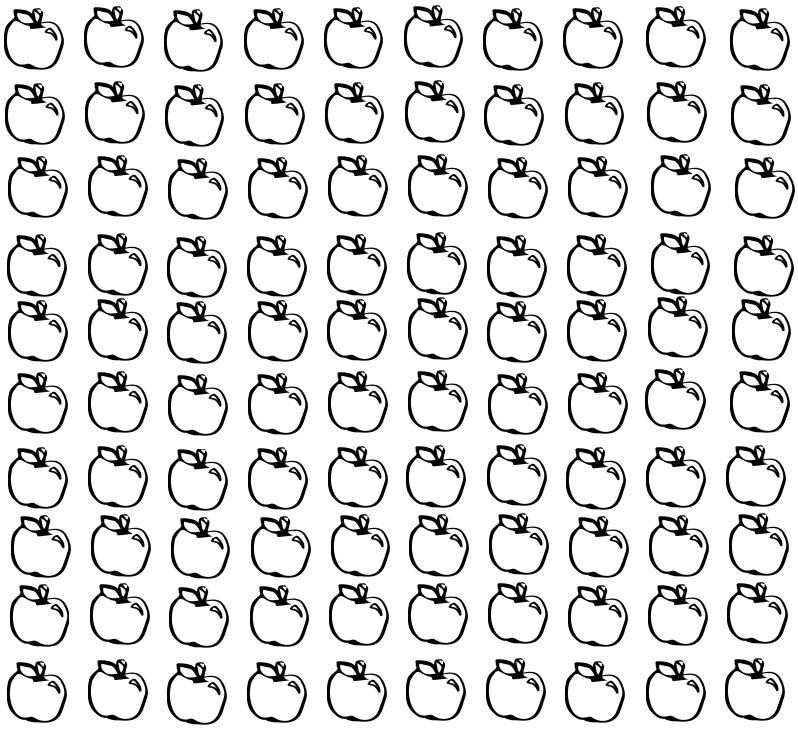

100

one hundred

Fill in the missing numbers.

91 ◯ 93 ◯ 95

Review. Trace the numbers.

96 97 98 99 100

Counting To 50

Name: _____ Date: _____

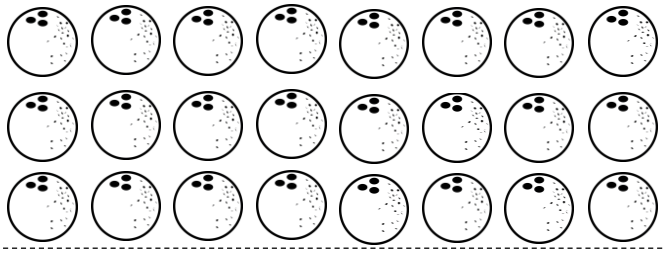

Count the items and write the number.

_____

What comes before?

○30

What comes next?

43○

Write in the boxes 10 more and 10 less.

□ 15 □

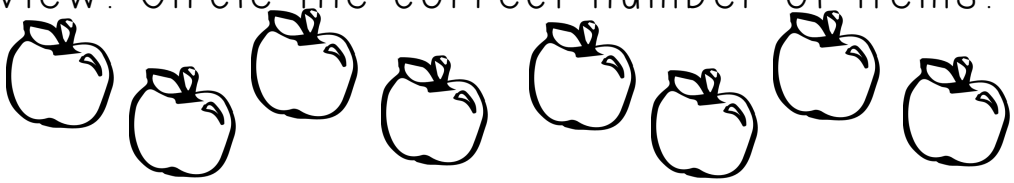

Review. Circle the correct number of items.

7 8 9

Counting to 100

Name: _____ Date: _____

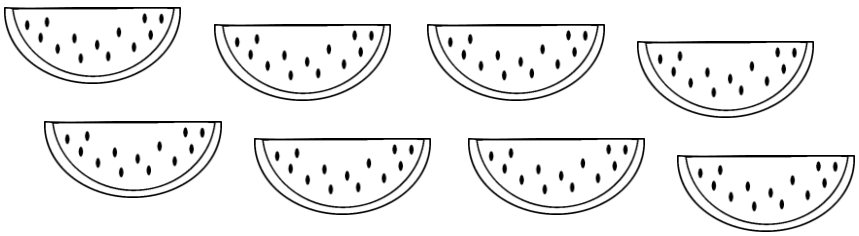

Count the items and write the number.

_____

What comes before?

○63

What comes next?

75○

Write in the boxes 10 more and 10 less.

□ 88 □

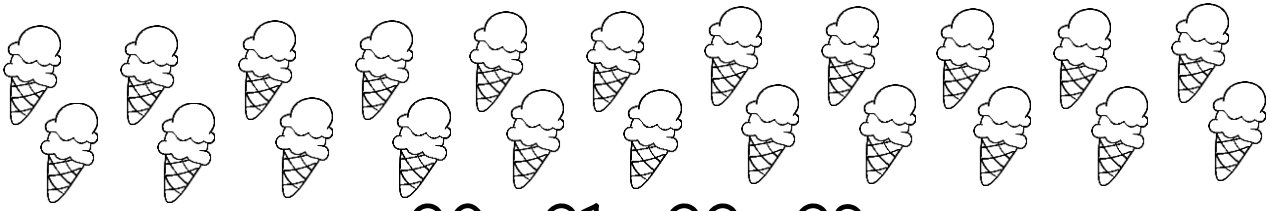

Review. Circle the correct number of items.

20 21 22 23

Counting to 100

Name: _____ Date: _____

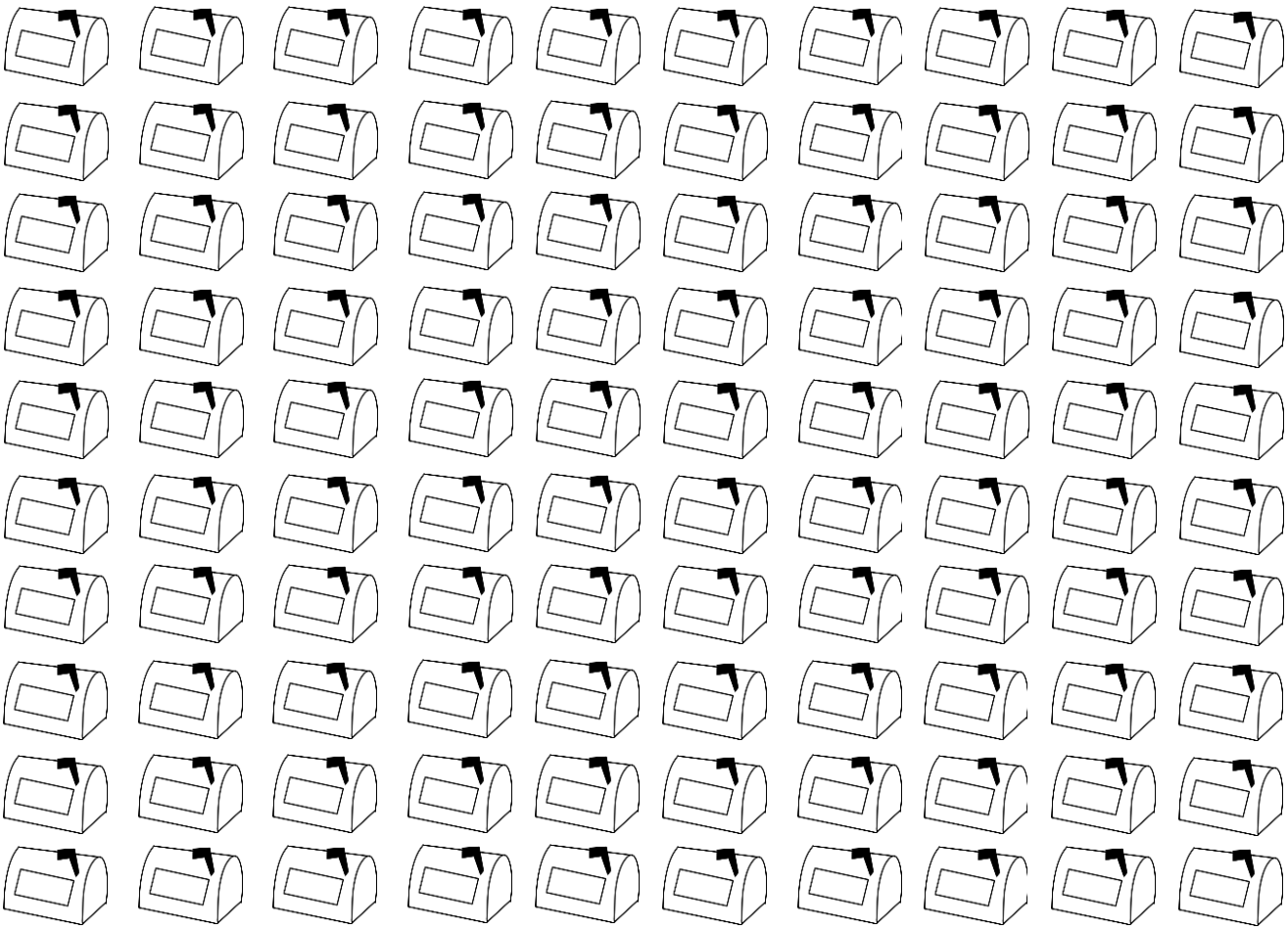

Counting Chart to 100

Name: _____ Date:_____

Finish filling in the 100 chart.

1		3	4	5	6	7		9	10
11	12	13		15	16		18	19	20
	22	23	24		26	27		29	30
31	32		34	35	36	37			
41		43	44	45		47	48	49	50
51		53	54	55		57	58	59	60
61	62		64	65	66	67	68		70
	72	73		75	76		78	79	
81	82	83	84		86	87	88	89	90
91	92		94	95	96			99	100

I Can Count To 100!

1 More and 1 Less

Name: _____ Date: _____

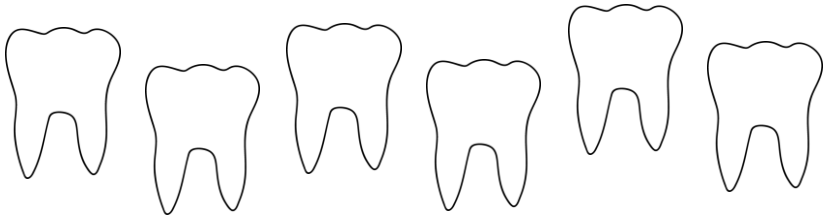

Count the items. Write the number that is one more.

_____

_____

_____

What number is one more?

5 ☐

What number is one less?

3 ☐

Fill in the missing numbers on the number line..

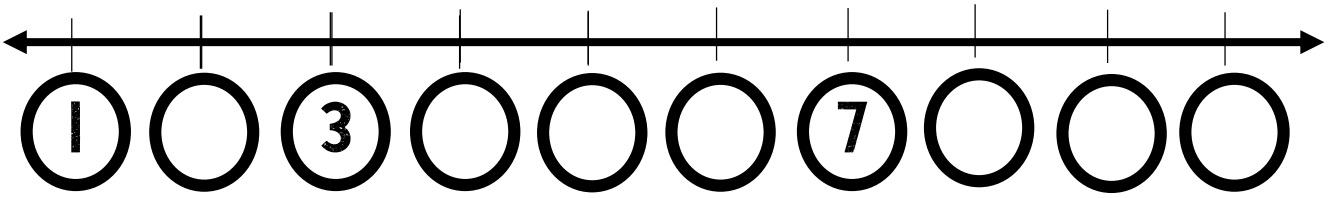

Review. Circle the correct number of items.

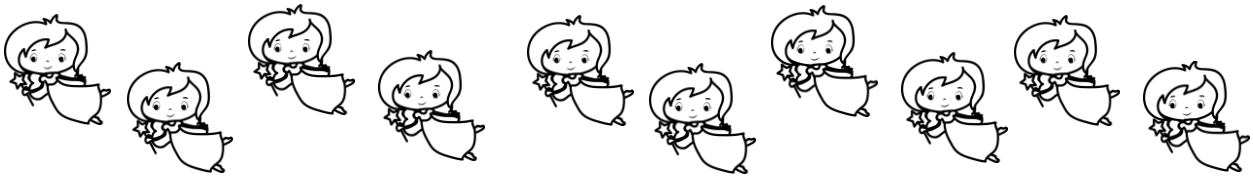

8 10 9

2 More and 2 Less

Name: _____ Date: _____

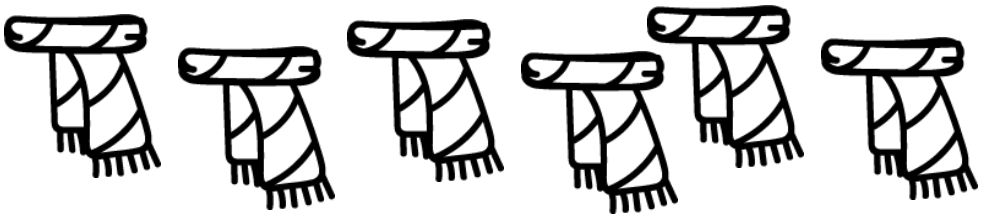

Count the items. Write the number that is 2 less.

_____

_____

_____

What number is 2 more?

1 ☐

What number is 2 less?

7 ☐

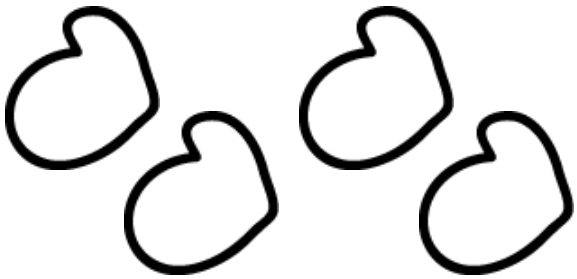

Draw 2 more items and write the new number.

_____

_____

_____

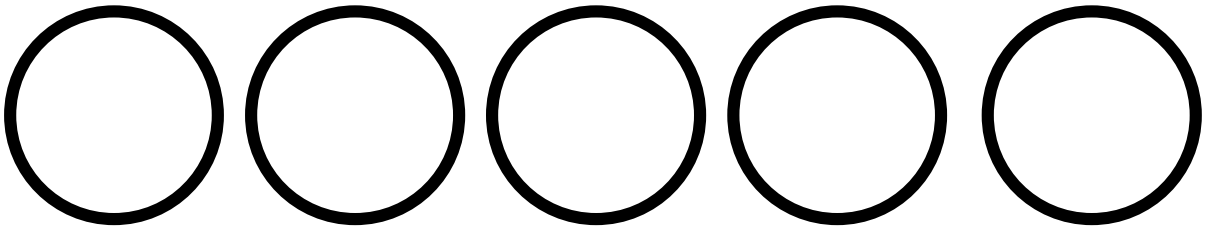

Review. Count the circles.

Shapes - Circle

Name: _____ Date: _____

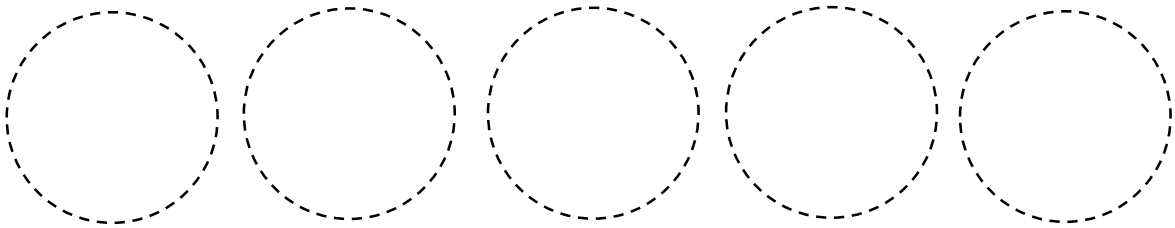

Trace the shape.

Write the name.

circle

Draw three circles.

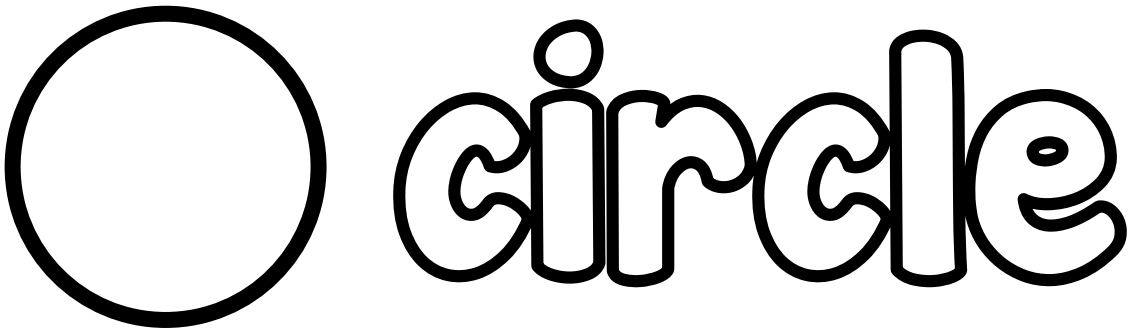

Review. Write the numbers from 1 to 10 in the boxes.

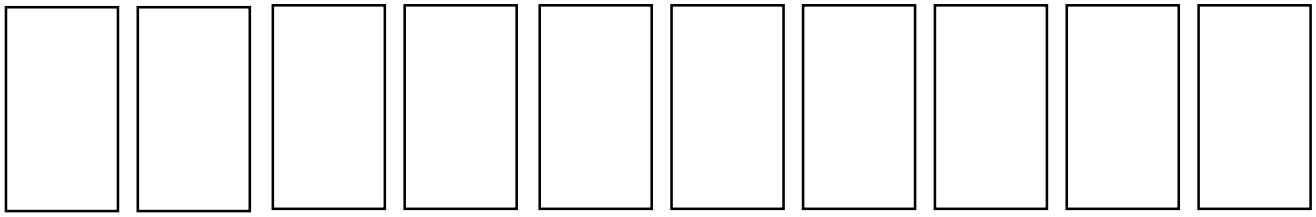

Shapes - Square

Name: _____ Date: _____

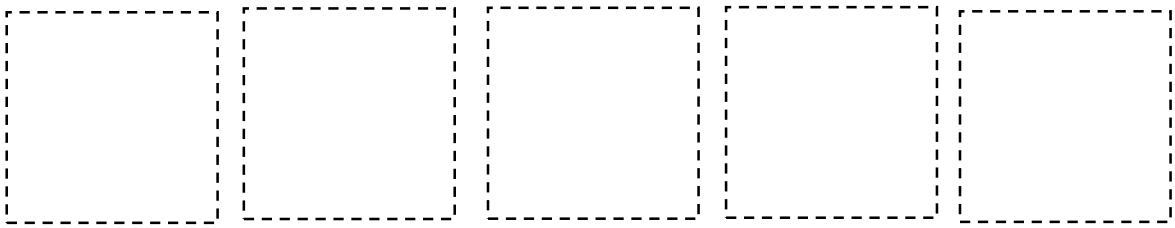

Trace the shape.

Write the name.

square

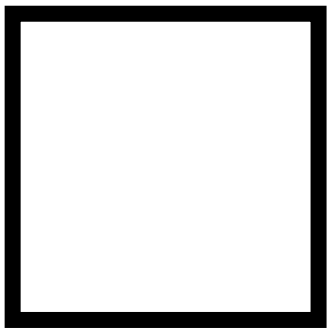

Draw three squares.

square

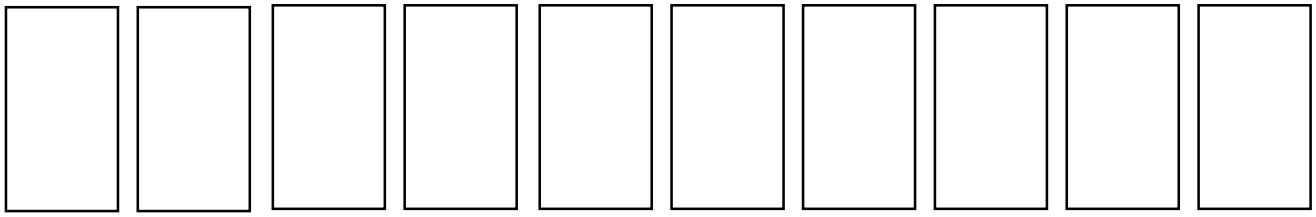

Review. Write the numbers from 10 to 20 in the boxes.

Shapes - Oval

Name: _____ Date: _____

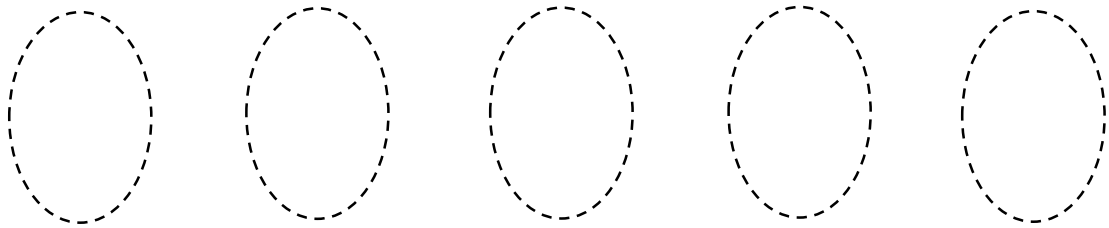

Trace the shape.

Write the name.

oval

Draw three ovals.

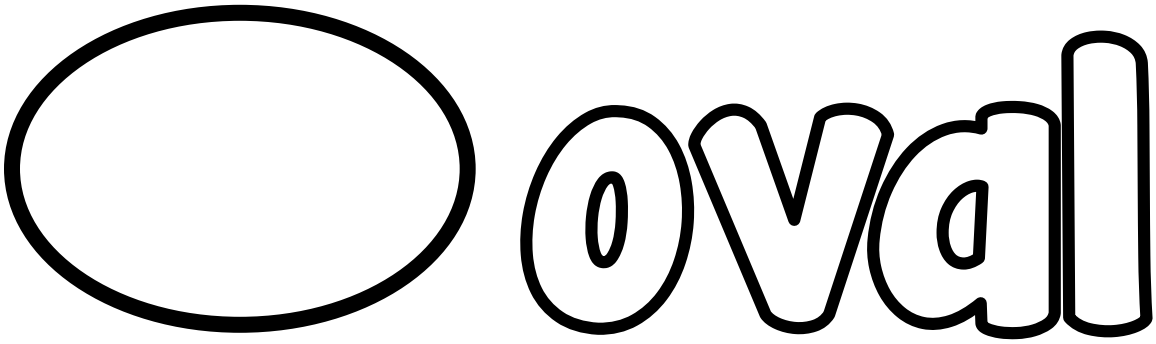

Review. Color 7 ice cream cones.

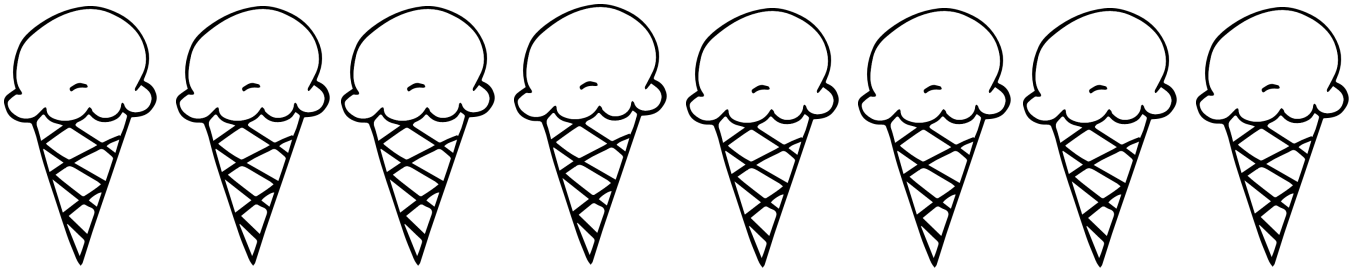

Counting

Name: _____ Date:_____

Follow the instructions for each question.

1. Circle the group that has four.

a 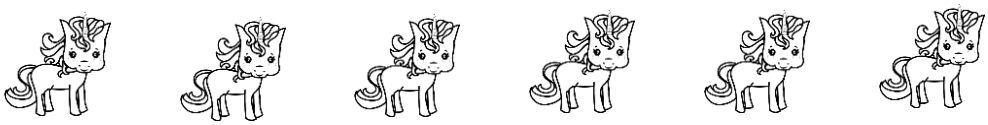

b 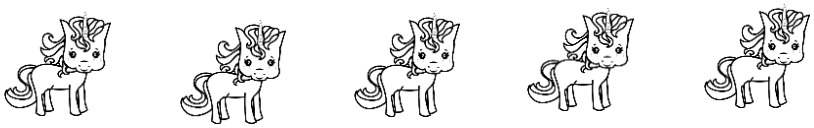

c 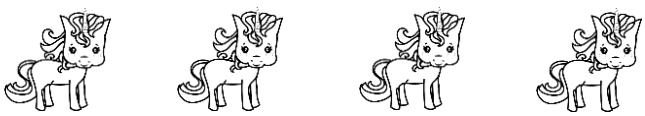

2. Circle the group that has five.

a 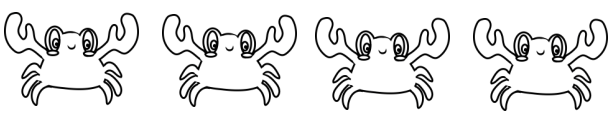

b 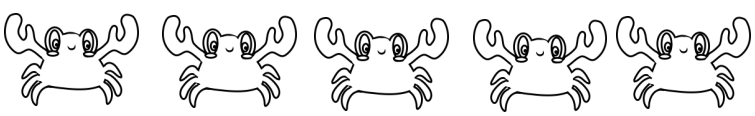

c 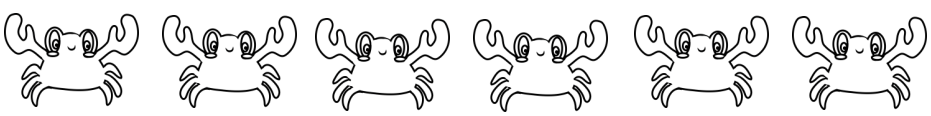

3. Draw eight circles.

Counting

Name: _____ Date: _____

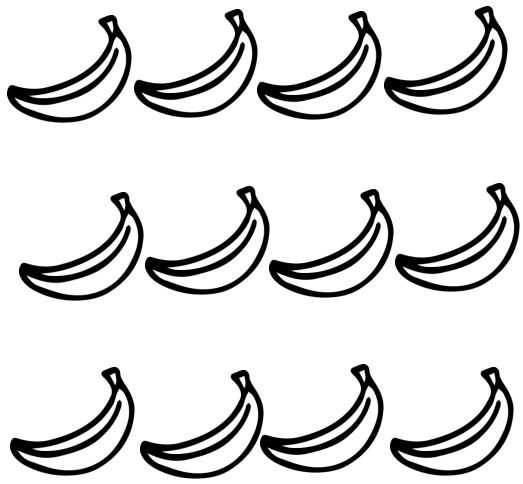

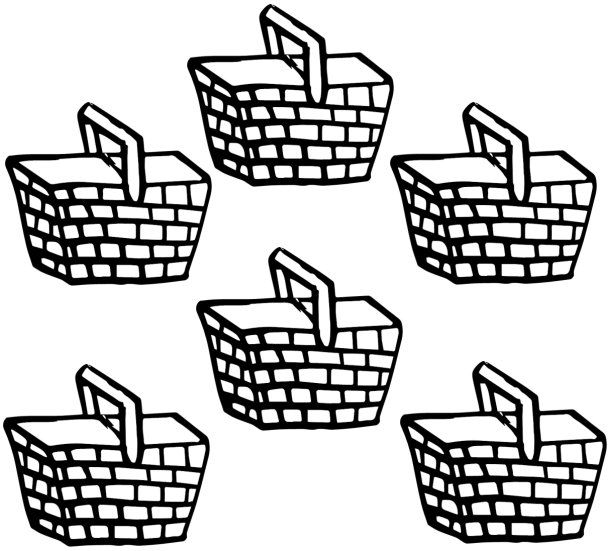

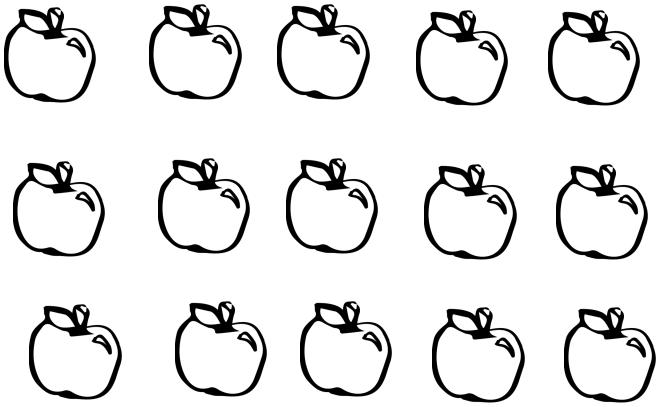

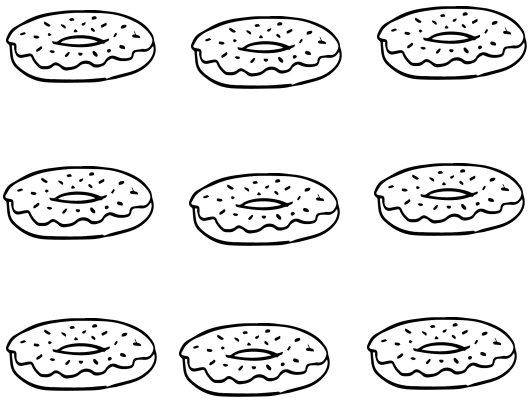

Which is Bigger?

Name: _____ Date: _____

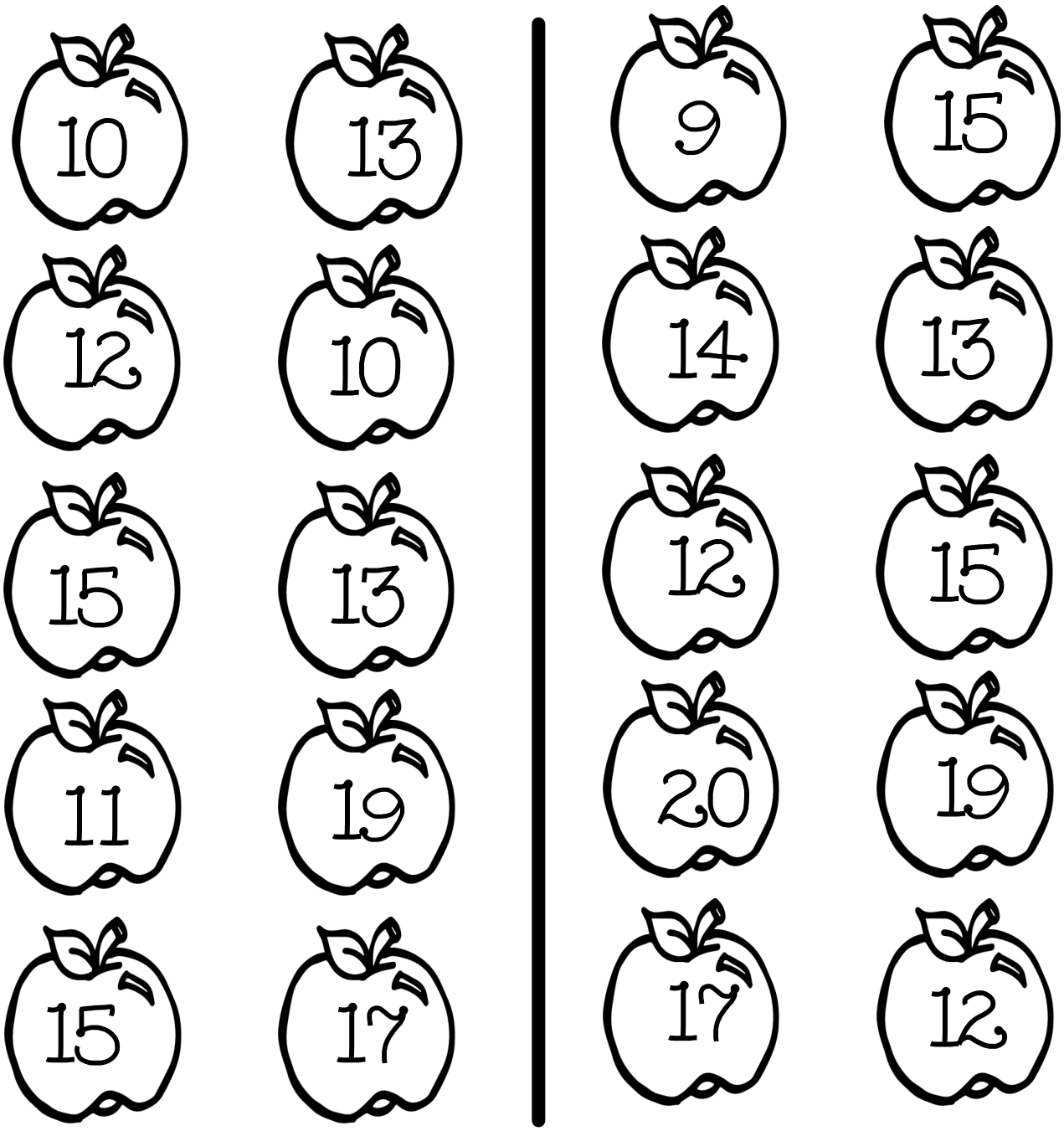

Color the image with the biggest number in each pair.

Comparing More or Less?

Name: _____ Date: _____

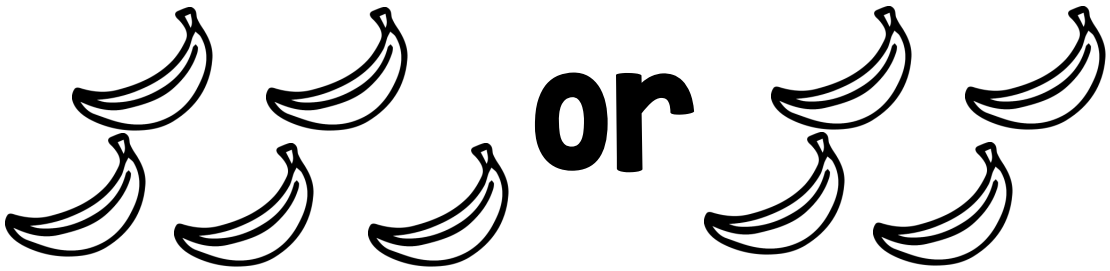

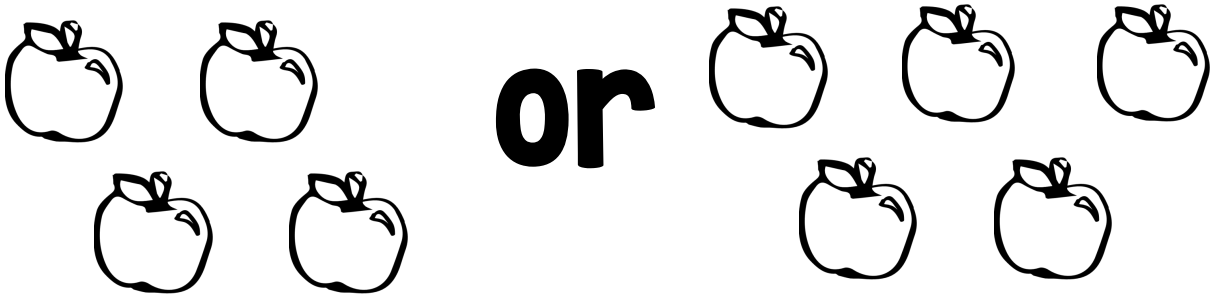

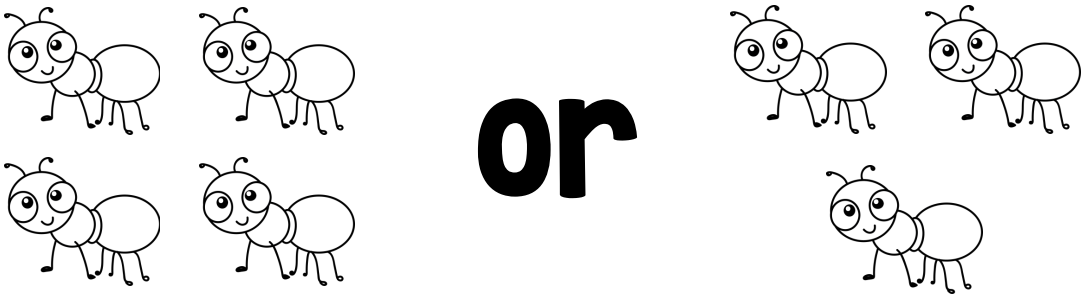

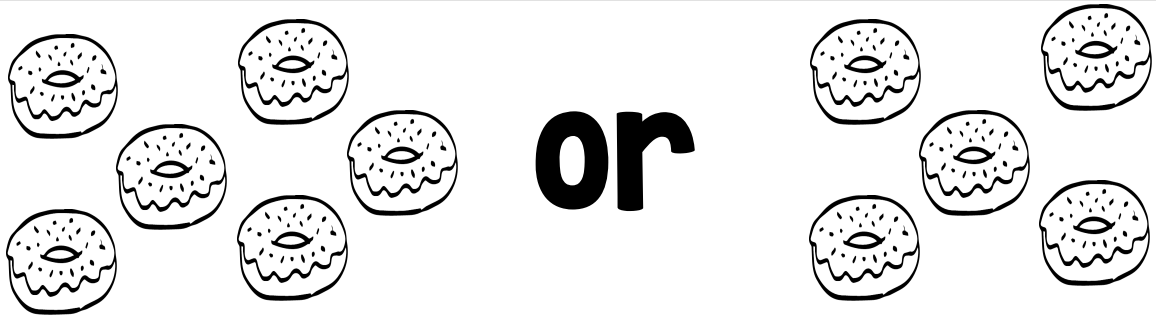

Count the items and write the number.

Which is the Smallest?

Name: _____ Date: _____

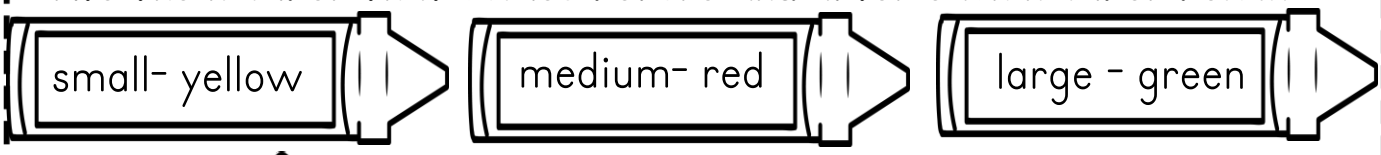

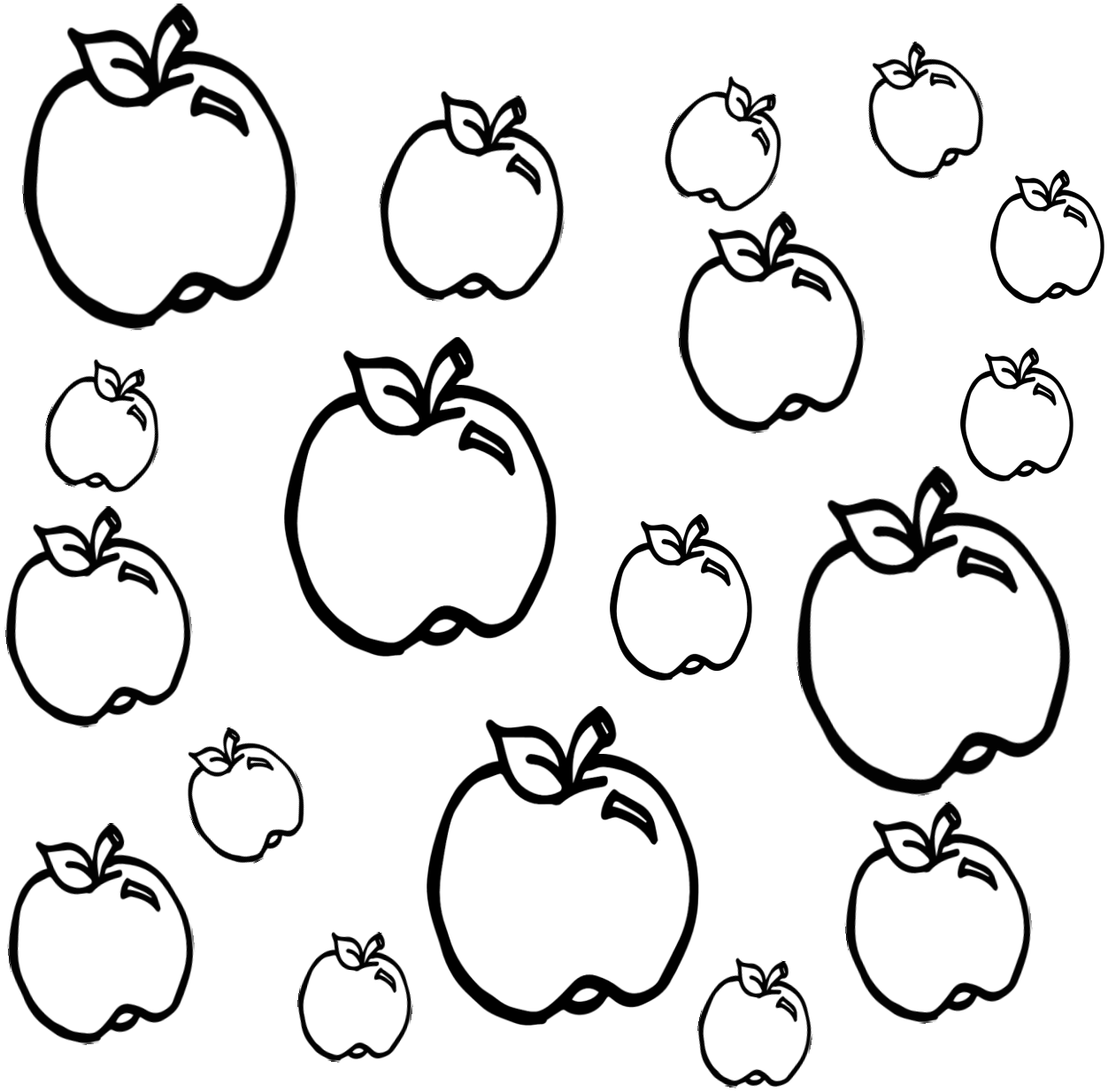

Write the number that comes before and after each number below.

Counting

Name: _____ Date: _____

Count the items and color in the correct bubble.

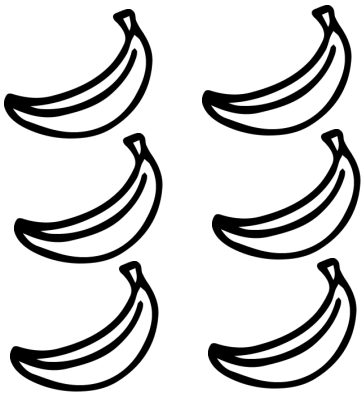

5 4 6

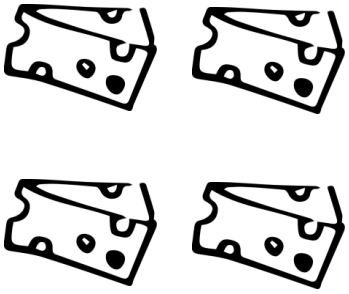

4 5 3

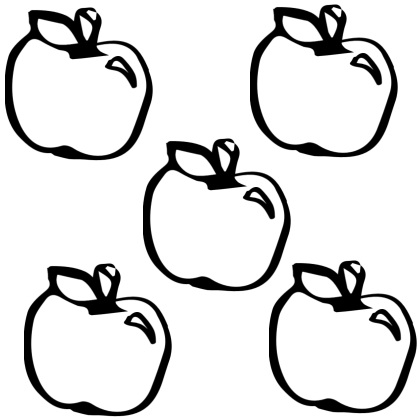

3 5 4

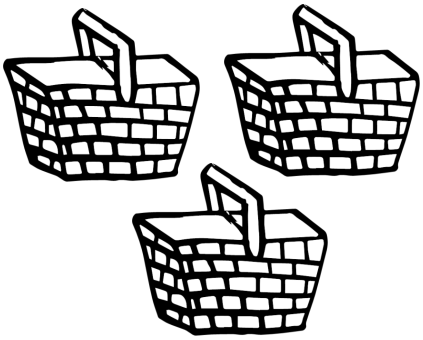

2 1 3

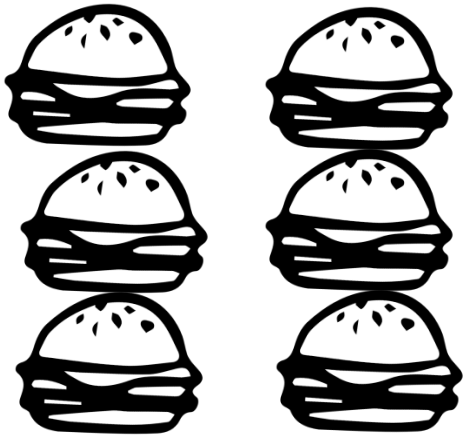

7 6 5

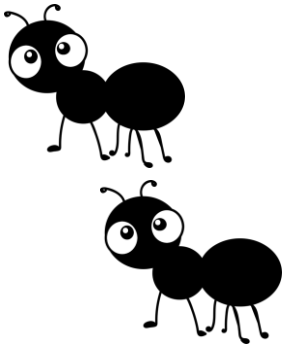

4 2 3

Left, Middle, Right

Name: _____ Date:_____

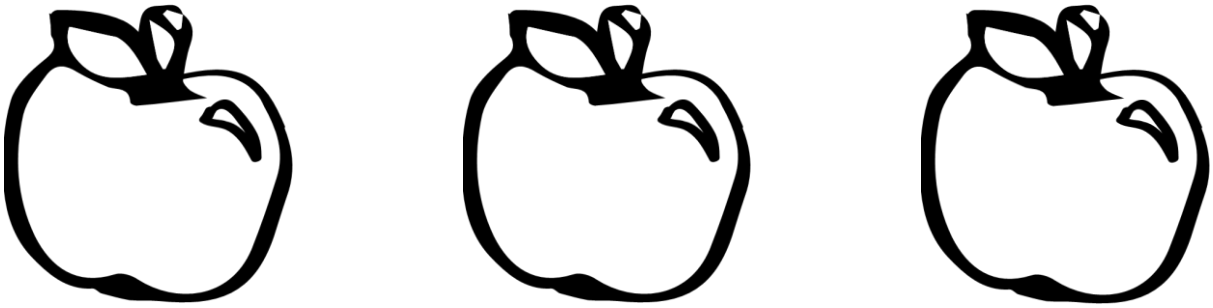

Color the last apple blue.
Color the first apple green.
Color the apple in the middle yellow.

Draw .

First – Square

Middle – Triangle

Last - Circle

Left, Middle, Right

Name: _____ Date:_____

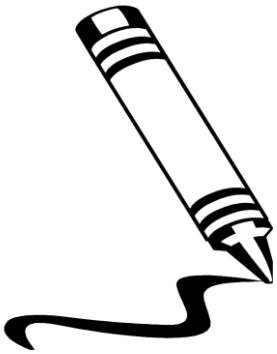

Color the third basket red.
Color the fourth basket green.
Color the second basket yellow.
Color the first basket blue.
Color the fifth basket orange

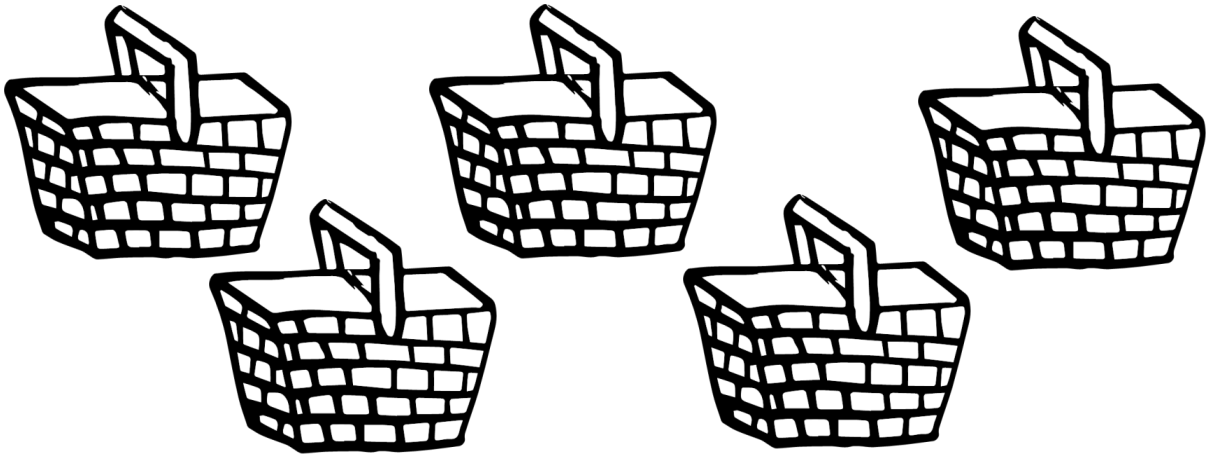

Circle the Middle item. Color the Right item.

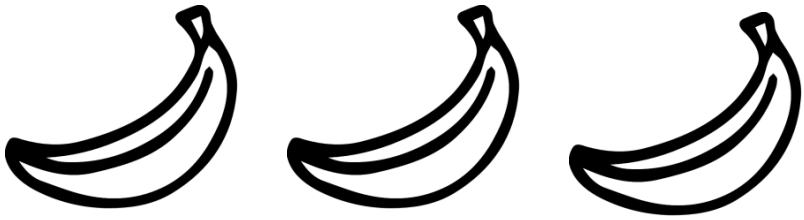

Graphing

Name: _____ Date:_____

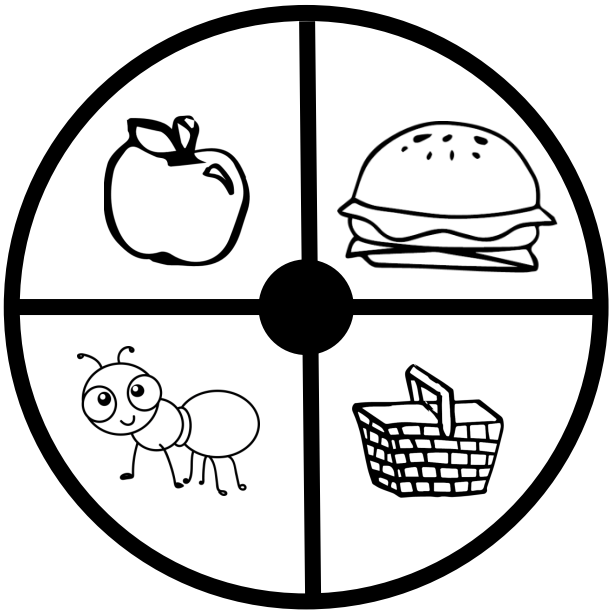

Use a paper clip and pencil to create a spinner.

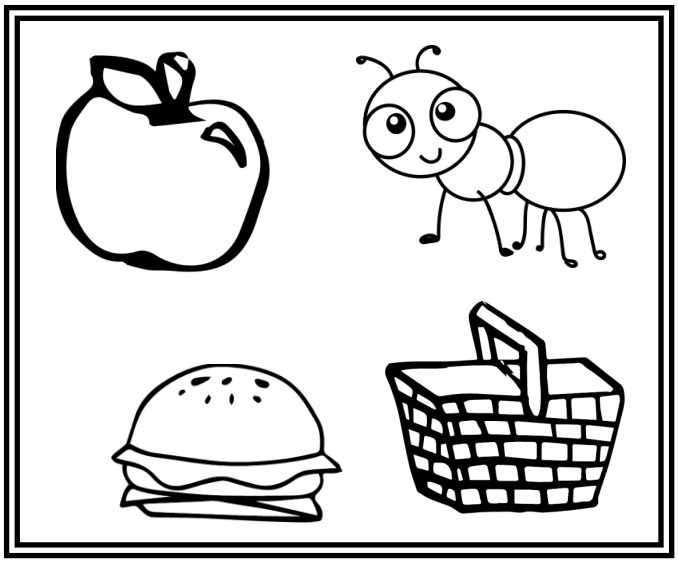

Mark on a box each time the spinner lands on the image.

Color the image that was rolled the most.

Finish the Pattern

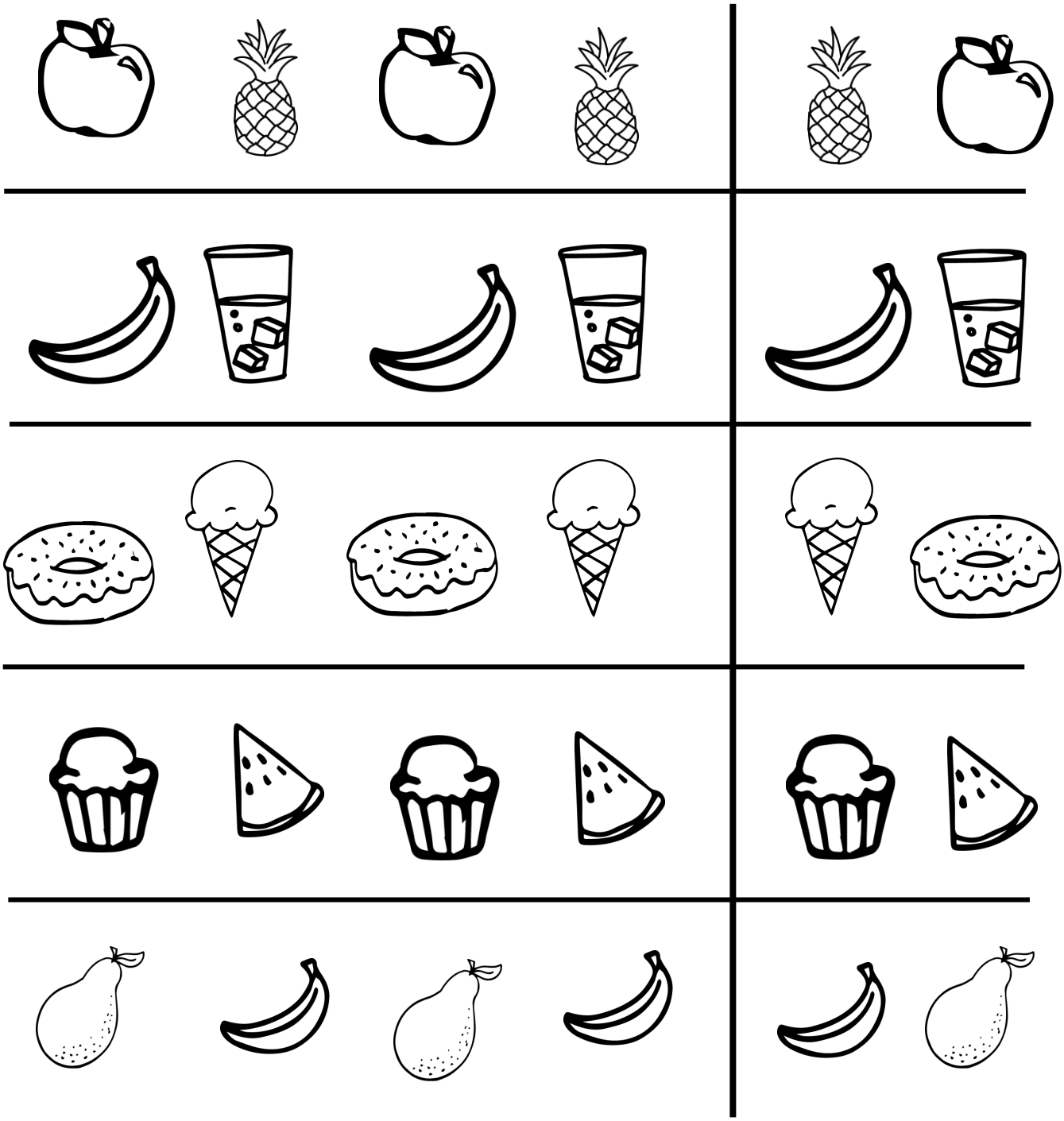

Name: _____ Date: _____

ABAB Patterns

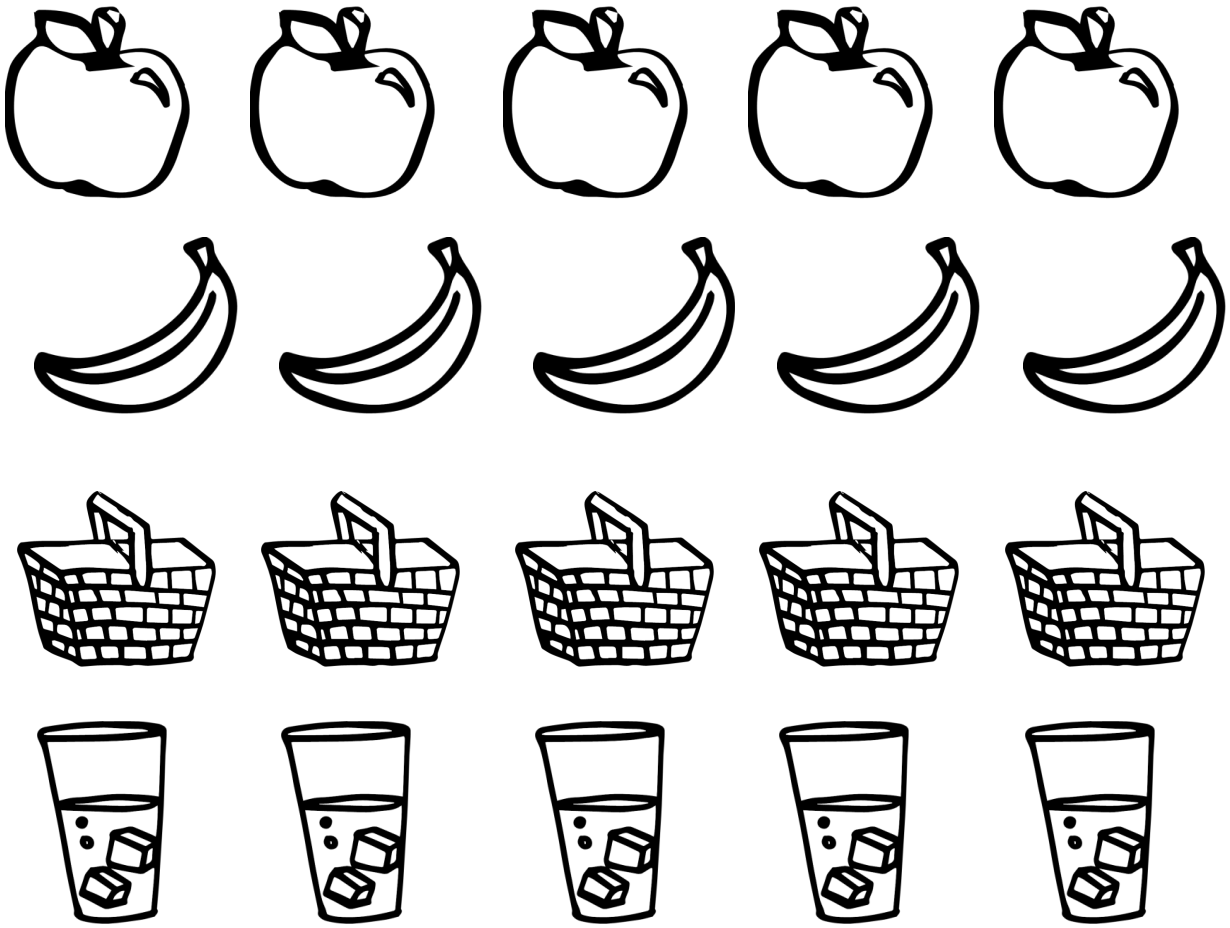

Name: _____ Date: _____

Review. Write the number word.

1 _____

_____

_____

ABAB Patterns

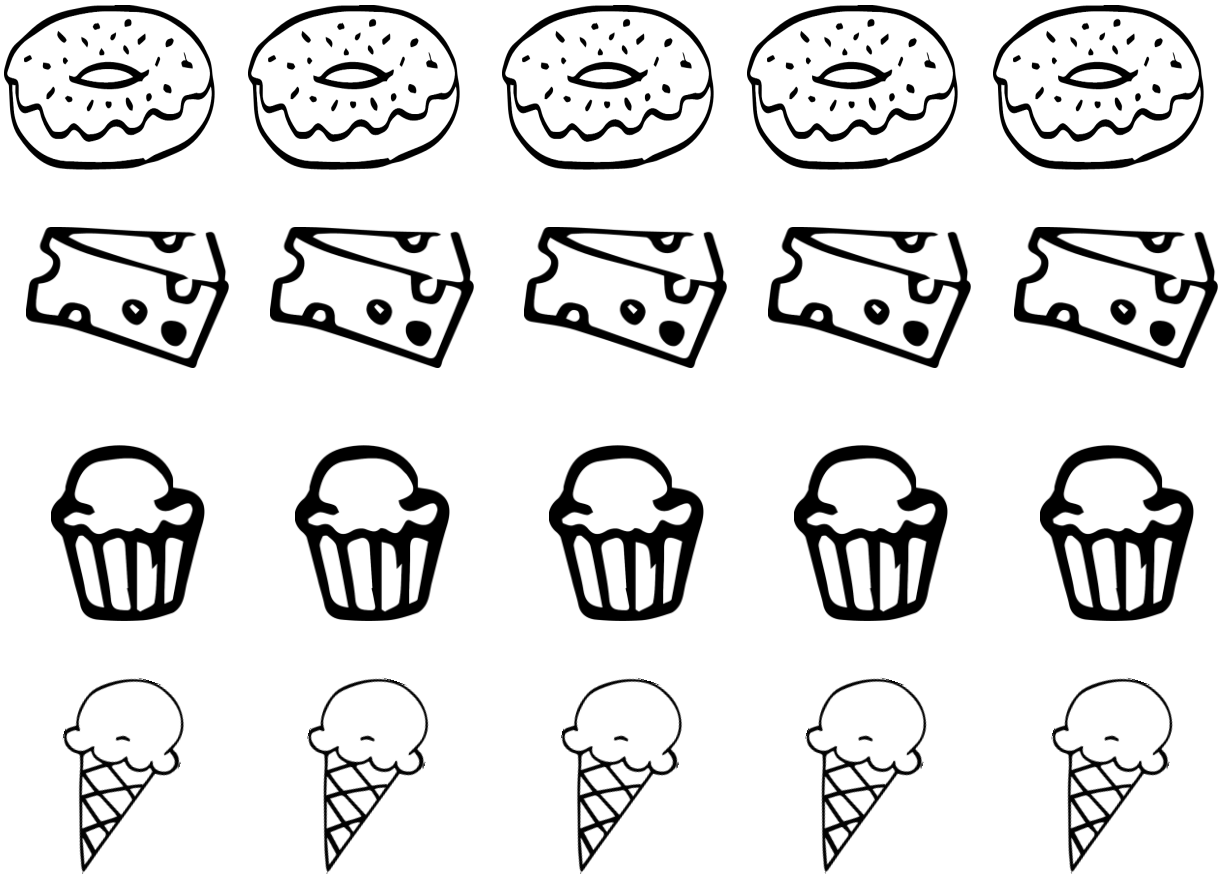

Name: _____ Date: _____

Review. Write the number word.

2 _____

_____

_____

ABCABC Patterns

Name: _____ Date: _____

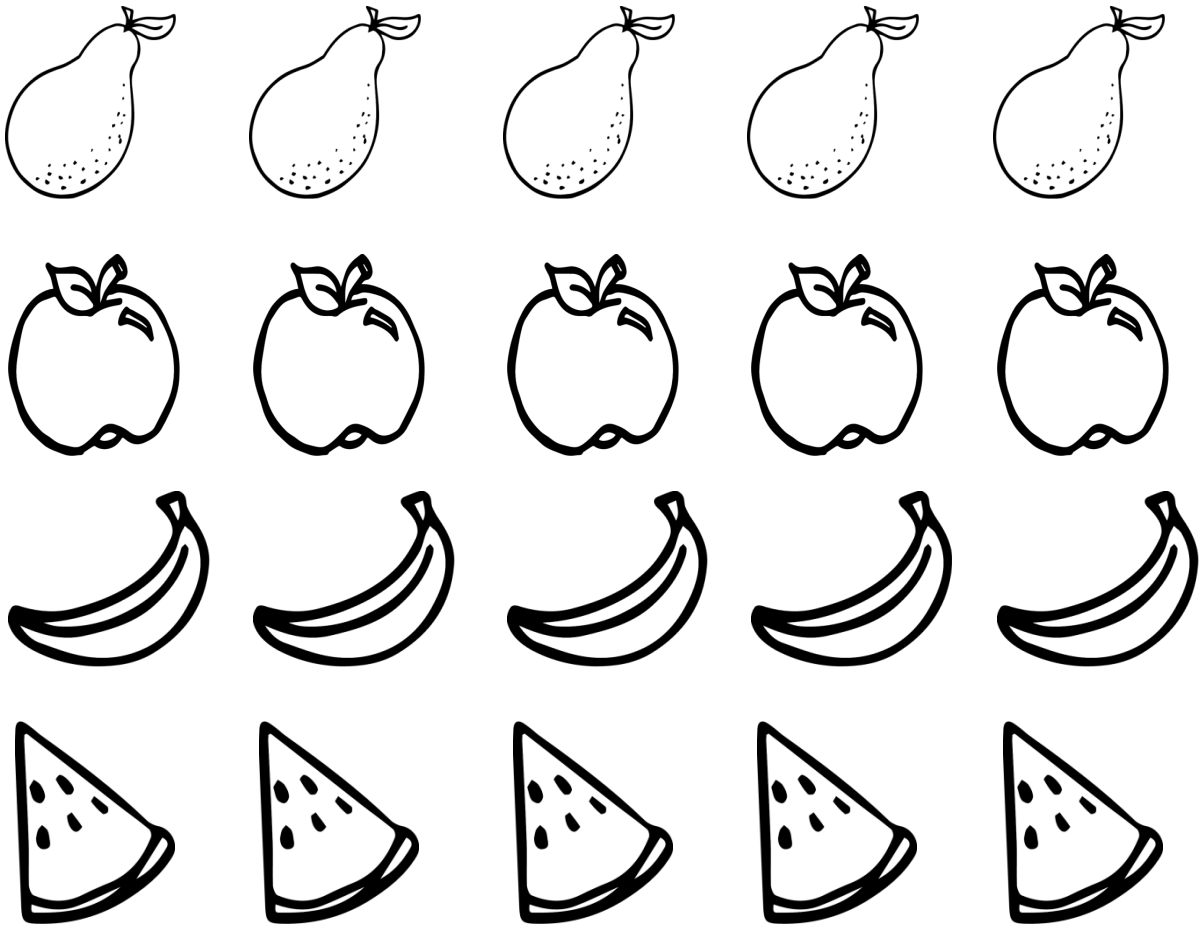

Count the items and write the number.

Review. Write the number word.

3

_____

_____

_____

ABCABC Patterns

Name: _____ Date: _____

Count the items and write the number.

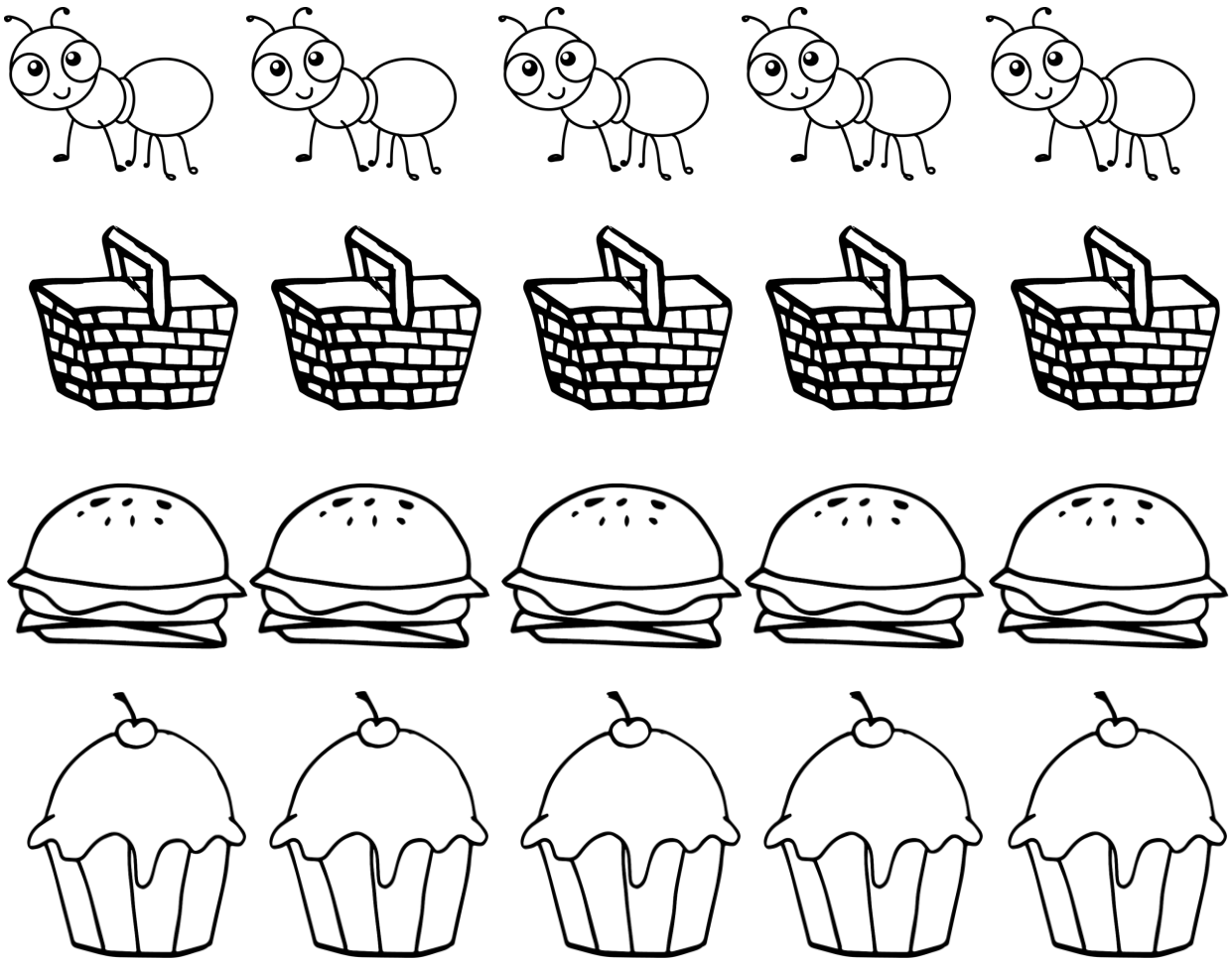

Review. Count and fill in the correct bubble.

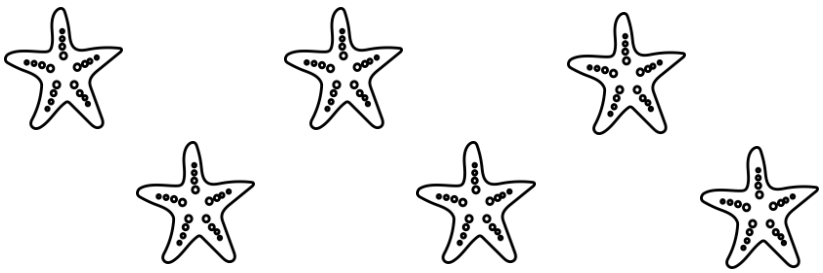

5

6

Row Patterns

Name: _____ Date: _____

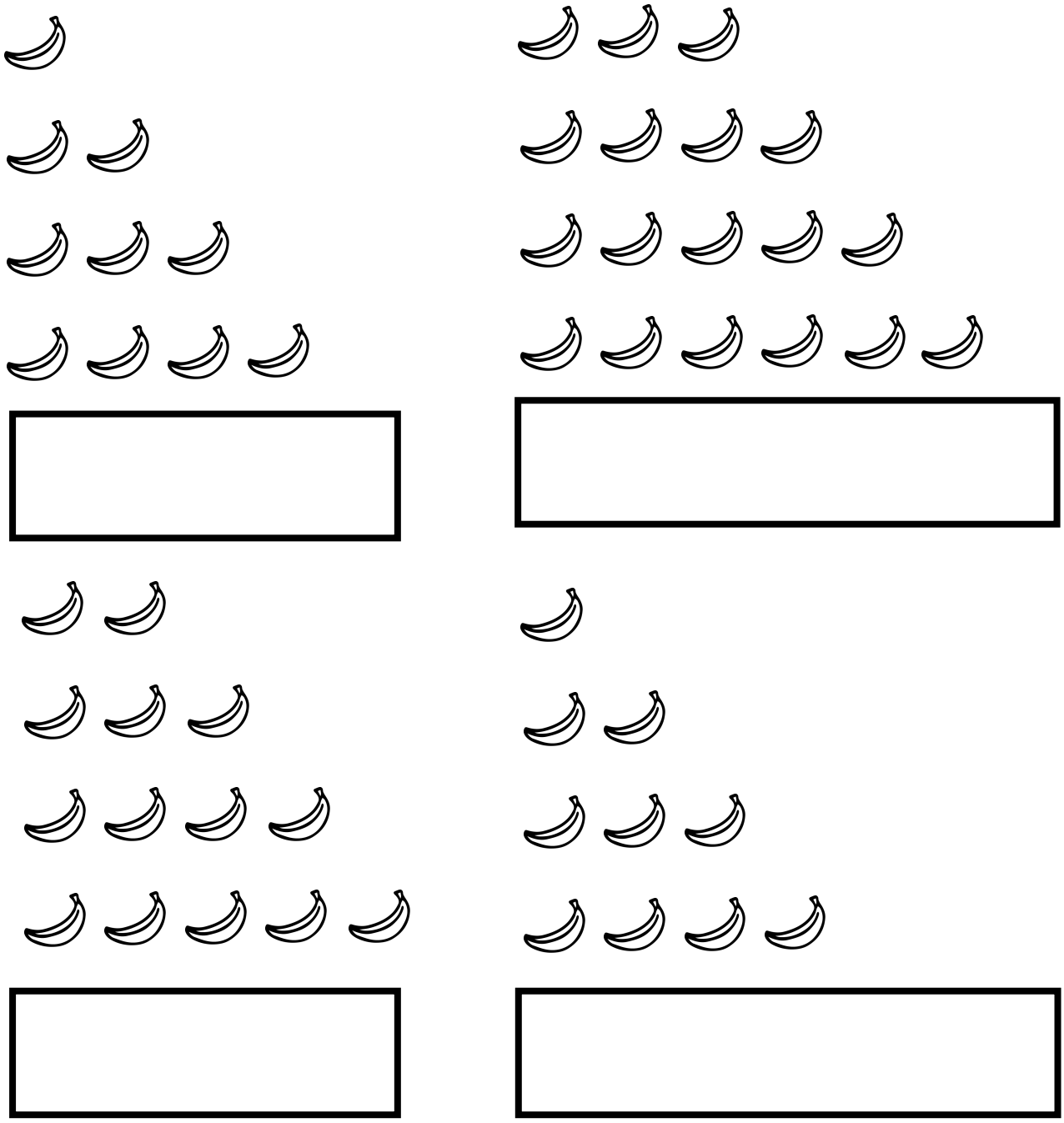

Graphing

Name: _____ Date:_____

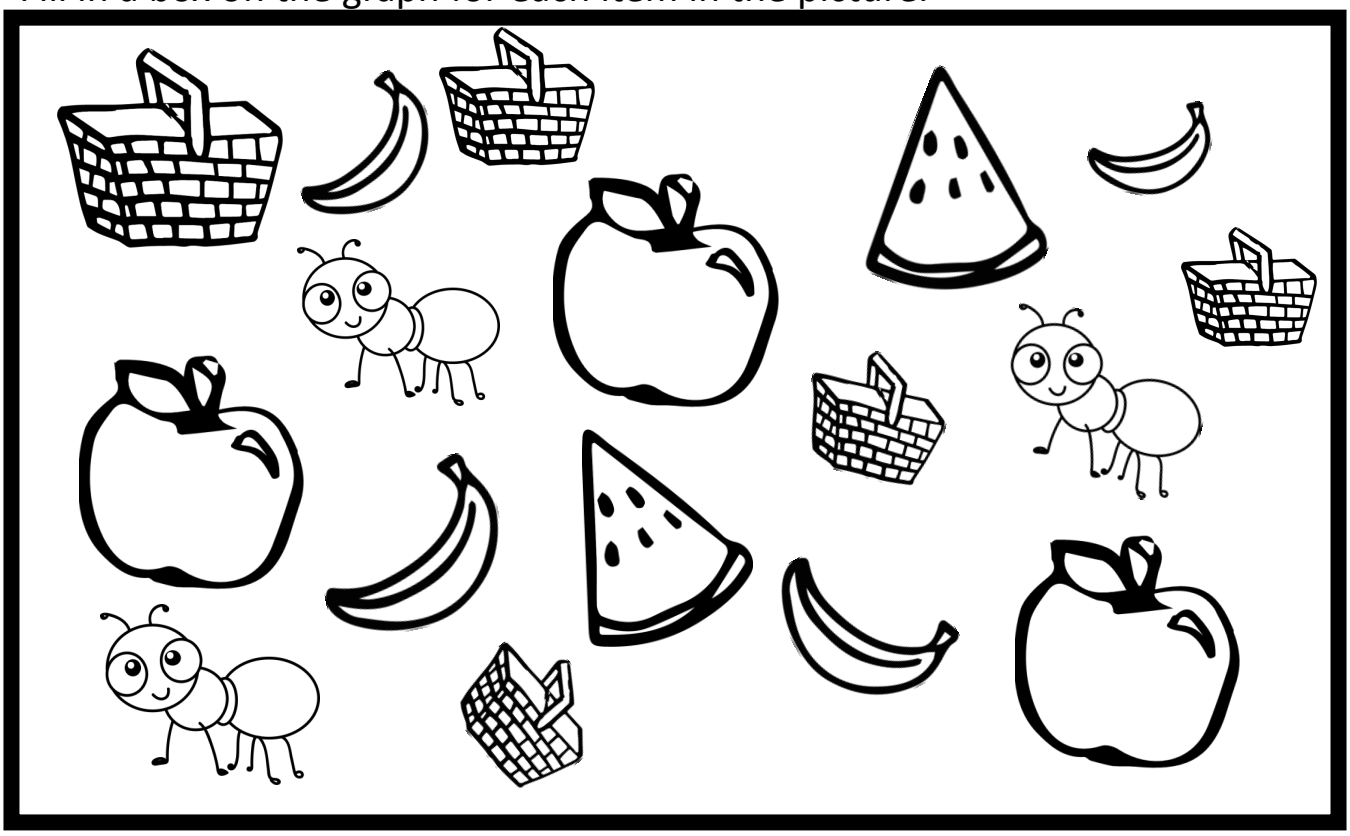

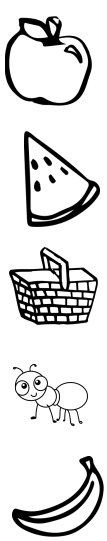

Fill in a box on the graph for each item in the picture.

100 Chart Count By 2

Name: _____ Date:_____

Finish filling in the 100 chart.

1		3		5		7		9	
11		13		15		17		19	
21		23		25		27		29	
31		33		35		37		39	
41		43		45		47		49	
51		53		55		57		59	
61		63		65		67		69	
71		73		75		77		79	
81		83		85		87		89	
91		93		95		97		99	

I Can Count By 2!

100 Chart Count by 10

Name: _____ Date:_____

Finish filling in the 100 chart.

1	2	3	4	5	6	7	8	9	
11	12	13	14	15	16	17	18	19	
21	22	23	24	25	26	27	28	29	
31	32	33	34	35	36	37	38	39	
41	42	43	44	45	46	47	48	49	
51	52	53	54	55	56	57	58	59	
61	62	63	64	65	66	67	68	69	
71	72	73	74	75	76	77	78	79	
81	82	83	84	85	86	87	88	89	
91	92	93	94	95	96	97	98	99	

I Can Count By 10!

100 Chart Count by 5

Name: _____ Date:_____

Finish filling in the 100 chart.

1	2	3	4		6	7	8	9	
11	12	13	14		16	17	18	19	
21	22	23	24		26	27	28	29	
31	32	33	34		36	37	38	39	
41	42	43	44		46	47	48	49	
51	52	53	54		56	57	58	59	
61	62	63	64		66	67	68	69	
71	72	73	74		76	77	78	79	
81	82	83	84		86	87	88	89	
91	92	93	94		96	97	98	99	

I Can Count By 5!

Shapes - Triangle

Name: _____ Date:_____

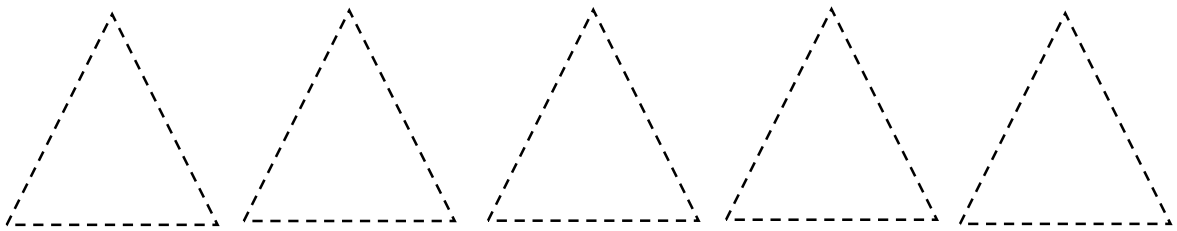

Trace the shape.

Write the name.

triangle

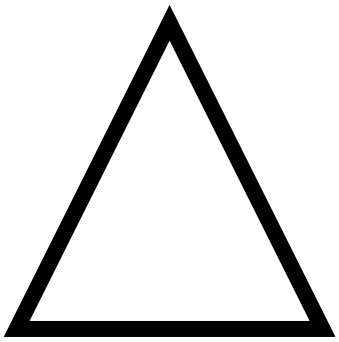

Draw three triangles.

triangle

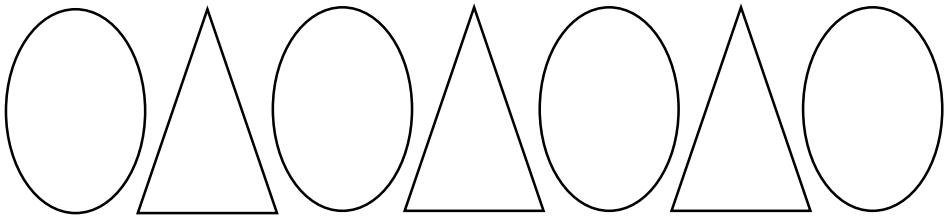

Review. Finish the pattern oval, triangle, oval…

Shapes - Diamond

Name: _____ Date: _____

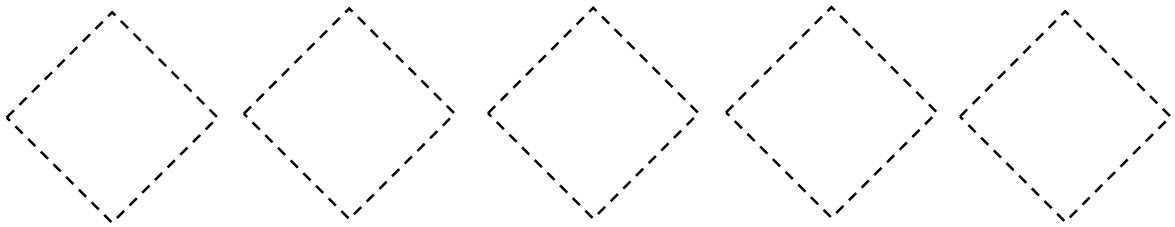

Trace the shape.

Write the name.

diamond

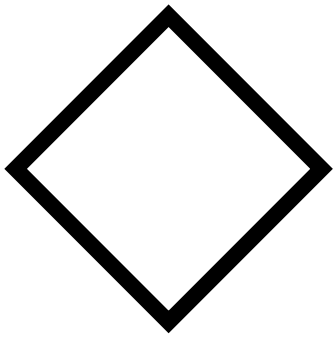

Draw three diamonds.

diamond

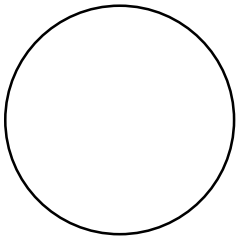

Review. Trace the shape name.

circle

Shapes - Pentagon

Name: _____ Date: _____

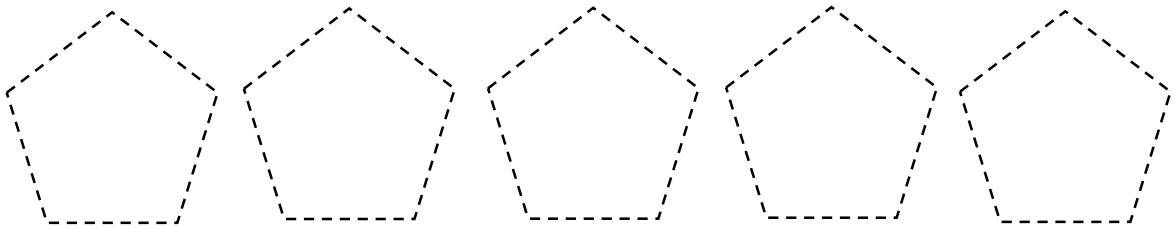

Trace the shape.

Write the name.

pentagon

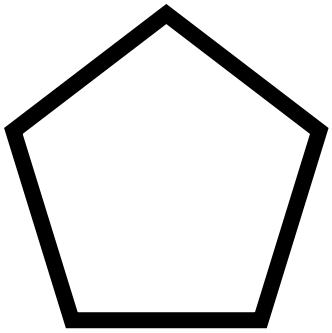

Draw three pentagons.

pentagon

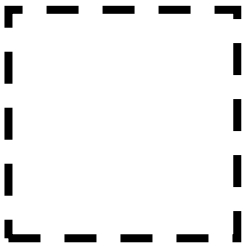

Review. Trace the shape name.

square

miniaturemasterminds.com

Shapes - Heart

Name: _____ Date: _____

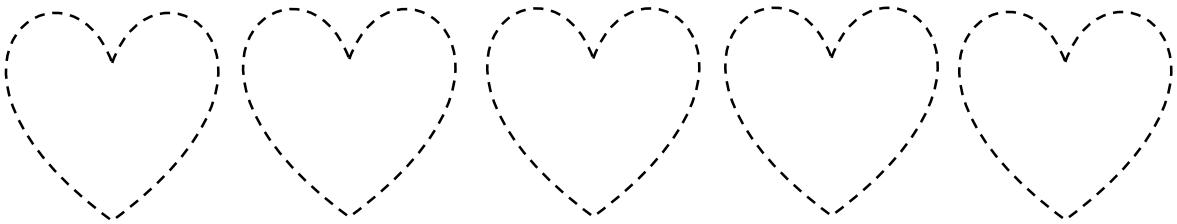

Trace the shape.

Write the name.

heart

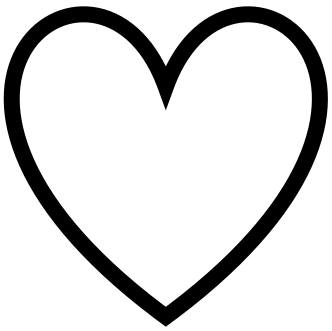

Draw three hearts.

heart

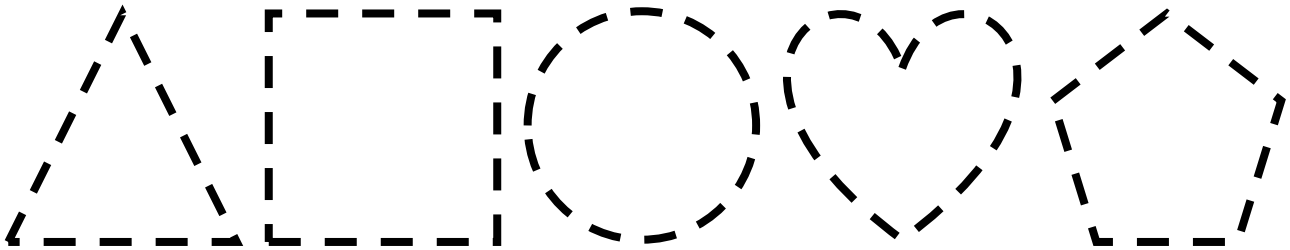

Review. Trace the shapes. Can you name them?

Shapes - Octagon

Name: _____ Date: _____

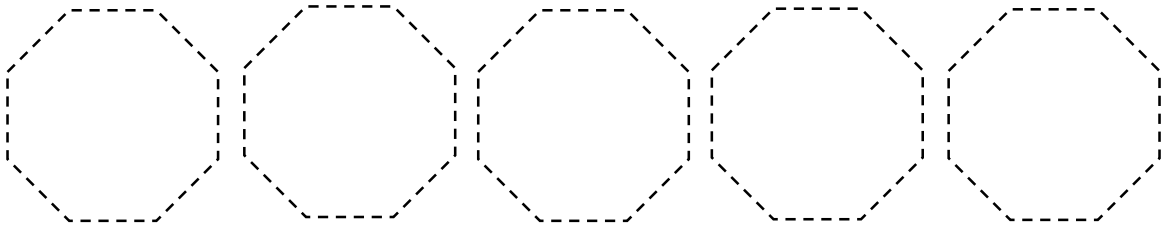

Trace the shape.

Write the name.

octagon

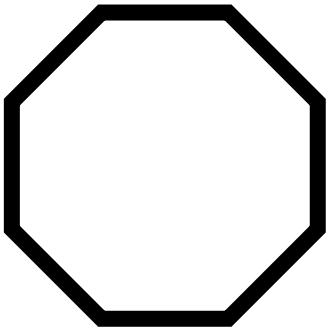

Draw three octagons.

octagon

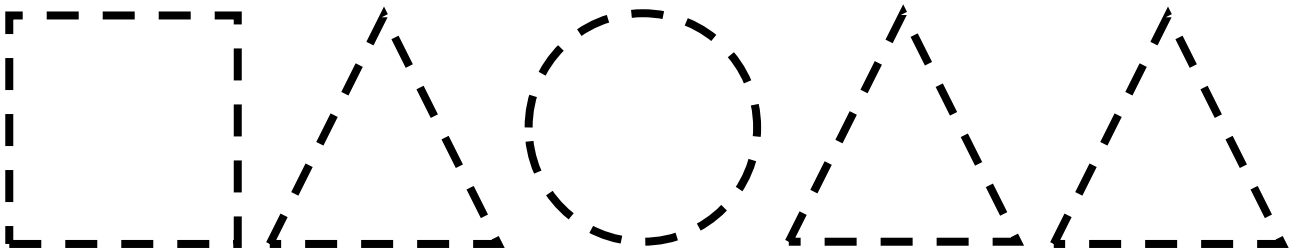

Review. Find and trace the triangles

Shapes - Rectangle

Name: _____ Date: _____

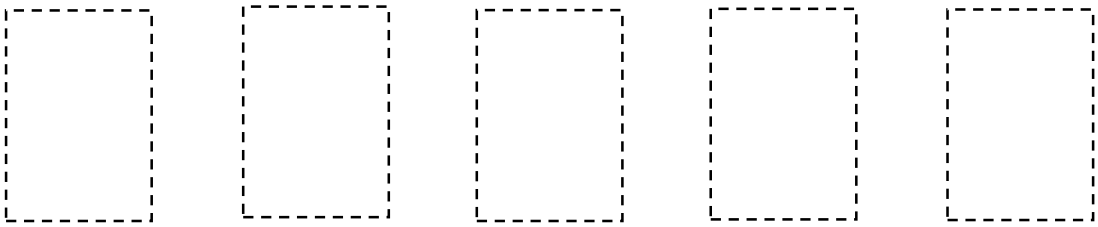

Trace the shape.

Write the name.

rectangle

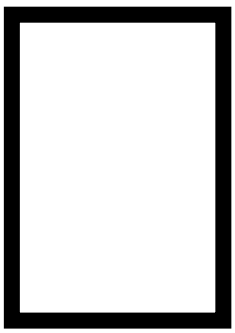

Draw three rectangles.

rectangle

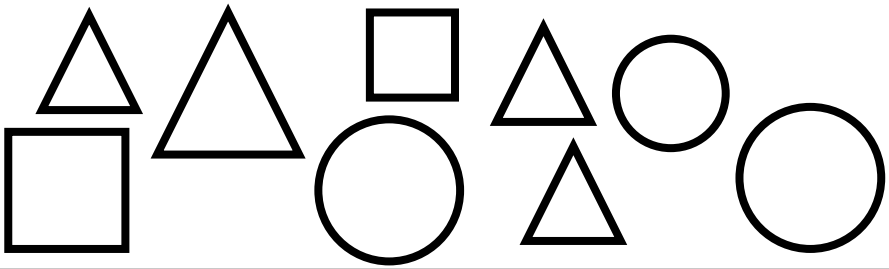

Review. Count the shapes and write the number.

Circles _____

Squares _____

Triangles _____

Shapes - 3d Shapes

Name: _____ Date:_____

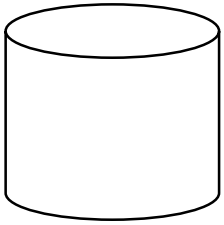

Trace the shape name.

cylinder

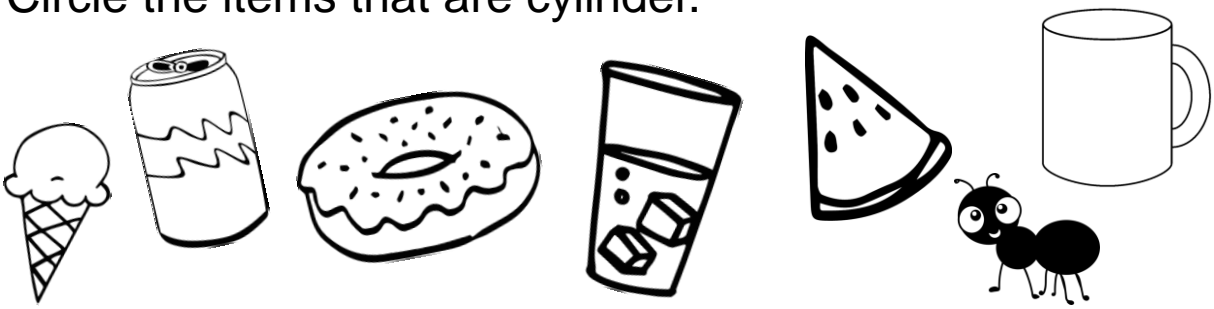

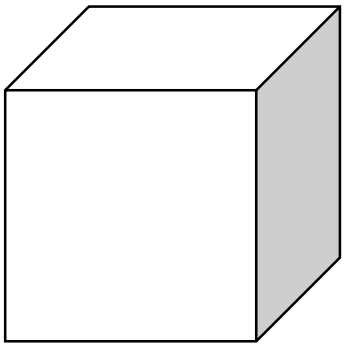

Circle the items that are cylinder.

cube

Review.. Write in the missing numbers

13 ○ 15 ○ 17

Review - Shapes

Name: _____ Date: _____

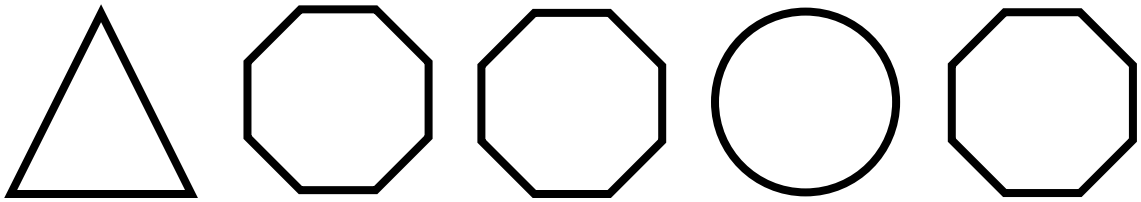

Circle the octagons.

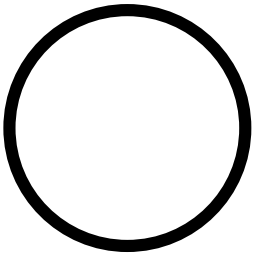

What is this shape?

_____

_____

_____

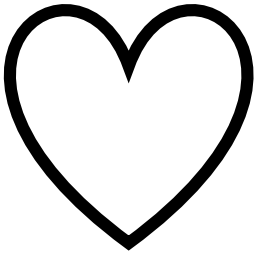

What is this shape?

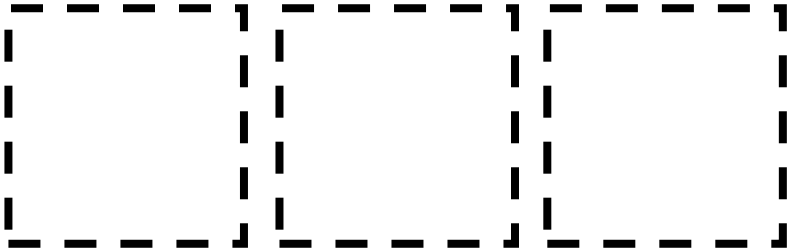

Trace. How many corners does a square have?

_____

_____

_____

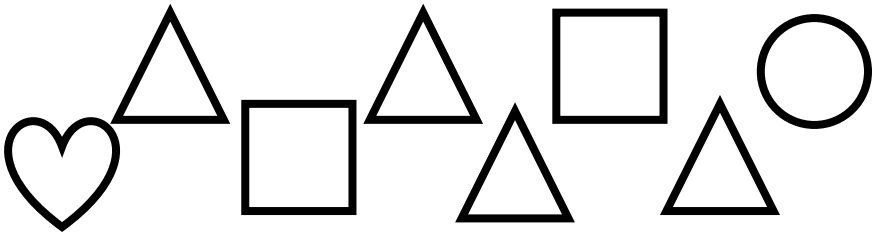

How many triangles are there?

_____

_____

_____

Addition Up to 5

Name: _____ Date: _____

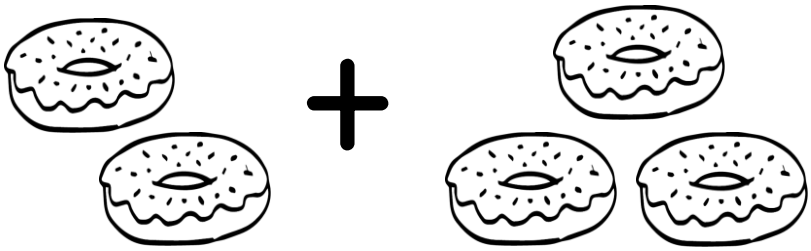

Count the items and write the sum.

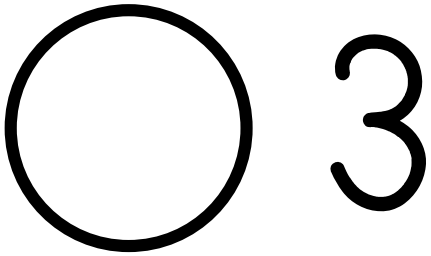

What comes before?

What comes next?

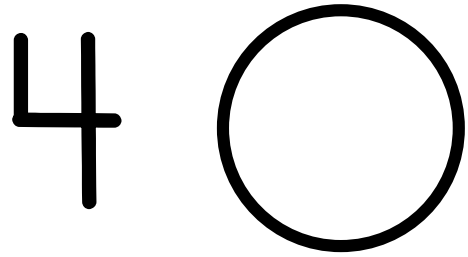

Use the images to solve the addition problem.

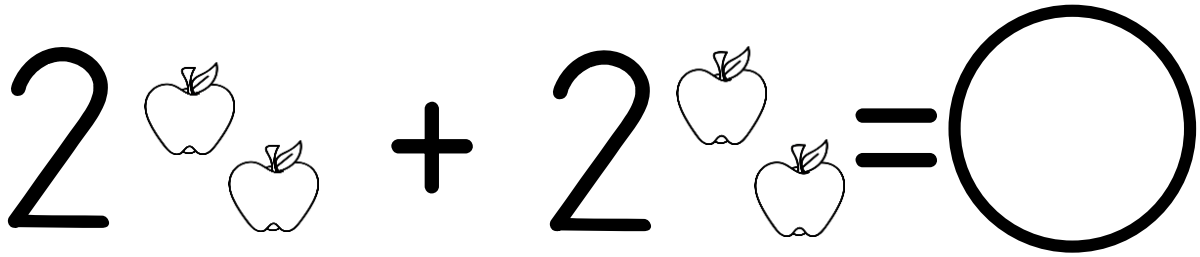

Review. Write the number word.

1 _____

_____

_____

miniaturemasterminds.com

Addition Up to 5

Name: _____ Date: _____

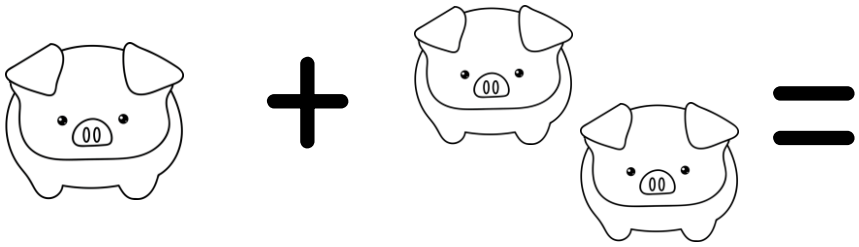

Count the items and write the number.

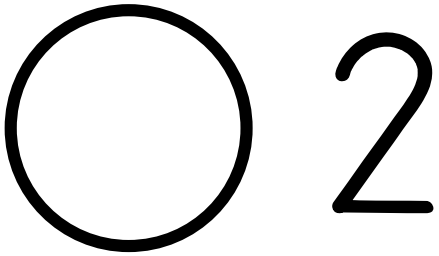

What comes before?

What comes next?

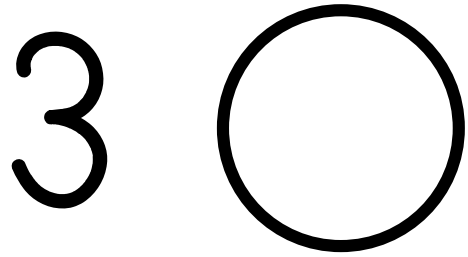

Use the images to solve the addition problem.

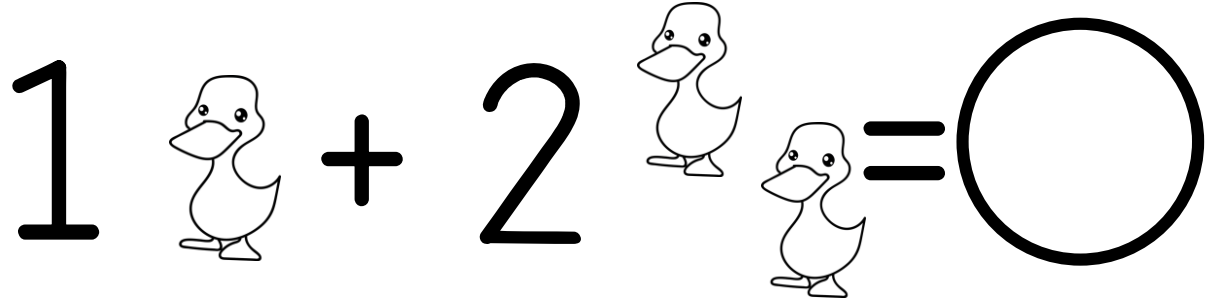

Review. Write the number word.

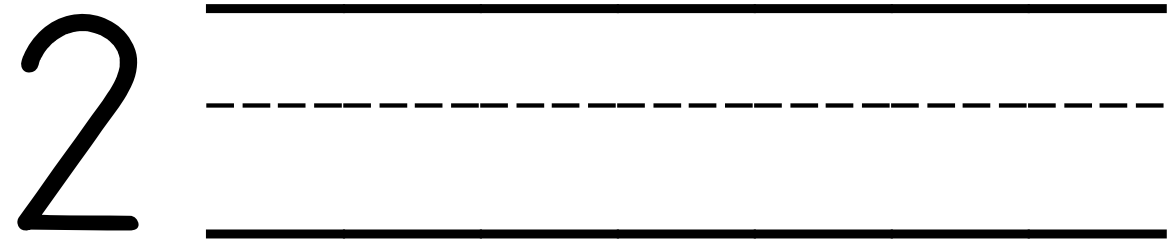

Addition Up to 5

Name: _____ Date: _____

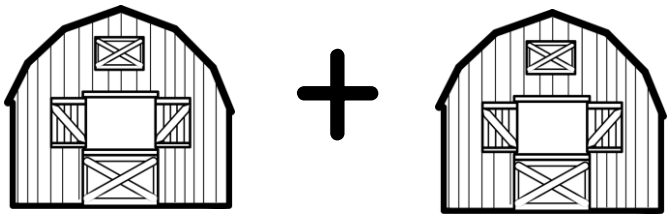

Count the items and write the number.

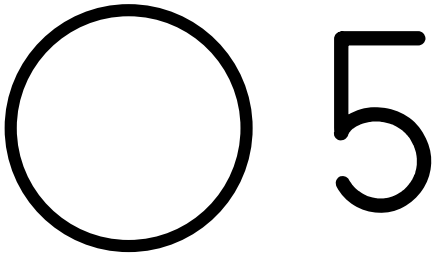

What comes before?

What comes next?

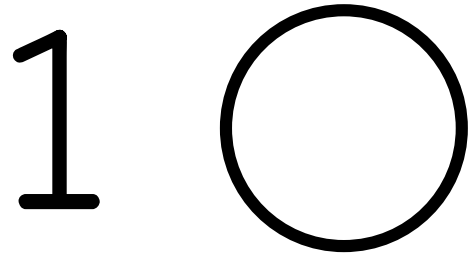

Use the images to solve the addition problem.

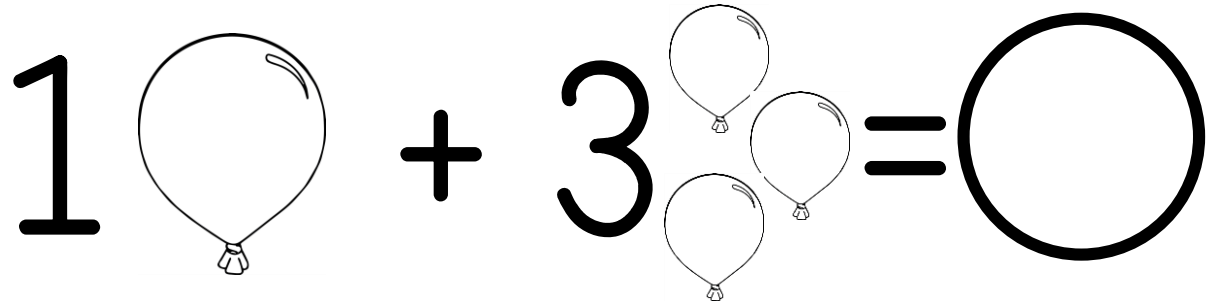

Review. Write the number word.

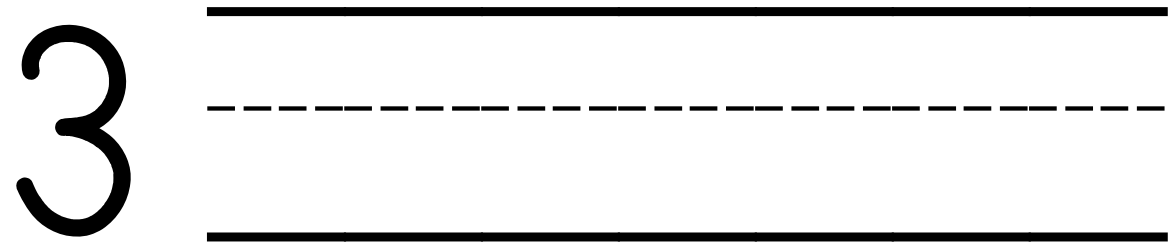

Addition Up to 5

Name: _____ Date: _____

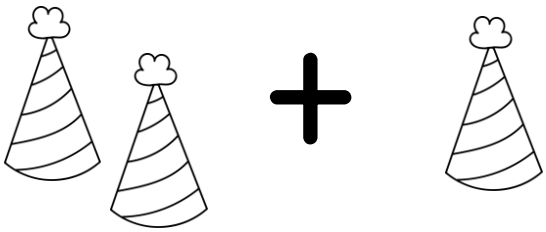

Count the items and write the number.

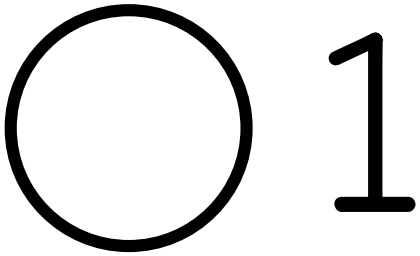

What comes before?

What comes next?

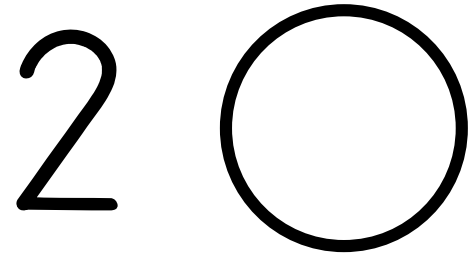

Use the images to solve the addition problem.

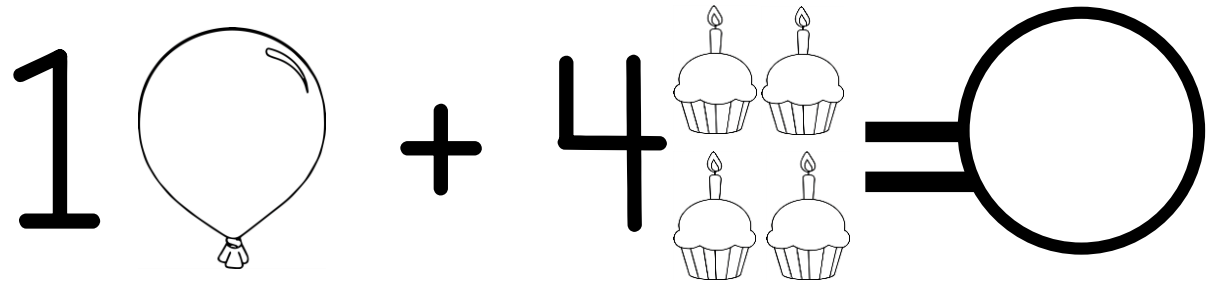

Review. Write the number word.

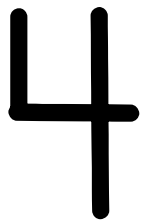

_____

_____

_____

Addition Up to 5

Name: _____ Date: _____

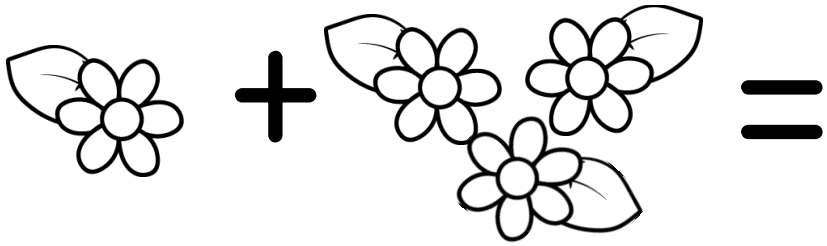

Count the items and write the number.

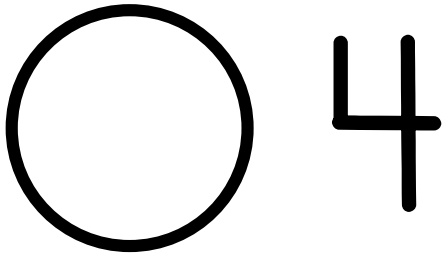

What comes before?

What comes next?

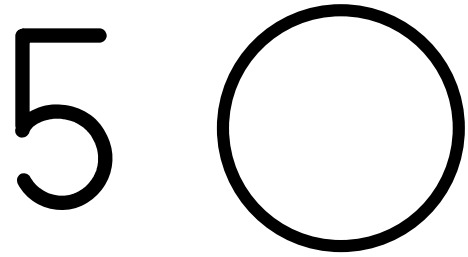

Use the images to solve the addition problem.

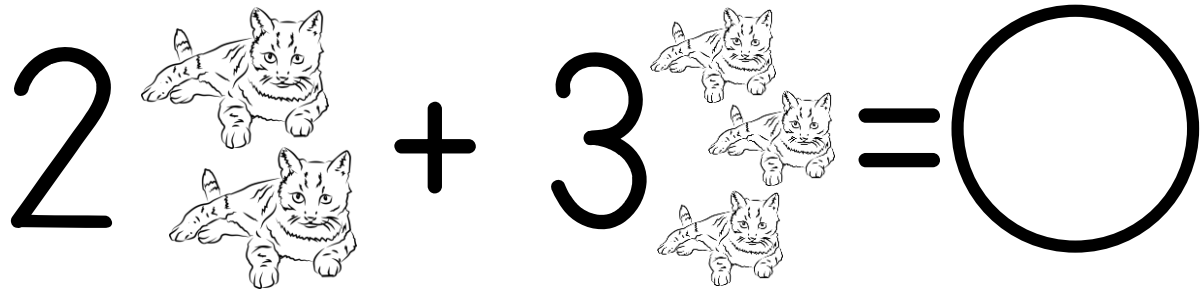

Review. Write the number word.

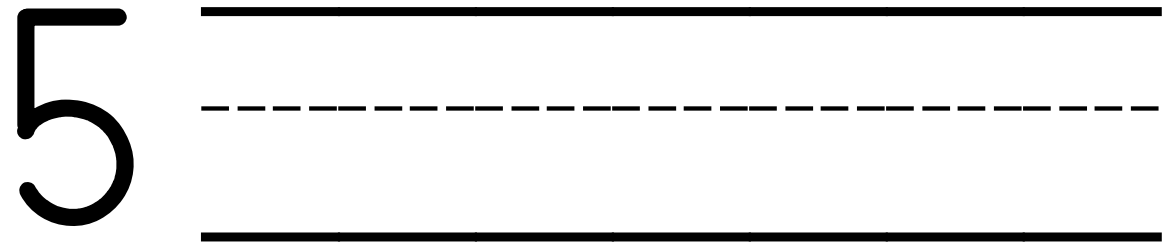

Addition Up to 10

Name: _____ Date: _____

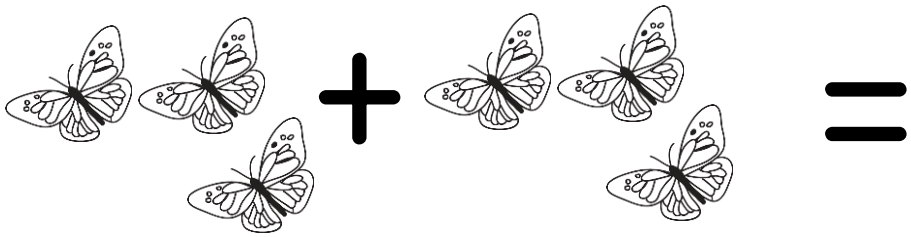

Count the items and write the number.

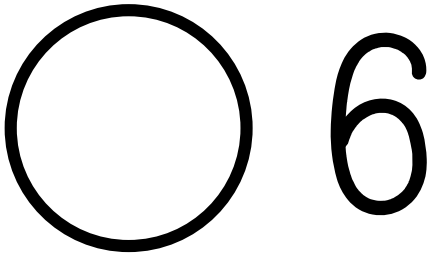

What comes before?

What comes next?

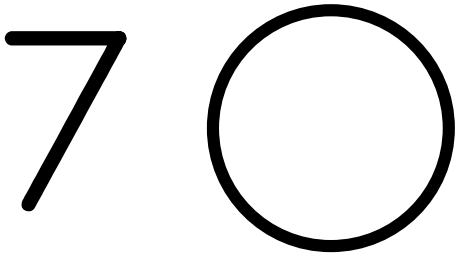

Use the images to solve the addition problem.

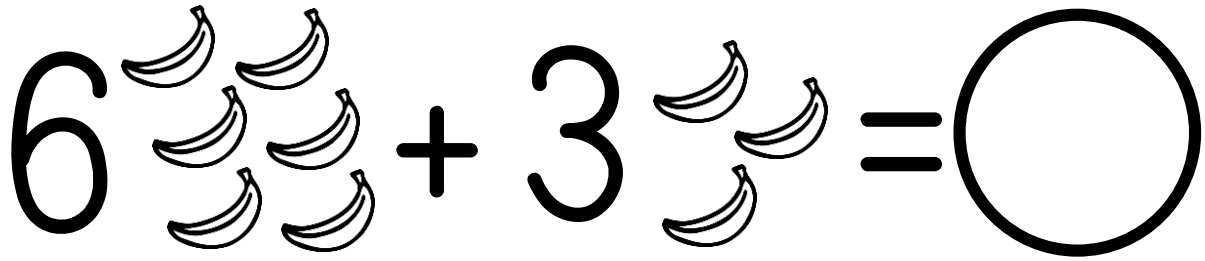

Review. Write the number word.

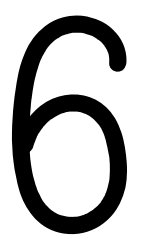

_____

_____

_____

Addition Up to 10

Name: _____ Date: _____

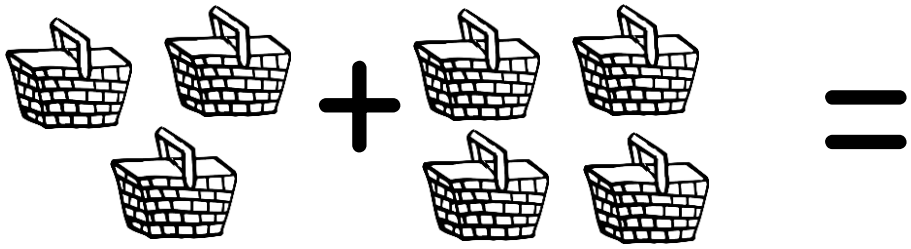

Count the items and write the number.

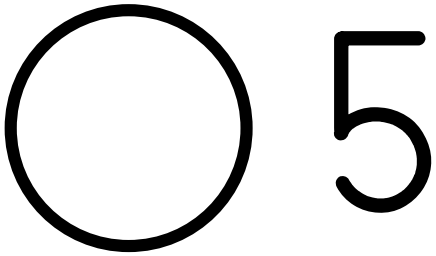

What comes before?

What comes next?

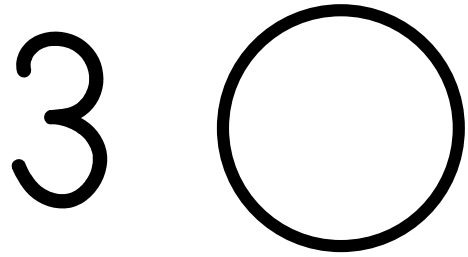

Use the images to solve the addition problem.

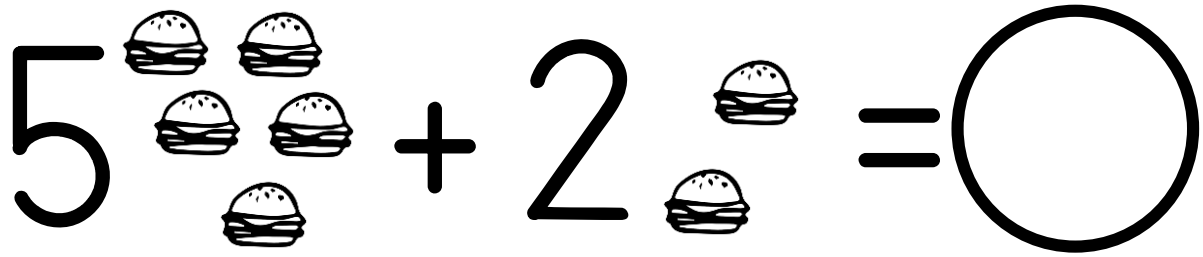

Review. Write the number word.

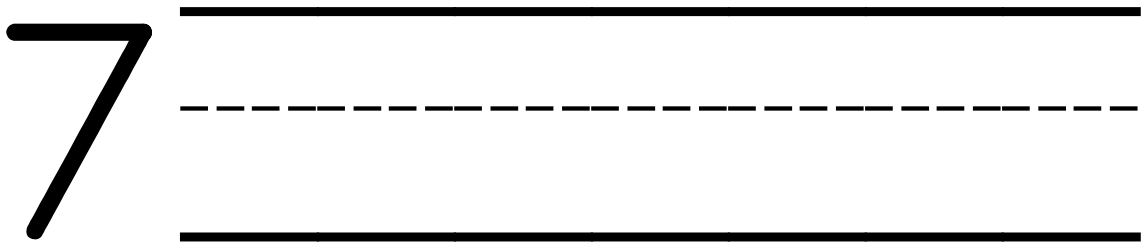

Addition Up to 10

Name: _____ Date: _____

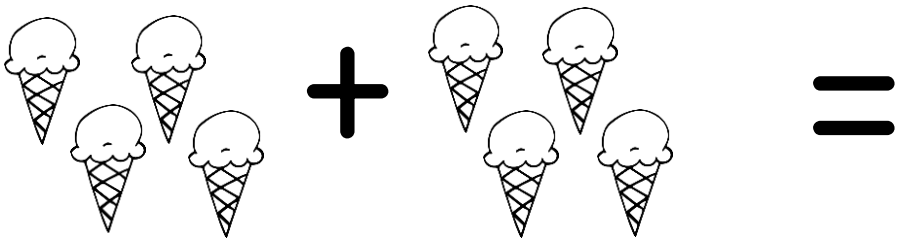

Count the items and write the number.

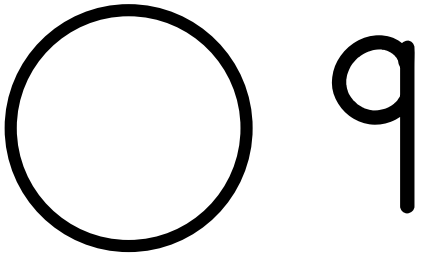

What comes before?

What comes next?

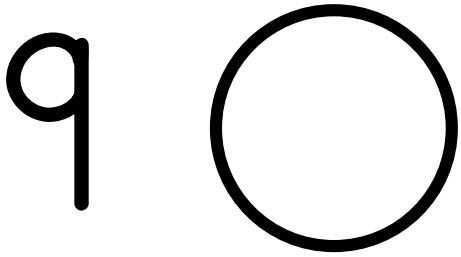

Use the images to solve the addition problem.

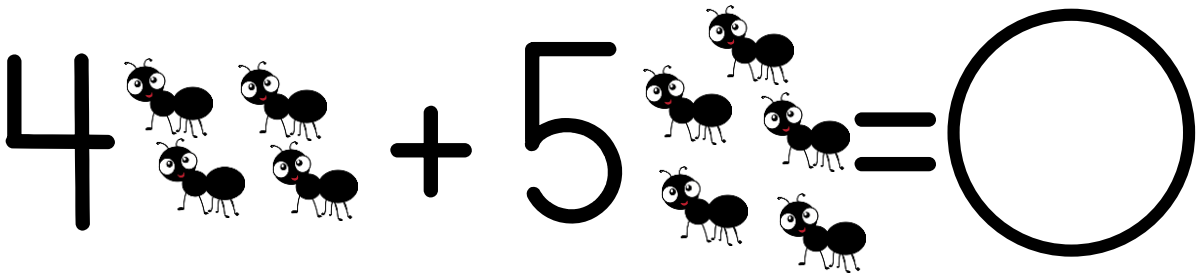

Review. Write the number word.

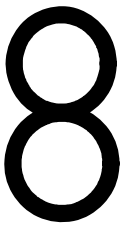

_____

_____

_____

Addition Up to 10

Name: _____ Date: _____

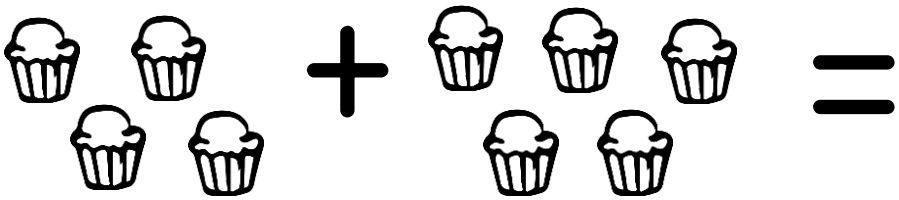

Count the items and write the number.

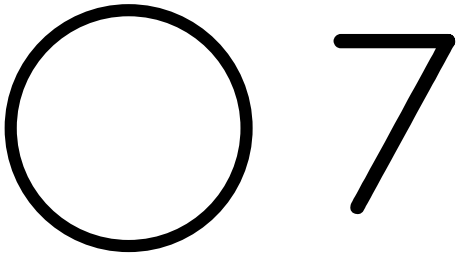

What comes before?

What comes next?

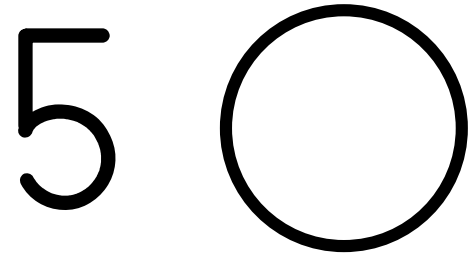

Use the images to solve the addition problem.

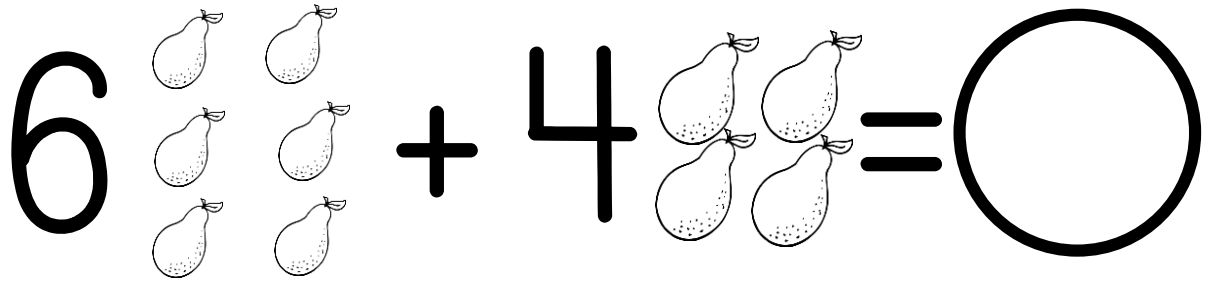

Review. Write the number word.

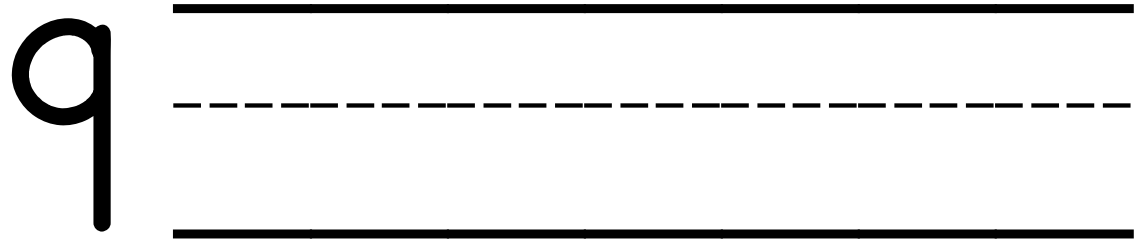

Addition Up to 10

Name: _____ Date: _____

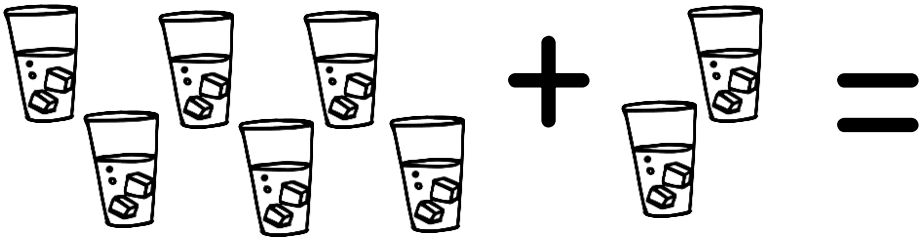

Count the items and write the number.

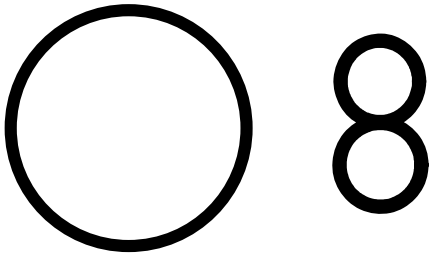

What comes before?

What comes next?

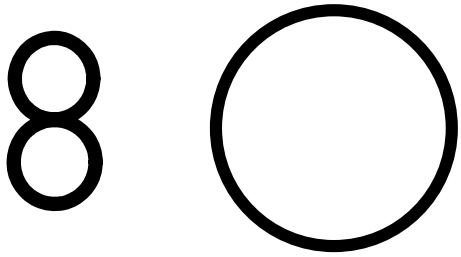

Use the images to solve the addition problem.

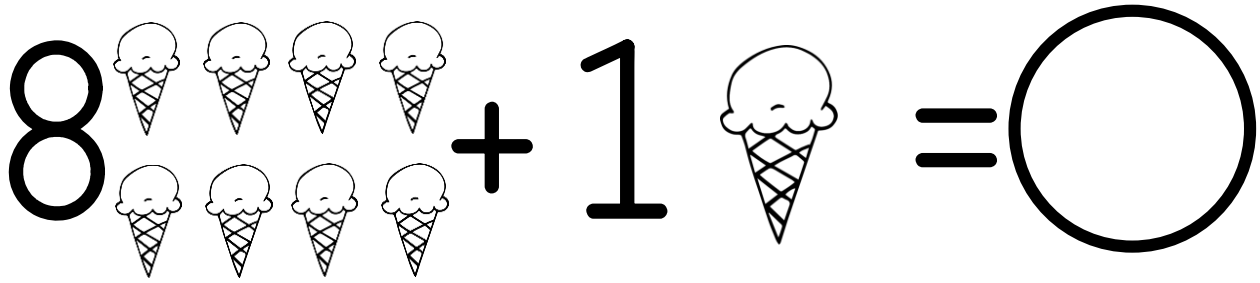

Review. Write the number word.

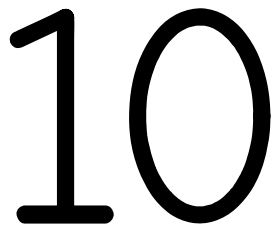

_____

_____

_____

Addition Up to

Name: _____ Date: _____

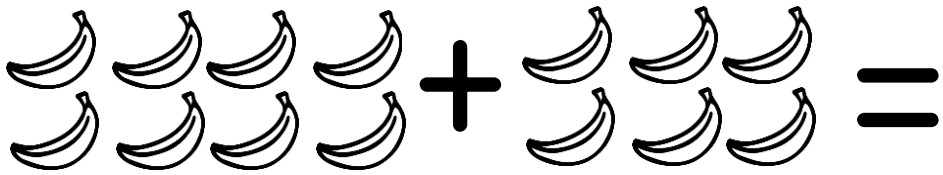

Count the items and write the number.

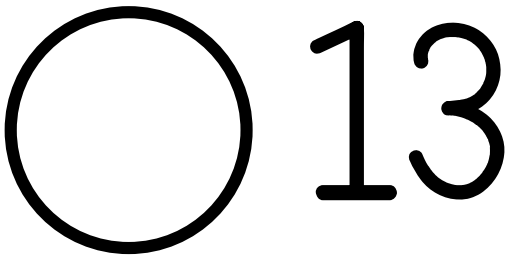

What comes before?

What comes next?

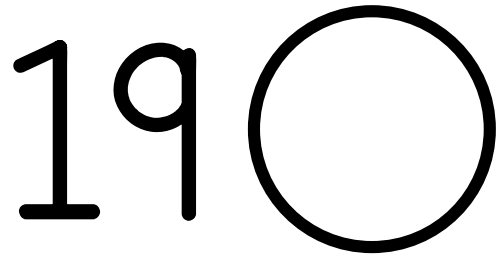

Use the images to solve the addition problem.

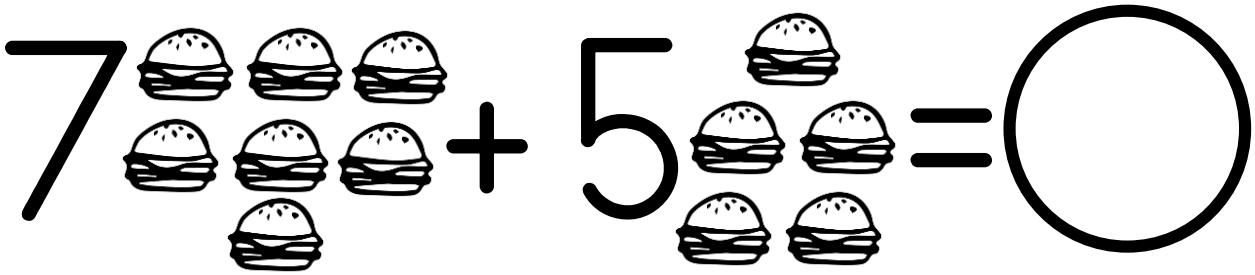

Review. Write the number word.

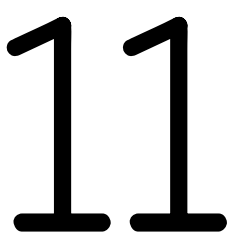

_____

_____

_____

Addition

Name: _____ Date: _____

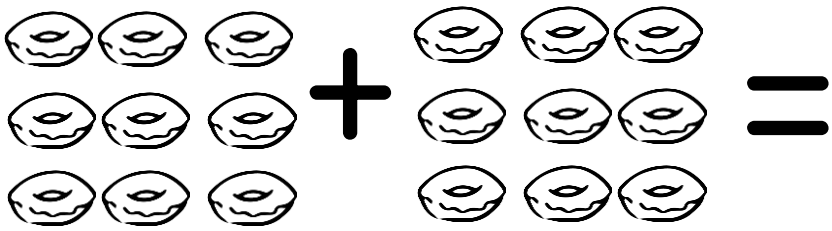

Count the items and write the number.

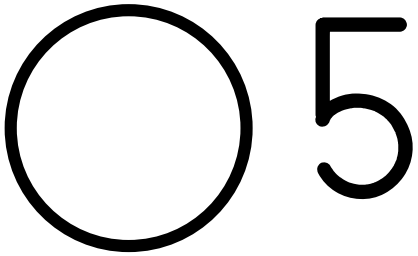

What comes before?

What comes next?

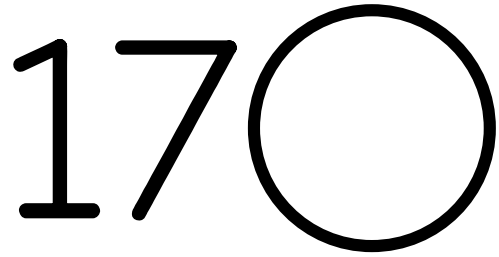

Use the images to solve the addition problem.

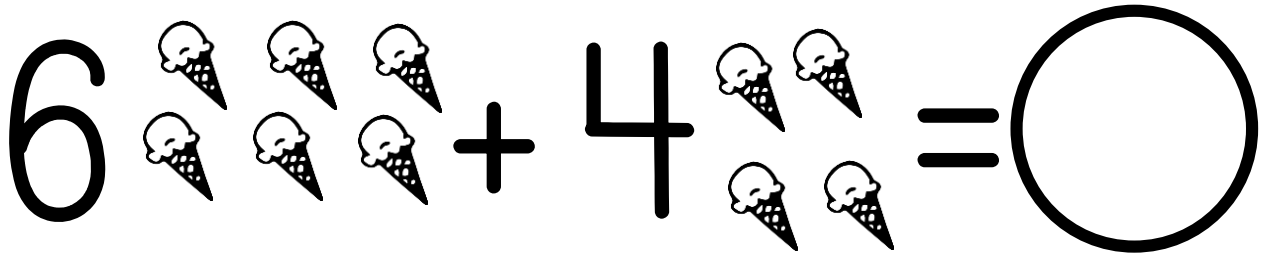

Review. Write the number word.

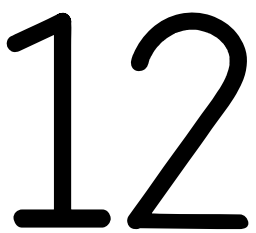

_____

_____

_____

Addition

Name: _____ Date: _____

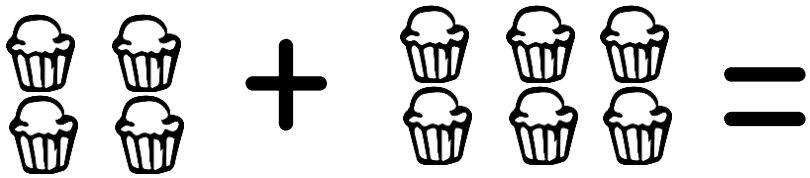

Count the items and write the number.

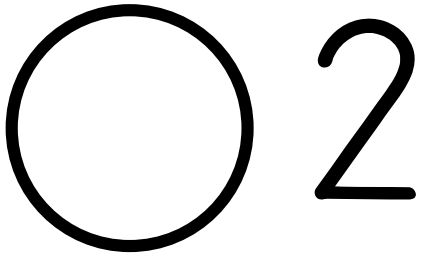

What comes before?

What comes next?

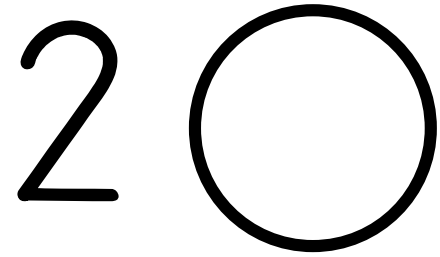

Use the images to solve the addition problem.

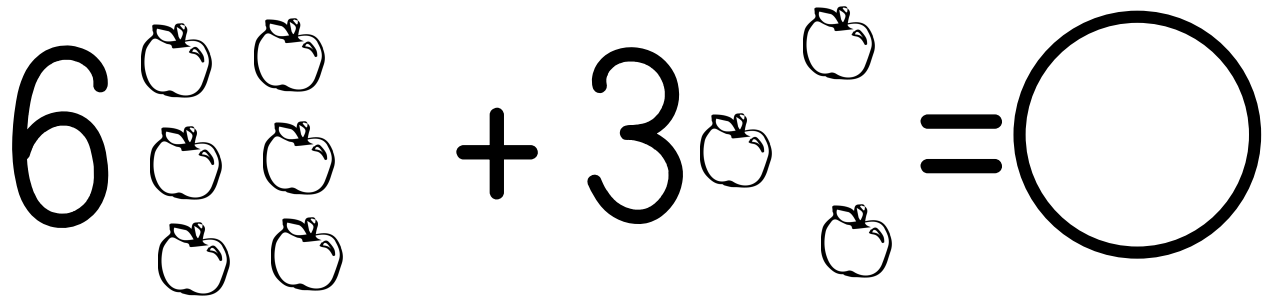

Review. Write the number word.

13 _____

miniaturemasterminds.com

Addition

Name: _____ Date: _____

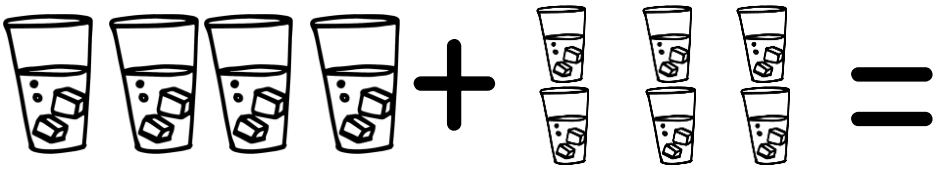

Count the items and write the number.

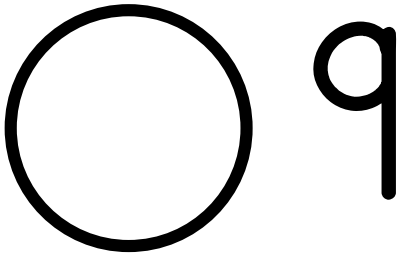

What comes before?

What comes next?

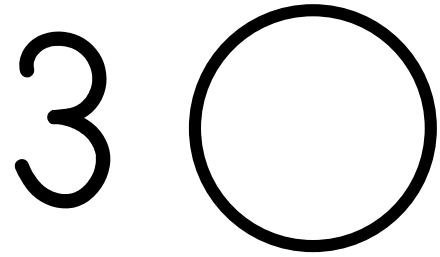

Use the images to solve the addition problem.

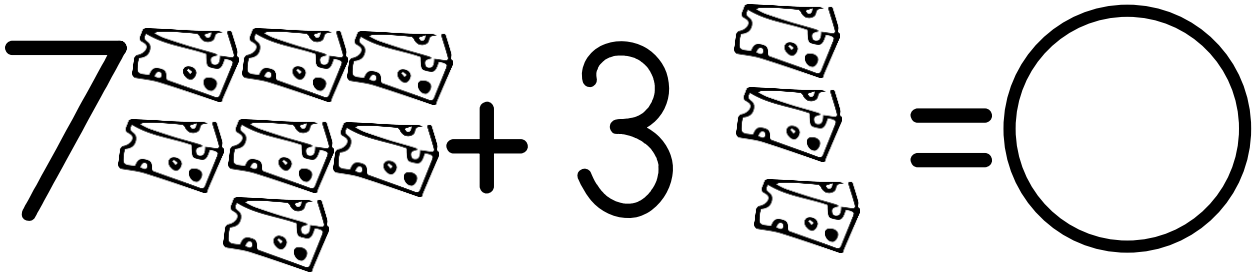

Review. Write the number word.

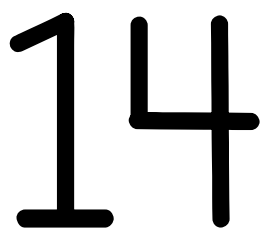

_____

_____

_____

Addition

Name: _____ Date: _____

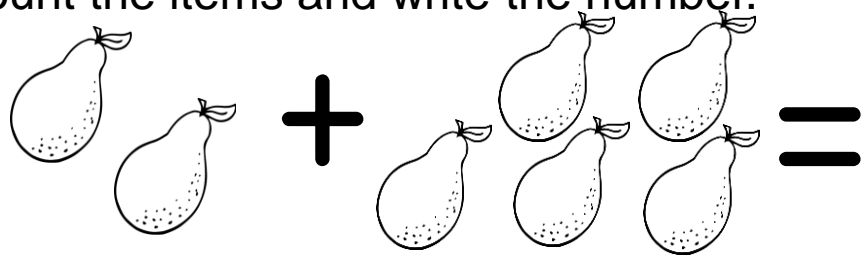

Count the items and write the number.

What comes before?

○ 11

What comes next?

11 ○

Use the images to solve the addition problem.

5 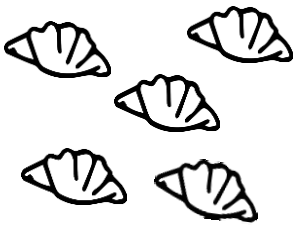 + 5 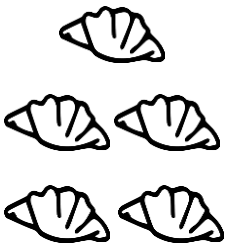 = ○

Review. Write the number word.

15 _____

_____

_____

Addition

Name: _____ Date: _____

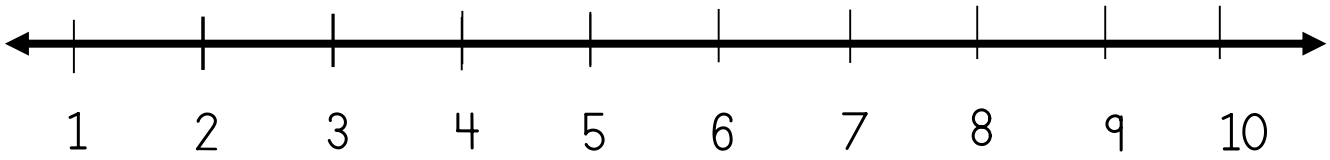

Count the items and write the number.

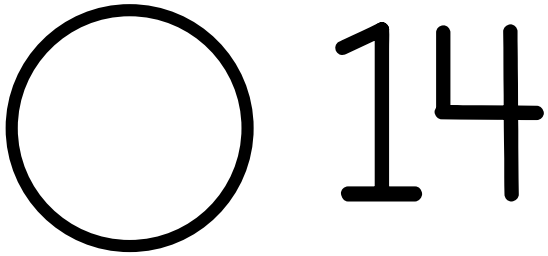

What comes before?

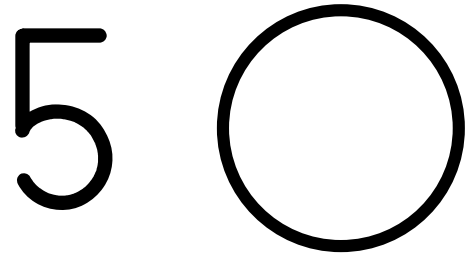

What comes next?

Use the number line to find the sum of the problems.

Put your finger on 2. Count over 5 numbers.

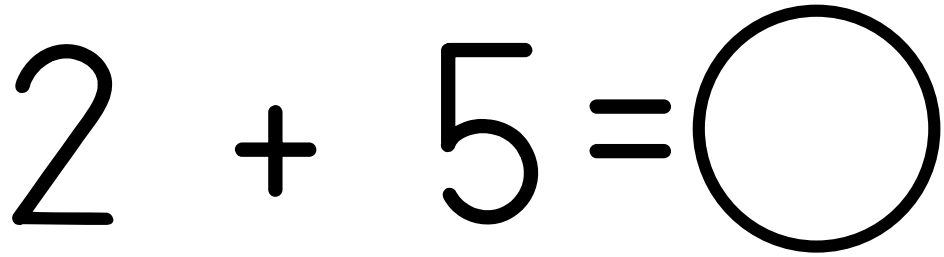

Review. Write the number word.

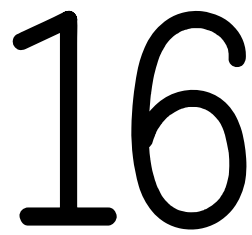

_____

_____

_____

Addition

Name: _____ Date: _____

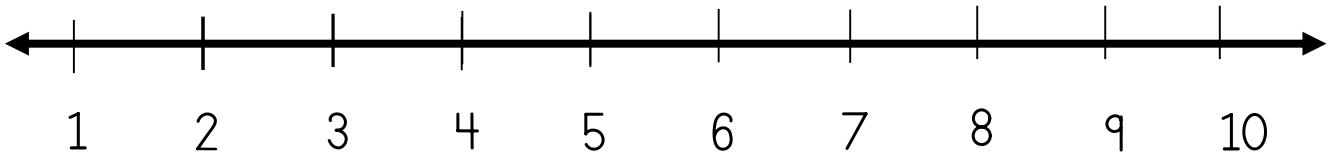

Count the items and write the number.

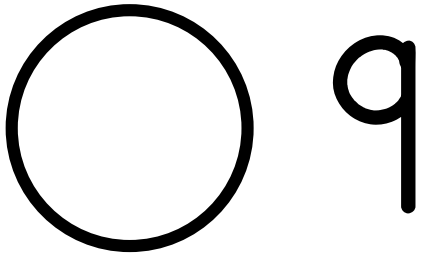

What comes before?

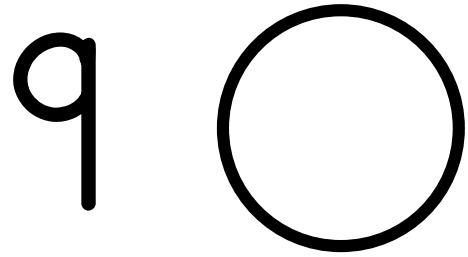

What comes next?

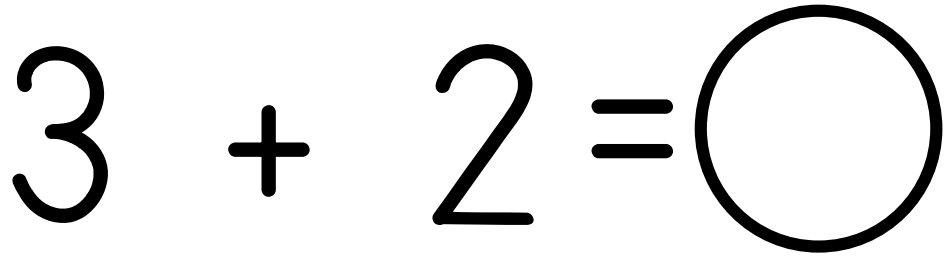

Use the number line to find the sum of the problems.

Put your finger on 3. Count over 2 numbers.

Review. Write the number word.

17 _____

_____

_____

Addition

Name: _____ Date: _____

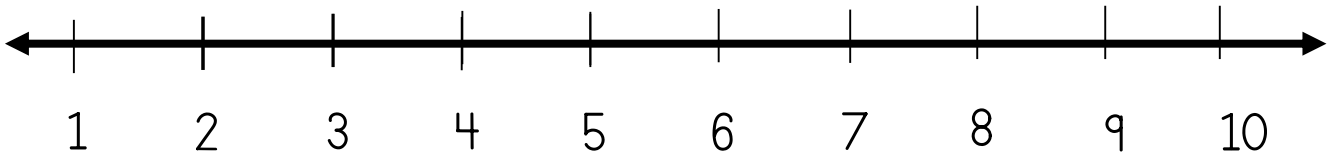

Count the items and write the number.

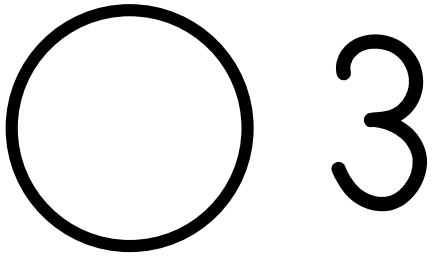

What comes before?

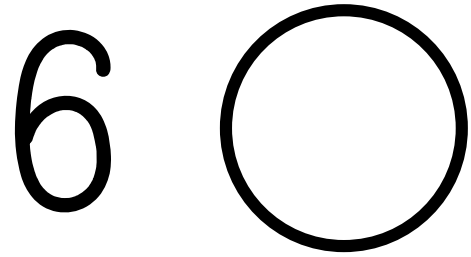

What comes next?

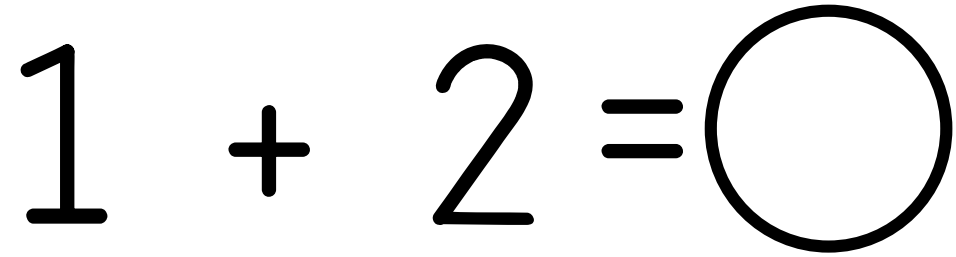

Use the number line to find the sum of the problems.

Put your finger on 1. Count over 2 numbers.

Review. Write the number word.

18 _____

_____

_____

Addition

Name: _____ Date: _____

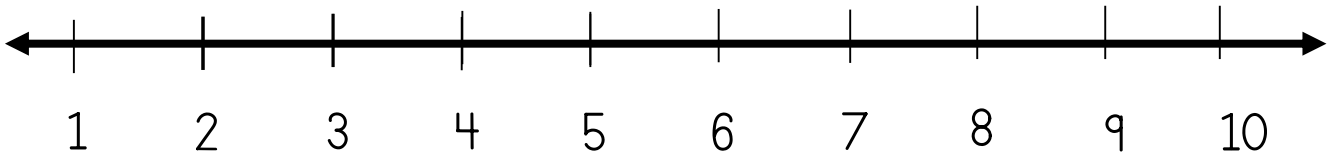

Count the items and write the number.

What comes before?

○ 6

What comes next?

2 ○

Use the number line to find the sum of the problems.

Put your finger on 5. Count over 3 numbers.

5 + 3 = ○

Review. Write the number word.

19 _____

Addition

Name: _____ Date: _____

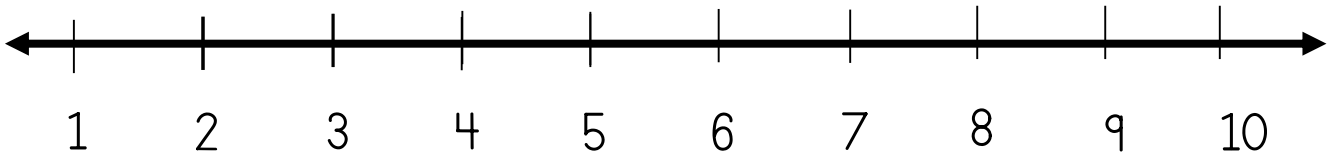

Count the items and write the number.

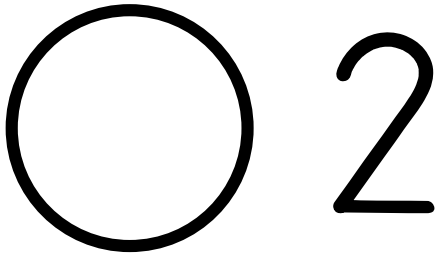

What comes before?

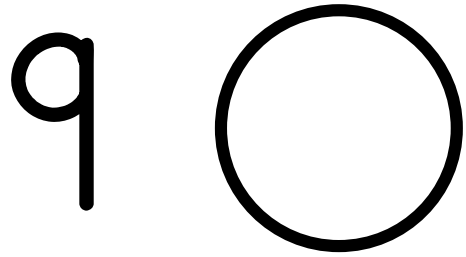

What comes next?

Use the number line to find the sum of the problems.

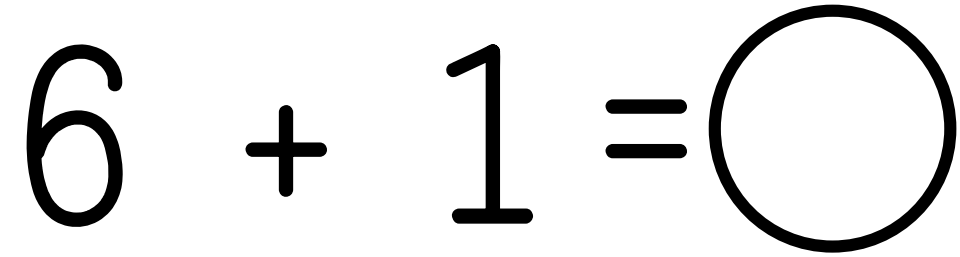

Put your finger on 6. Count over 1 number.

Review. Write the number word.

20 _____

_____

_____

Find the Sum

Name: _____ Date:_____

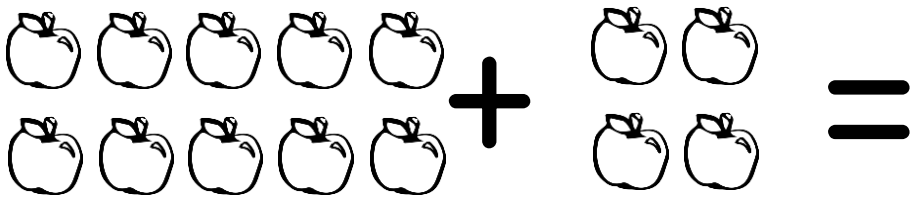

Count the items and write the number.

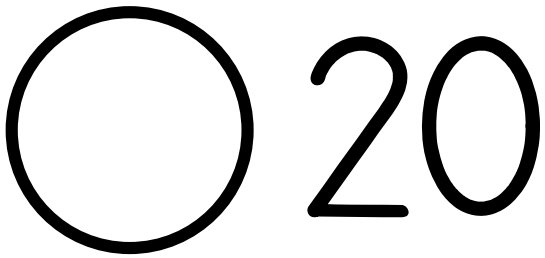

What comes before?

What comes next?

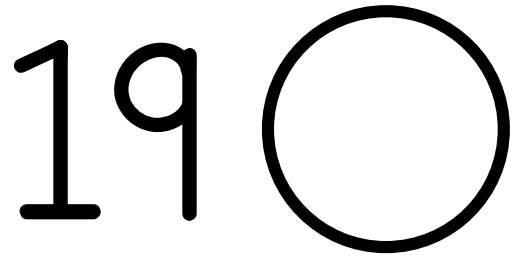

Use the images to find the sum.

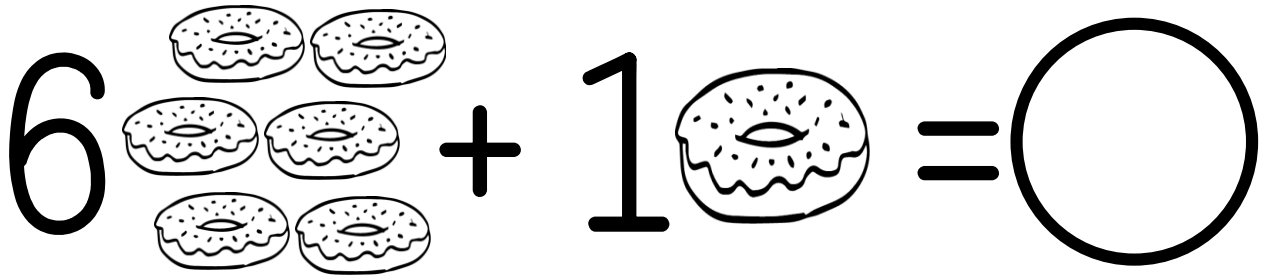

Review. Write the number.

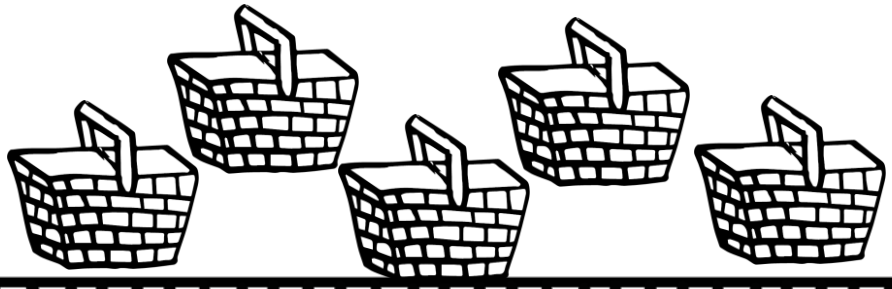

Addition

Name: _____ Date: _____

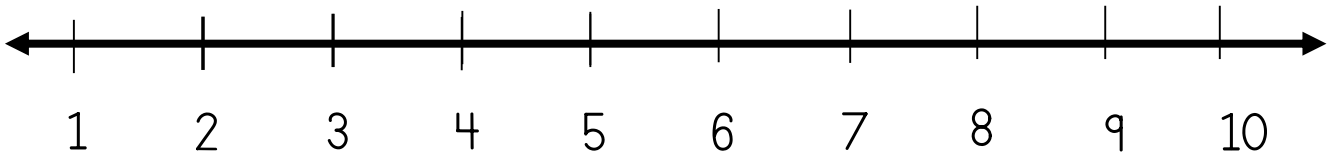

Use the number line to finish the page.

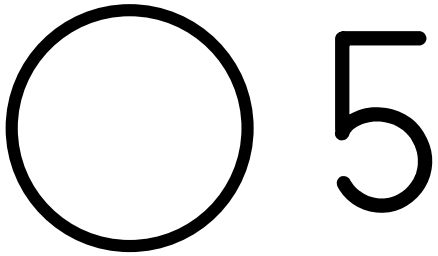

What is 2 more?

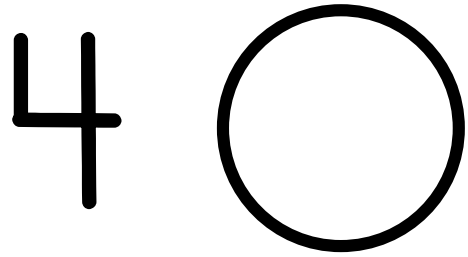

What is 2 less?

Use the number line to find the sum of the problems.

1	1	2	9
+ 2	+ 4	+ 3	+ 1
_____	_____	_____	_____

1 2 3 4 5 6 7 8 9 10

Addition

Name: _____ Date: _____

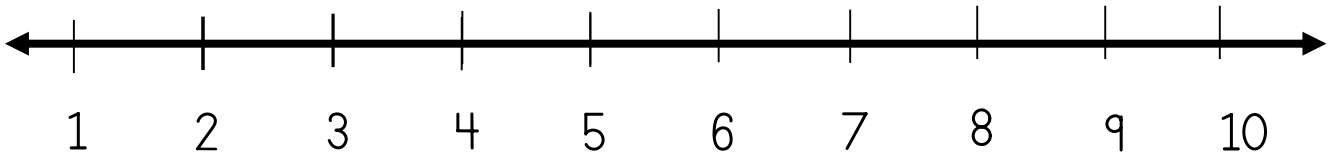

Use the number line to finish the page.

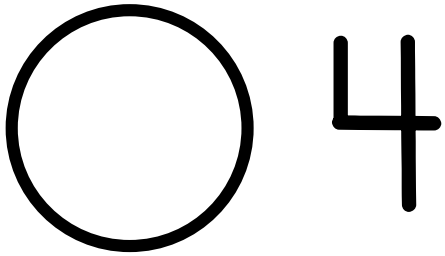

What comes before?

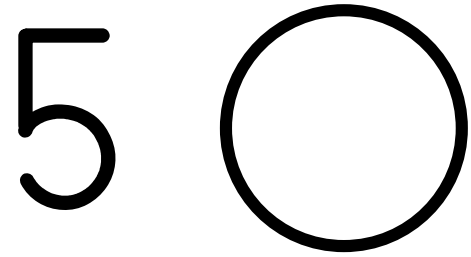

What comes next?

Use the number line to find the sum of the problems.

3	2	6	3
+ 4	+ 5	+ 2	+ 7
_____	_____	_____	_____

miniaturemasterminds.com

Addition

Name: _____ Date: _____

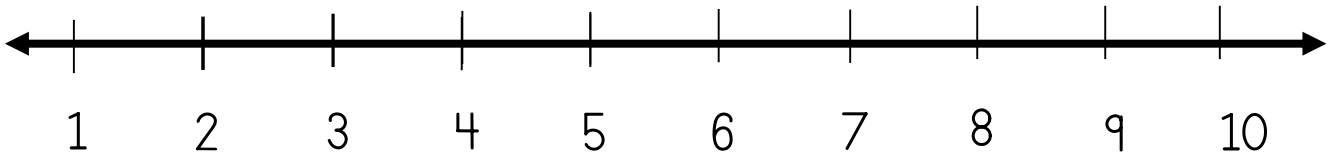

Use the number line to finish the page.

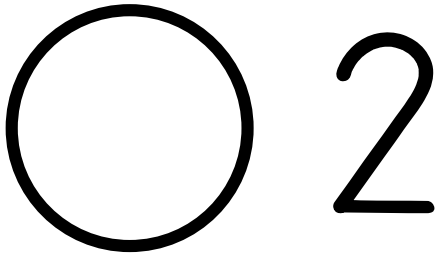

What comes before?

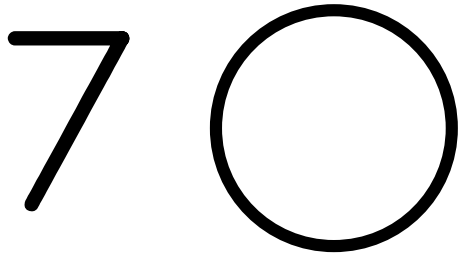

What comes next?

Use the number line to find the sum of the problems.

3	2	3	4
+ 6	+ 2	+ 3	+ 2
_____	_____	_____	_____

Ten Frame

Name: _____ Date:_____

Color in the ten frame.

3

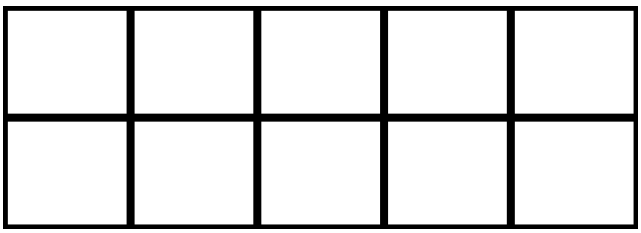

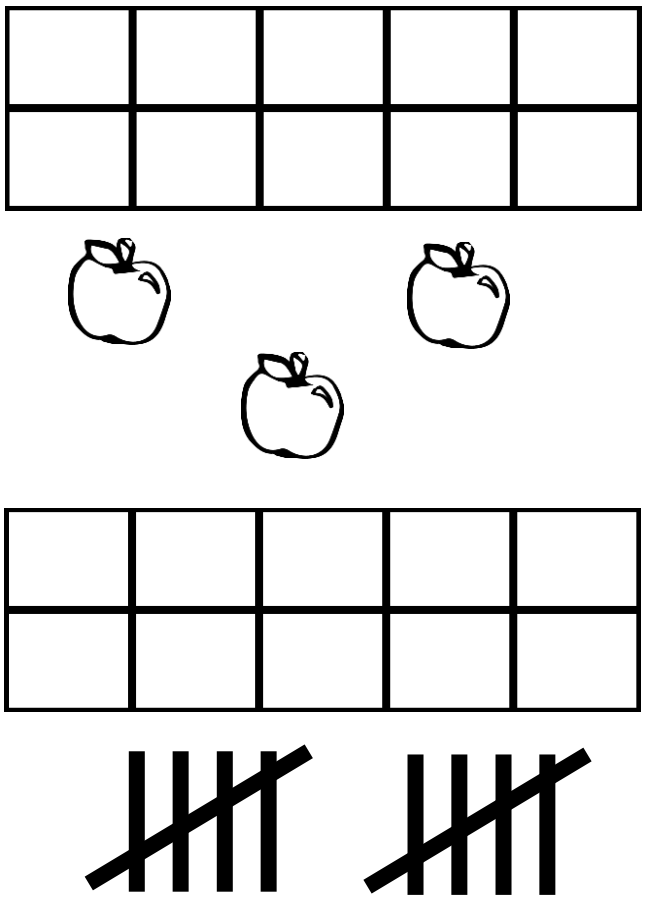

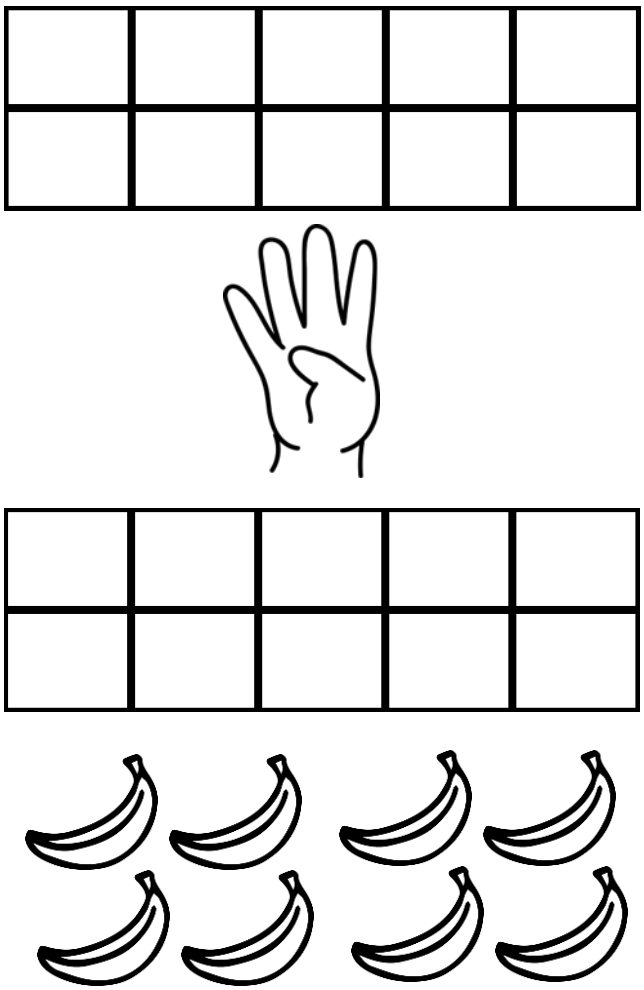

Ten Frame

Name: _____ Date:_____

Count the items and fill in the 10 frame

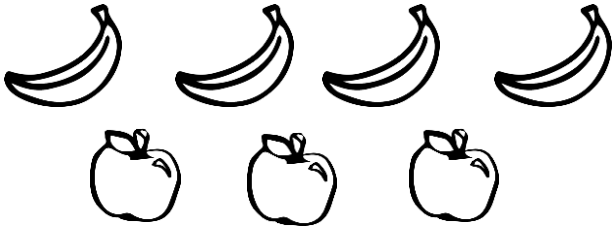

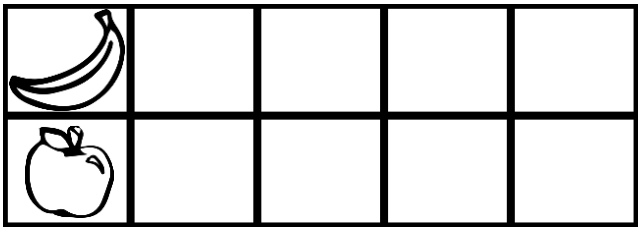

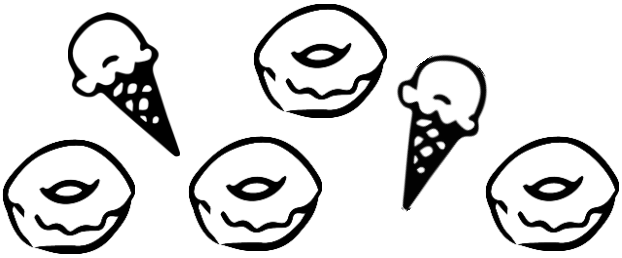

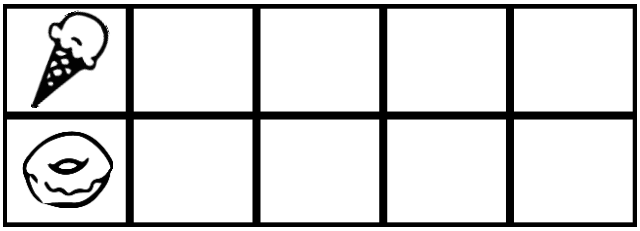

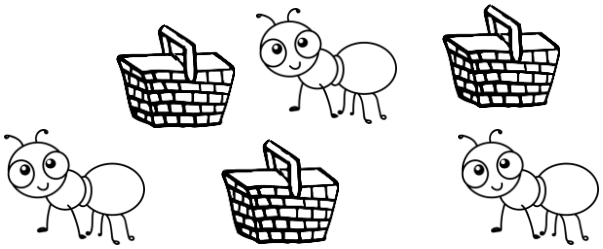

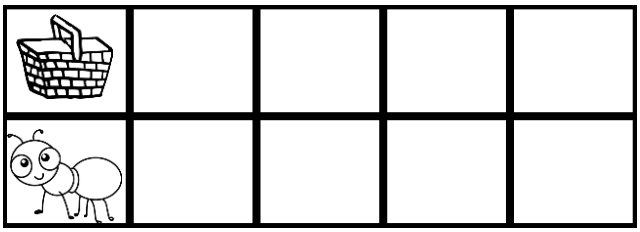

Use the ten frame to count up to ten.

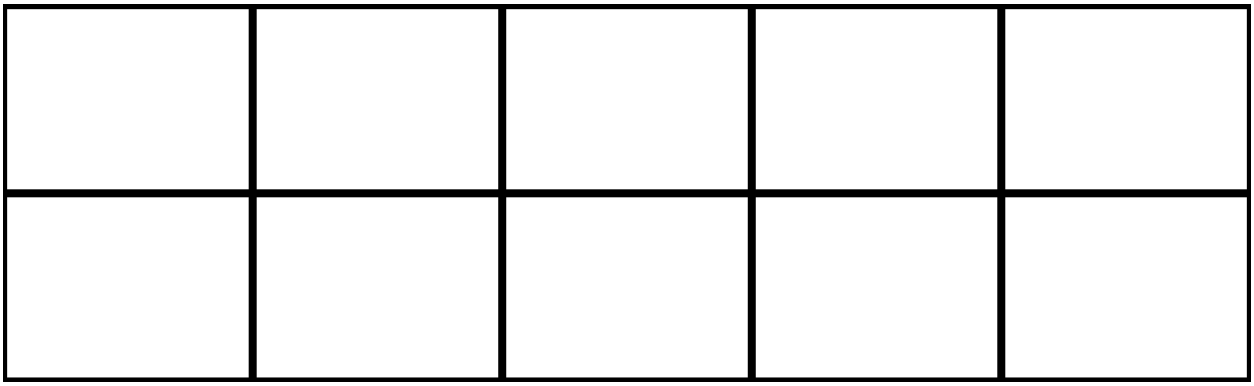

miniaturemasterminds.com

Ten Frame

Name: _____ Date:_____

Color in the ten frame.

7

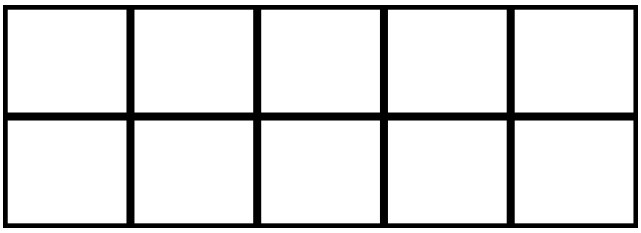

Color in the ten frame.

5

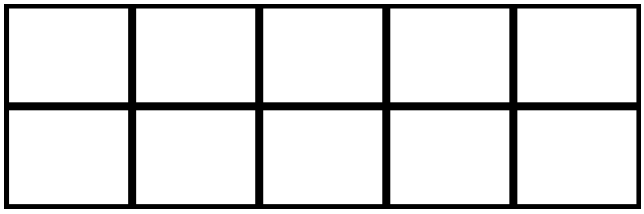

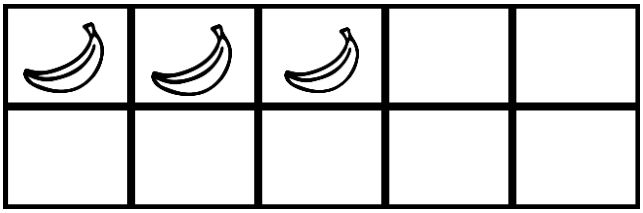

+ = 10

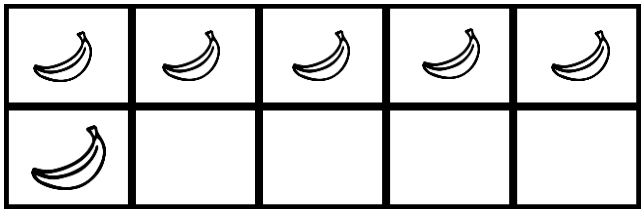

+ = 10

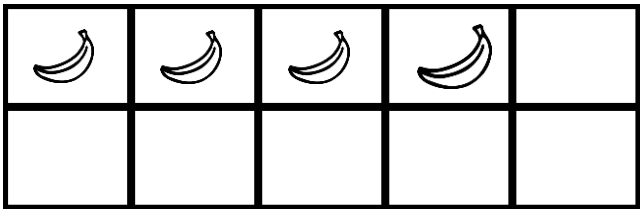

+ = 10

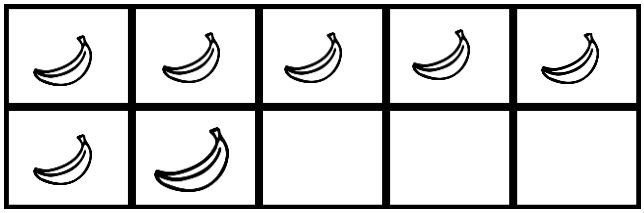

+ = 10

miniaturemasterminds.com

Count By 2

Name: _____ Date:_____

Count by two filling in the numbers.

1 __ 3 __ 5 __ 6 __ 7 __ 9

Finish the pattern.

2, 4, 6 __ __

What is 2 more than each?

5 ☐ 3 ☐

Count by two up to ten.

_____ _____ _____ _____ _____ _____ _____ _____ _____ _____

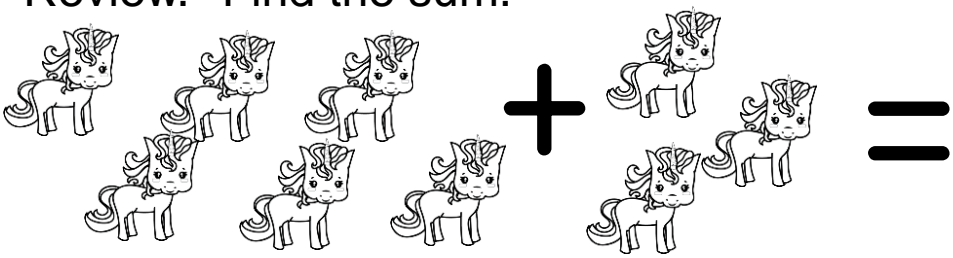

Review. Find the sum.

Count By 5

Name: _____ Date: _____

Count by five.

5 ___ ___ ___ ___

Finish the pattern.

5, 10, 15, ___

What is 2 more than each?

4 ☐ 6 ☐

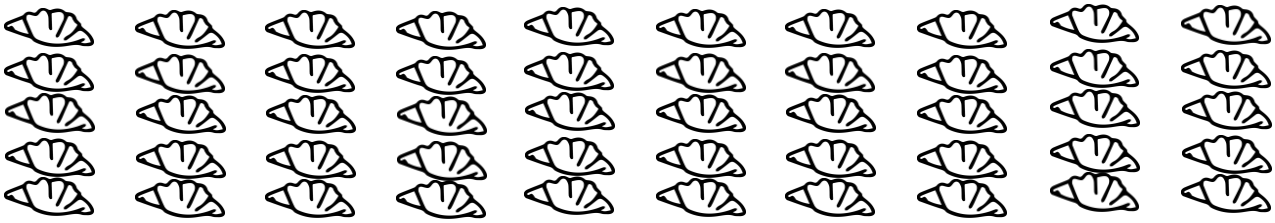

Count by 5 up to 50.

___ ___ ___ ___ ___ ___ ___ ___ ___ ___

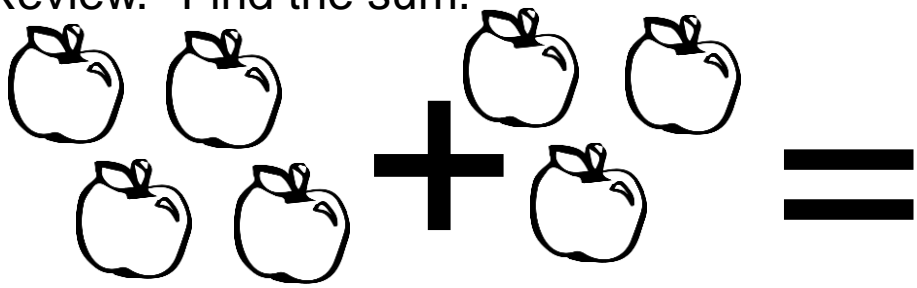

Review. Find the sum.

Count By 10

Name: _____ Date:_____

Count by ten filling in the numbers.

10 _ 30 _ _

Finish the pattern.

10, 20, 30____

What is 2 more than each?

8 ☐ 7 ☐

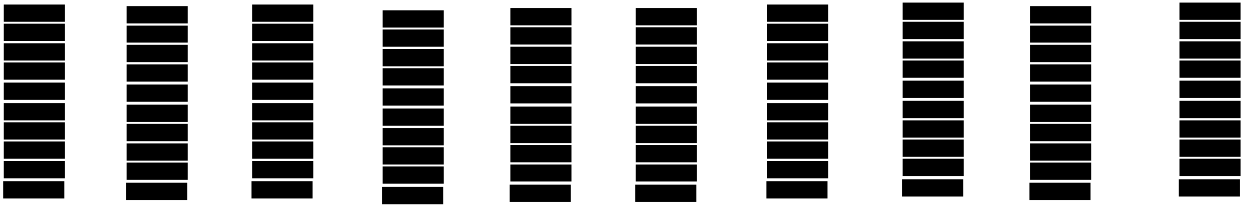

Count by ten up to 100.

____ ____ ____ ____ ____ ____ ____ ____ ____ ____

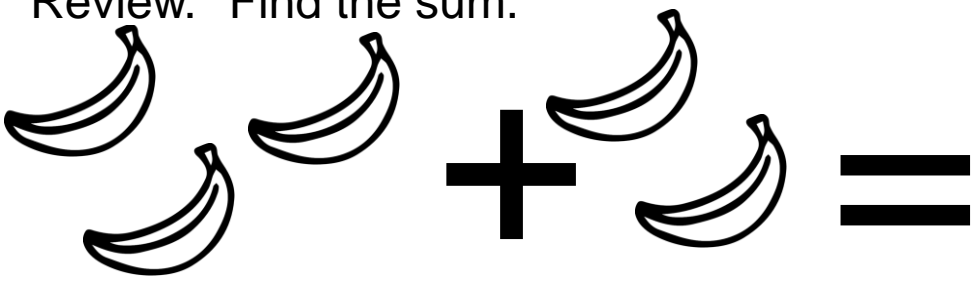

Review. Find the sum.

Word Problems

Name: _____ Date:_____

Read the statement and find the sum.

1.

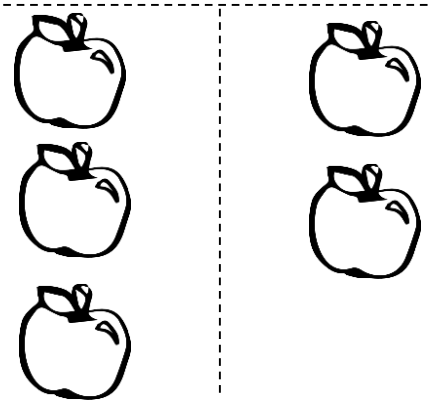

Jack has 3 apples and Annie has 2 apples.
How many apples do they have together?

Jack Annie

3 + 2 =

2. Max has 2 apples and Harry has 4 apples.
How many apples do they have together?

Max Harry

□ + □ = □

Fractions - 1/2

Name: _____ Date:_____

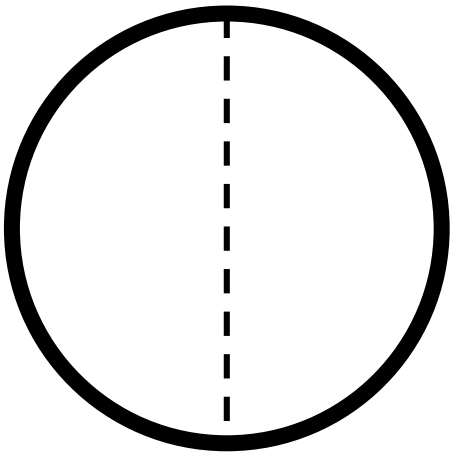

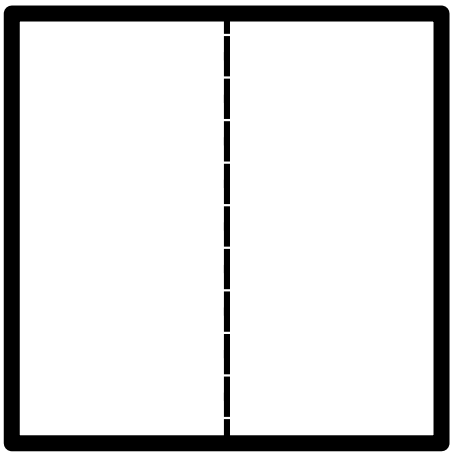

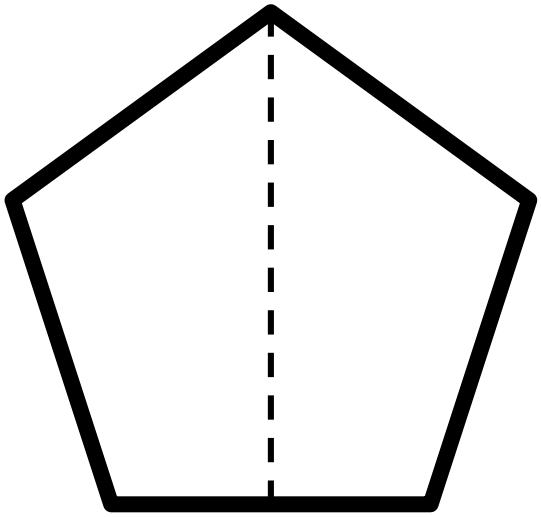

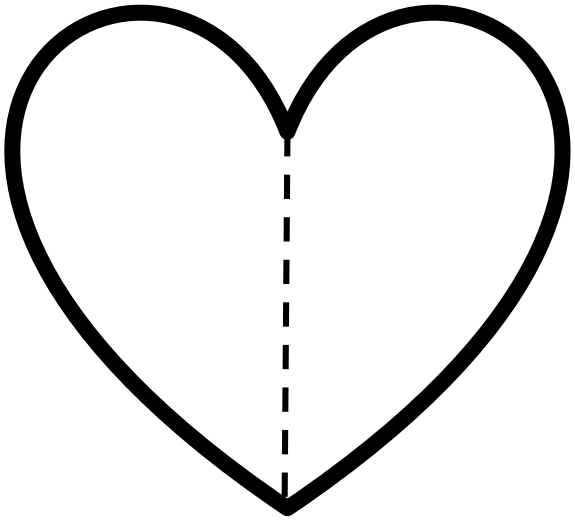

Color ½ of each shape.

miniaturemasterminds.com

Fractions - 1/3

Name: _____ Date: _____

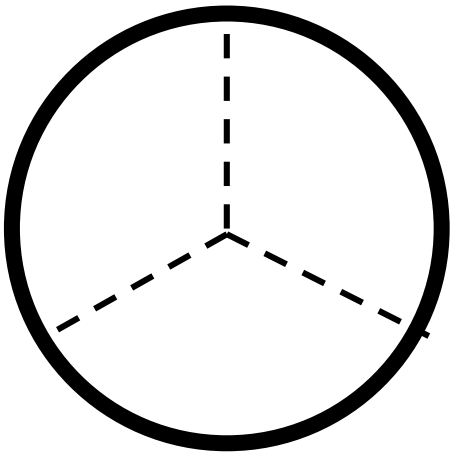

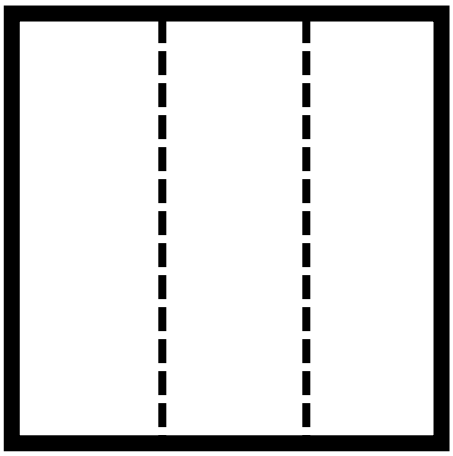

Color 1/3 of each shape.

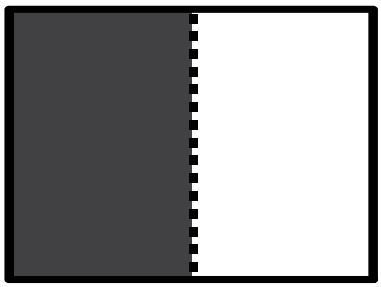

What is the fraction of the shaded part?

1/2

1/3

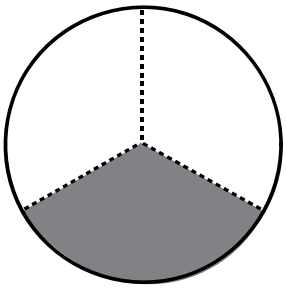

1/2

1/3

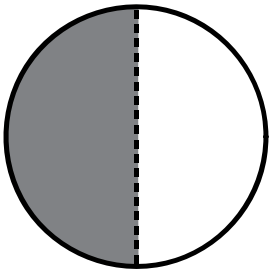

1/2

1/3

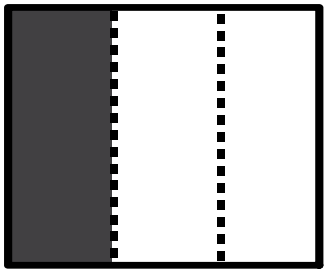

1/2

1/3

miniaturemasterminds.com

Fractions - 2/3

Name: _____ Date:_____

Color 2/3 of each shape.

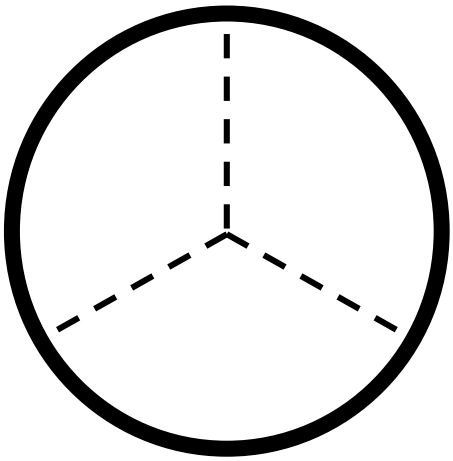

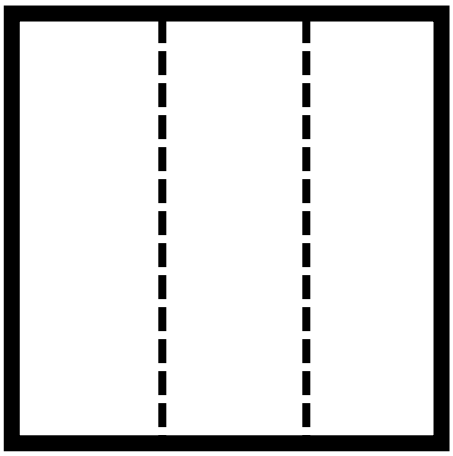

Circle the image that shows 2/3 shaded.

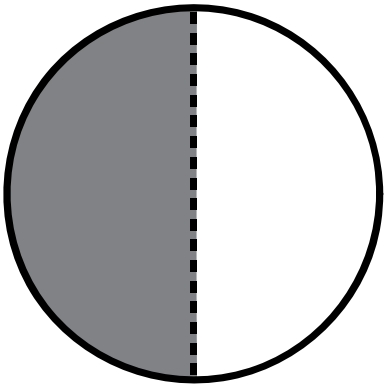

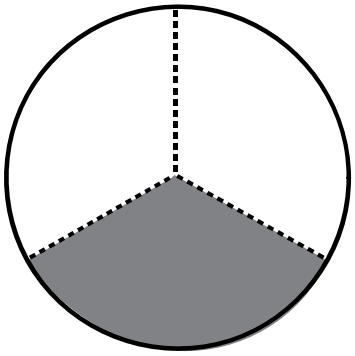

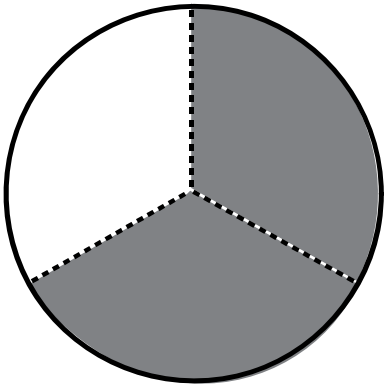

Review. Find the sums. 4 + 3 = 2 + 4 =

Above or Below?

Name: _____ Date:_____

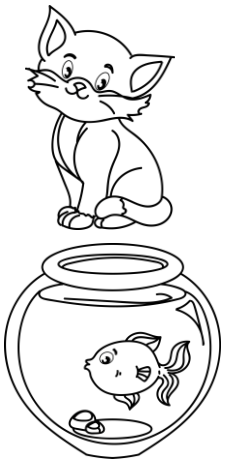

Is the cat above or below the fish?

Above

Below

Color the shape above the square red.
Color the shape below the triangle green.

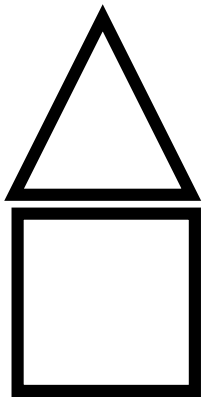

Draw a sun above the barn. Draw a tree below the cloud.

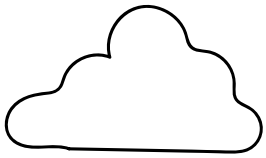

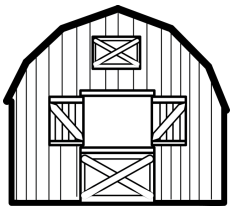

Review. Color in the ten frame.

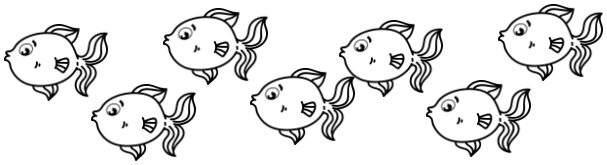

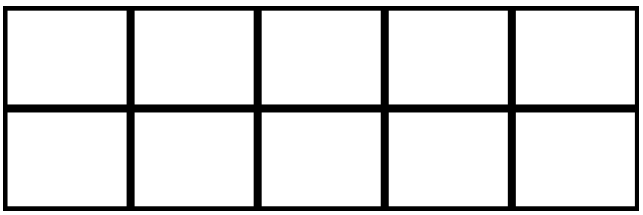

Is There Enough?

Name: _____ Date:_____

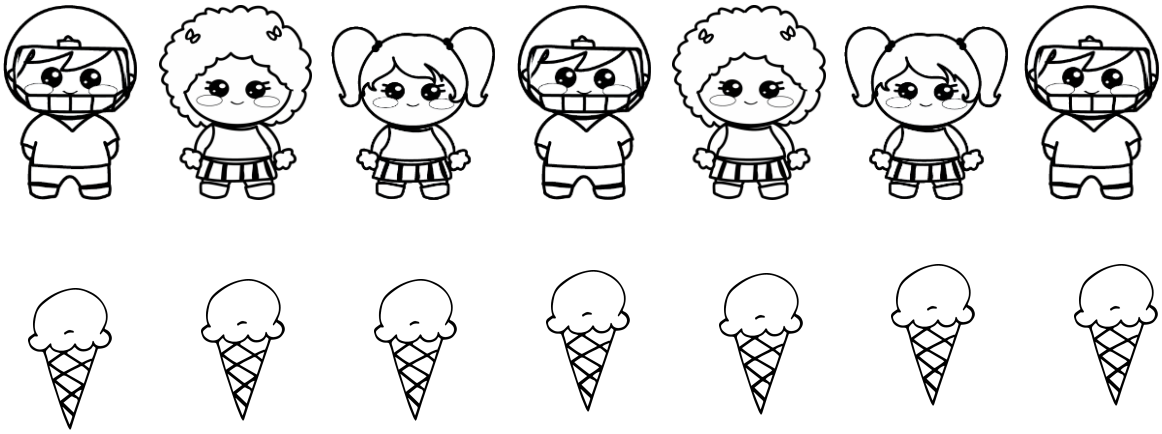

Is there enough ice cream for each child to get one?

Is there enough footballs for each player to get one?

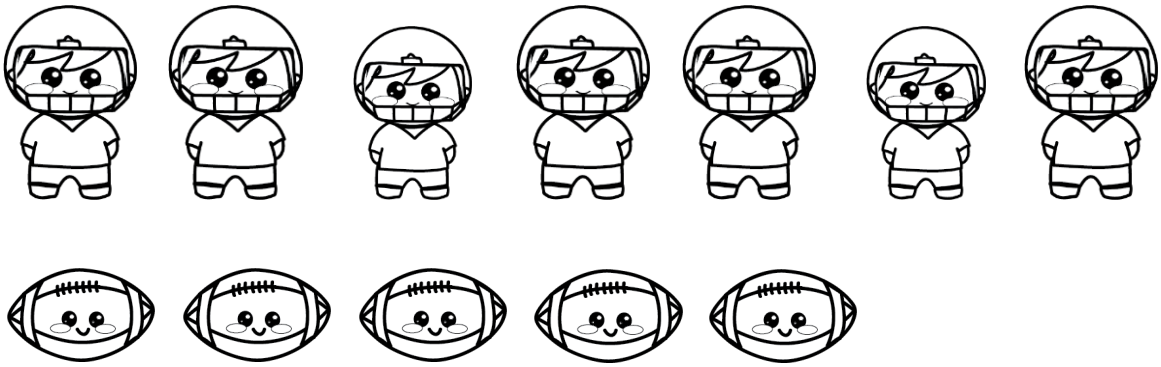

Review.

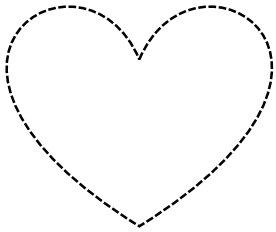

heart

Comparing More or Less?

Name: _____ Date:_____

Circle the group with more.

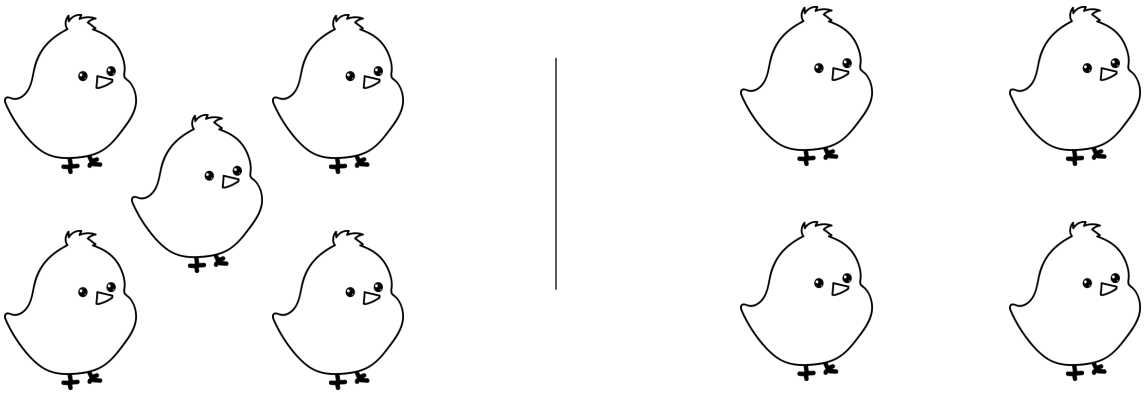

Draw a group with 1 more than this group.

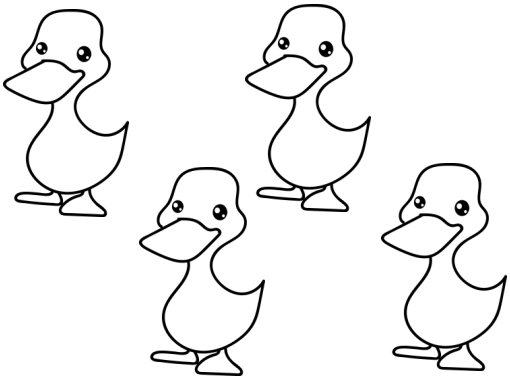

Review. Color in an ABAB pattern.

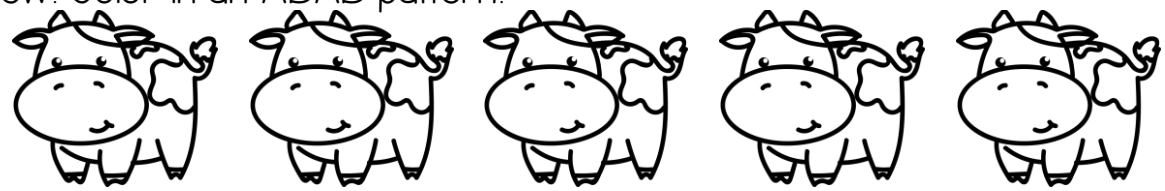

Which is the Largest?

Name: _____ Date:_____

Circle the one that is larger than the others.

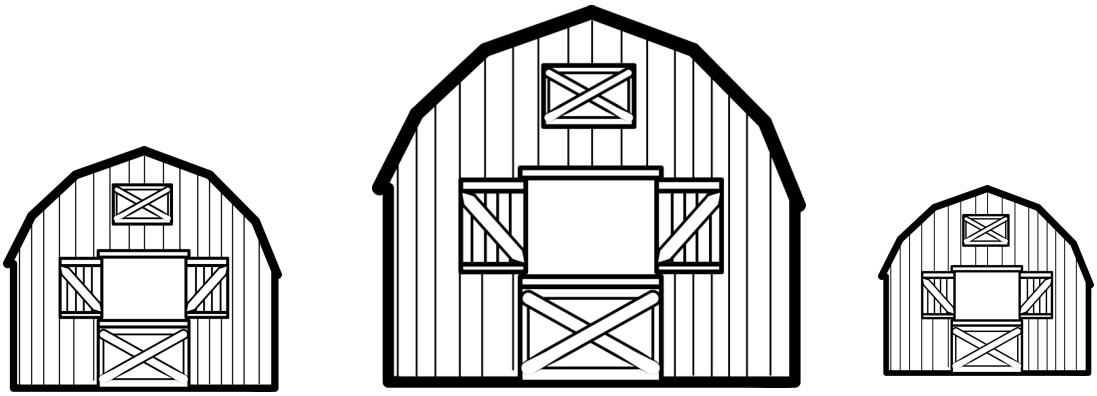

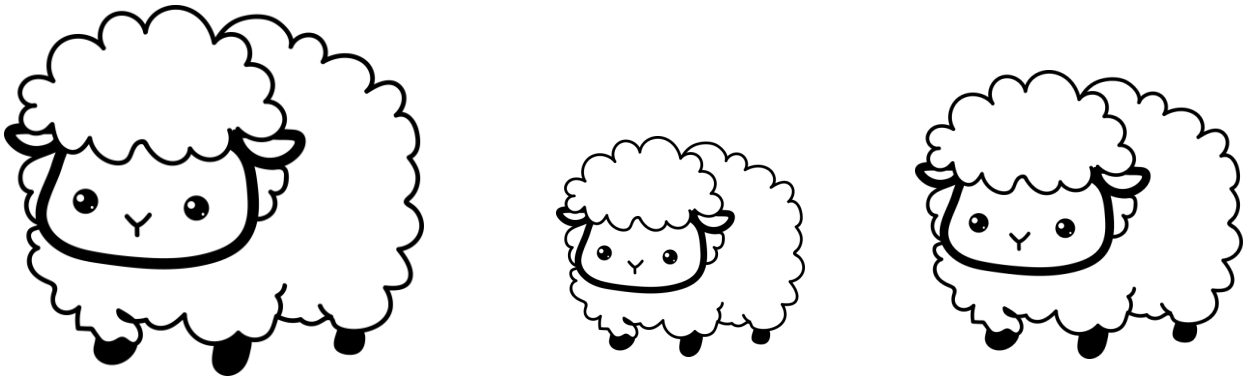

Review. Finish the pattern.

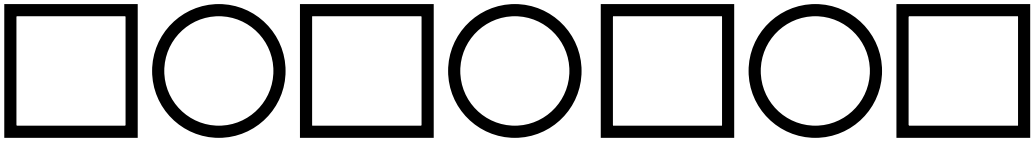

Which is the Smallest?

Name: _____ Date:_____

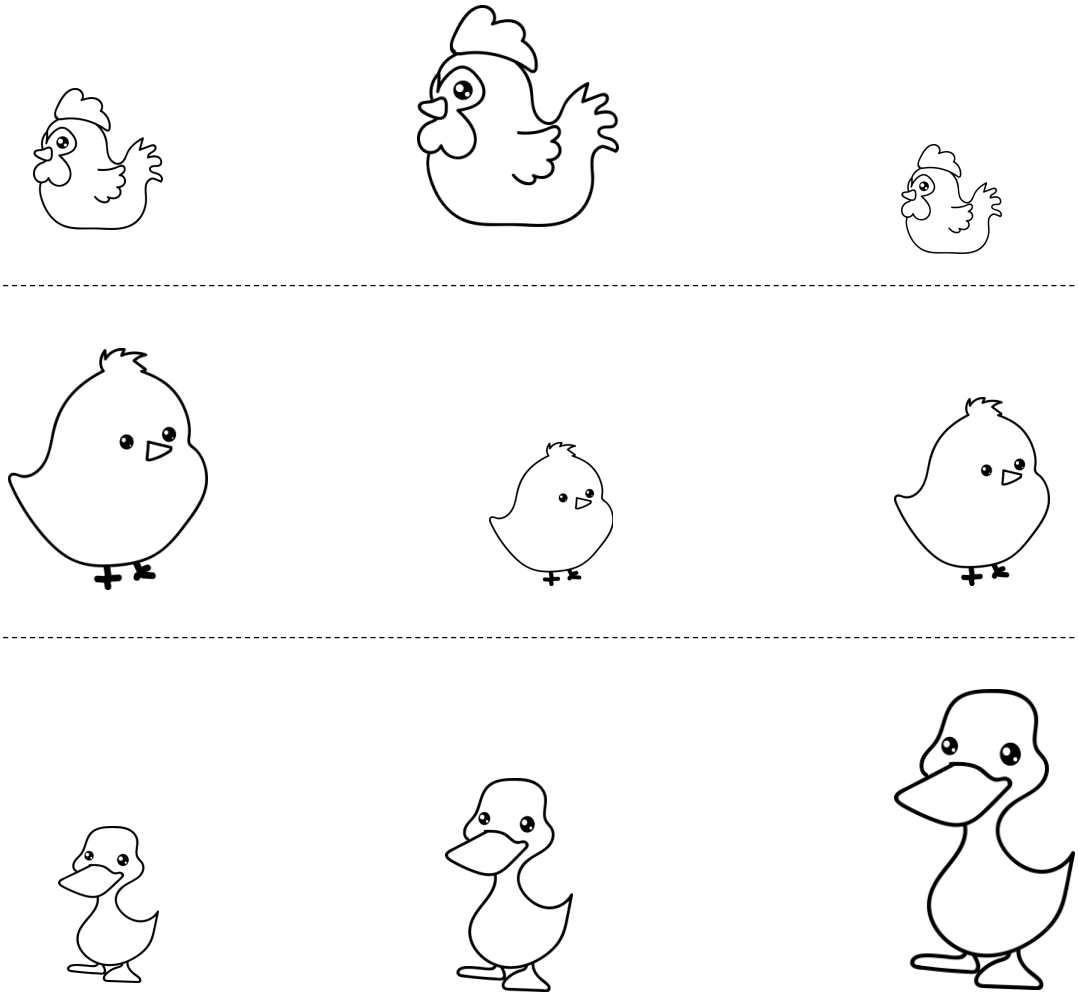

Circle the one that is smaller than the others.

Review. Finish up to 10.

0 1 2 3 4 5

Review - Comparing

Name: _____ Date:_____

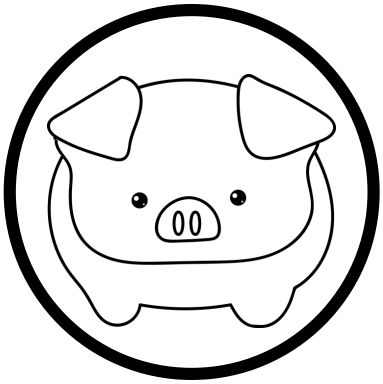

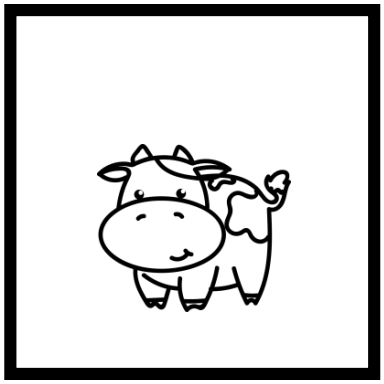

Is the image in the circle smaller or larger than the image in the square?

Smaller

Larger

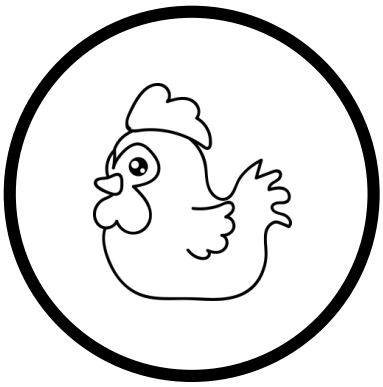

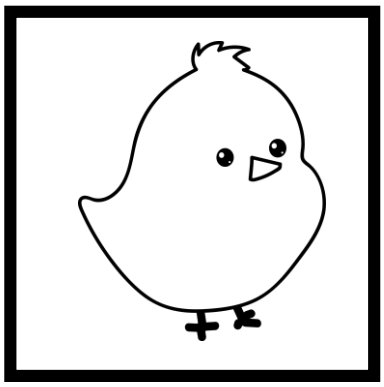

Smaller

Larger

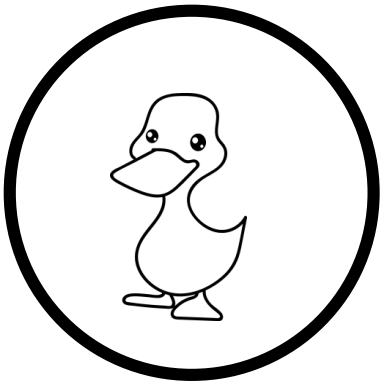

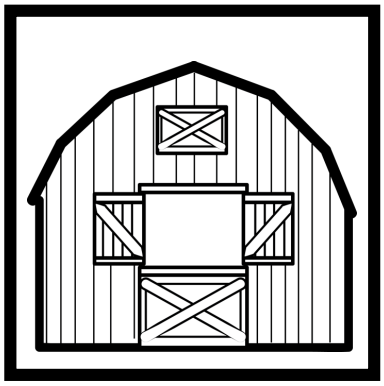

Smaller

Larger

Subtraction

Name: _____ Date:_____

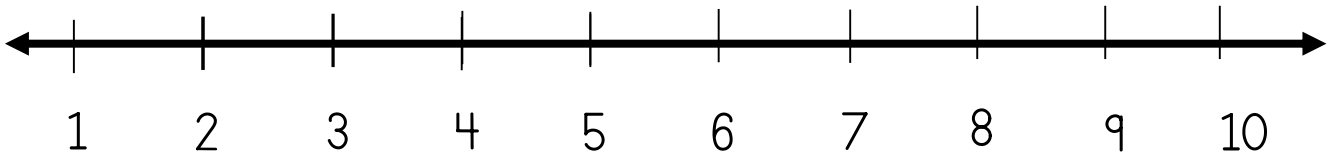

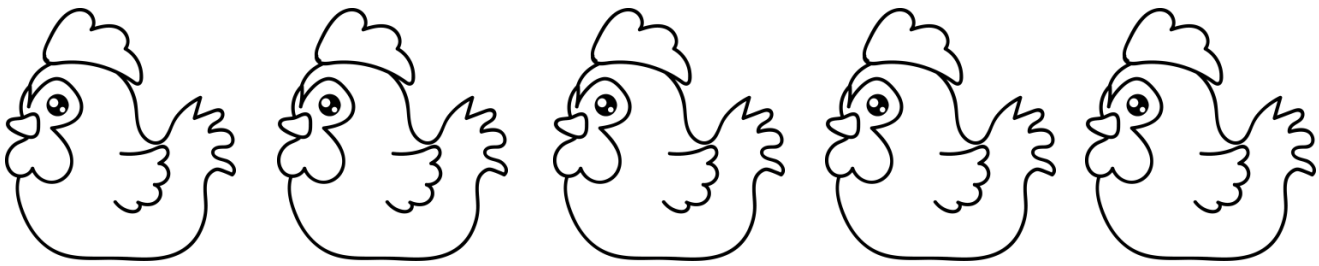

Use the number line to finish the page.

I had 5 chickens.

3 ran away.

Now I have ____

5 – 3 =_____

Review.

4	3	7	9
+ 2	+ 1	+ 4	+ 2
____	____	____	____

miniaturemasterminds.com

Subtraction

Name: _____ Date:_____

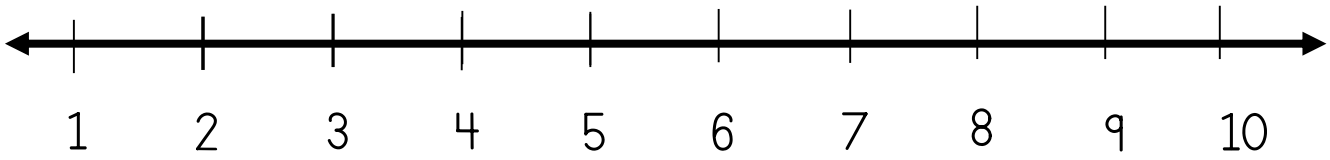

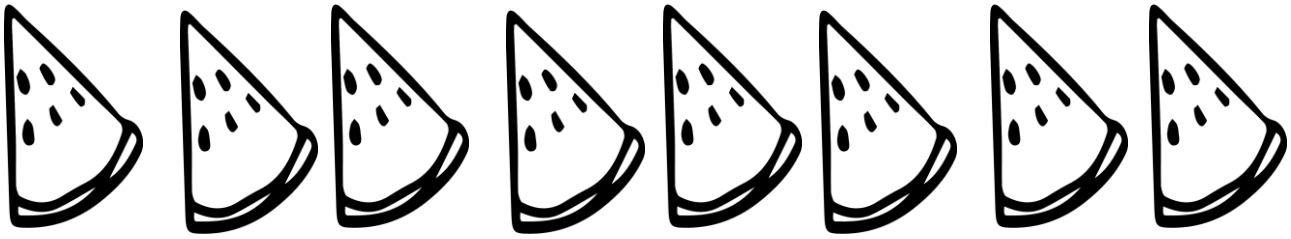

Use the number line to finish the page.

I had 8 slices of watermelon.

I ate 5 slices of watermelon.

Now I have ____ 8 – 5 =_____

Review. What comes next?

2 ○ 6 ○

Subtraction

Name: _____ Date:_____

Use the images to find the differences.

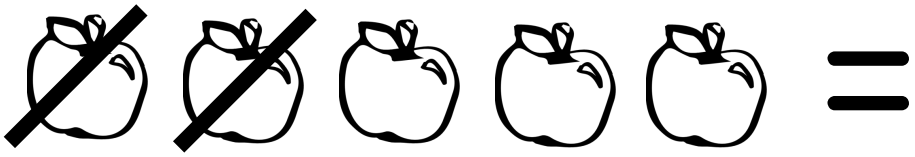

5 - 2

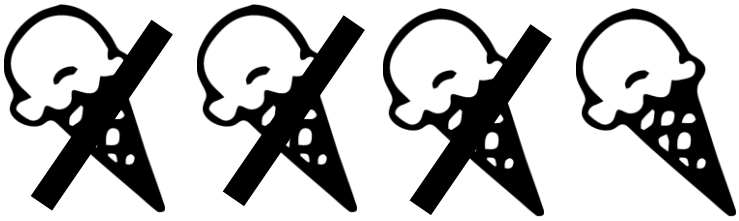

4 - 3

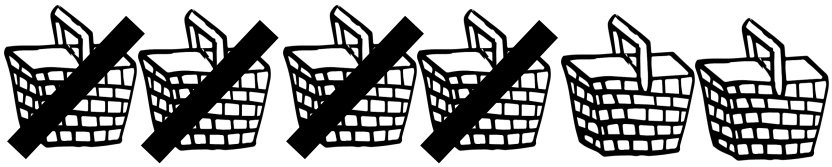

6 - 4

Review.

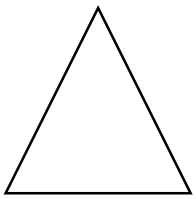

How many corners does a triangle have?

miniaturemasterminds.com

Subtraction

Name: _____ Date:_____

Use the images to find the differences.

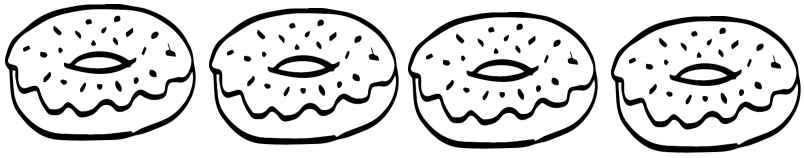

=

4 - 1

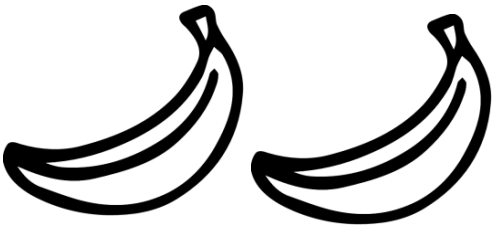

=

2 - 1

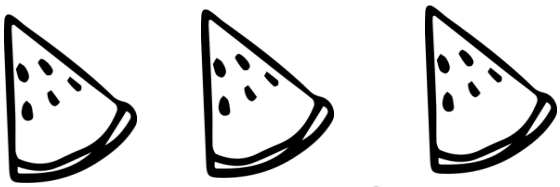

=

3 - 2

Review.

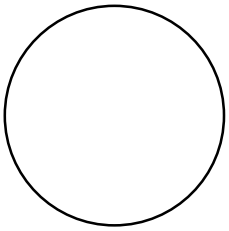

How many corners does a circle have?

Subtraction

Name: _____ Date:_____

Use the images to find the differences.

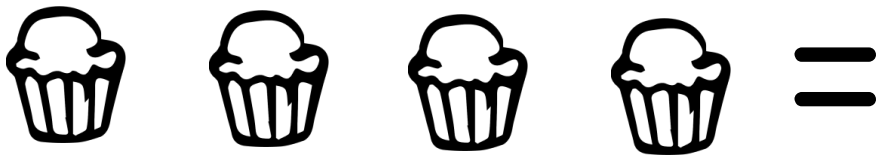

4 - 3

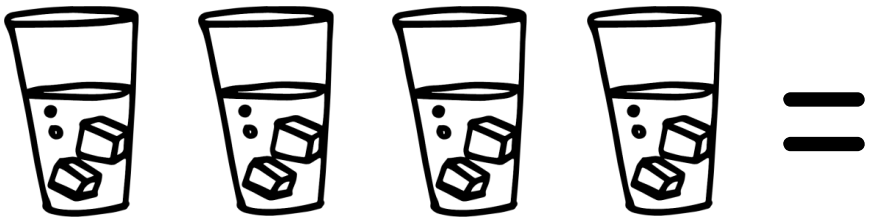

4 - 2

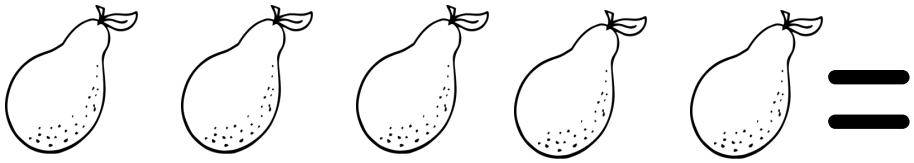

5 - 3

Review.

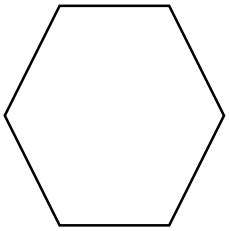

How many sides does a hexagon have?

Subtraction

Name: _____ Date:_____

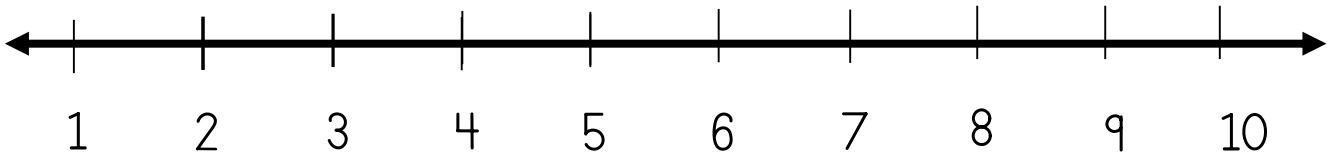

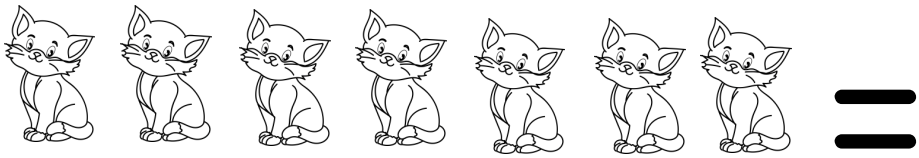

Use the number line to finish the page.

7 - 3 =

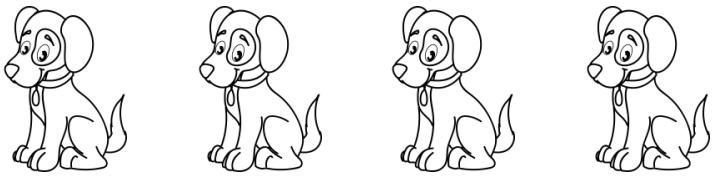

4 - 3 =

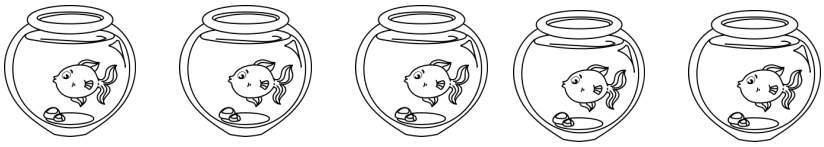

5 - 2 =

Subtraction

Name: _____ Date:_____

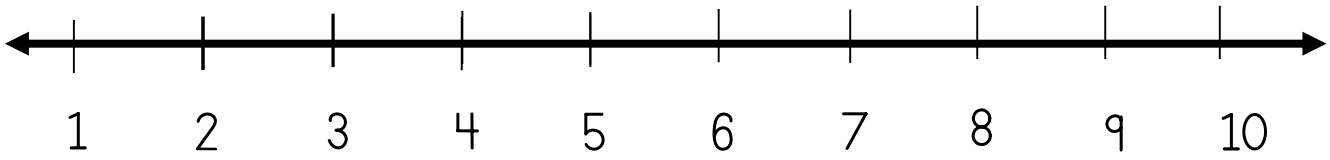

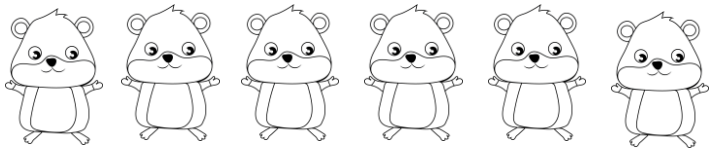

Use the number line to finish the page.

=

6 - 2

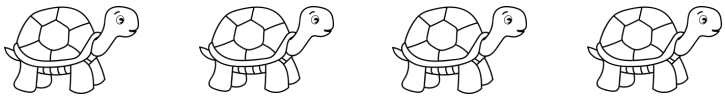

=

4 - 1

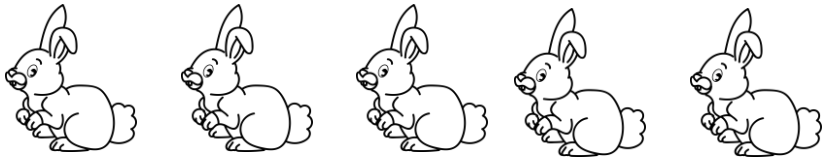

=

5 - 4

miniaturemasterminds.com

Subtraction

Name: _____ Date:_____

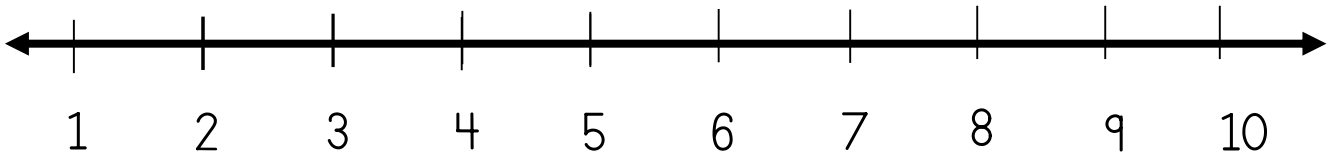

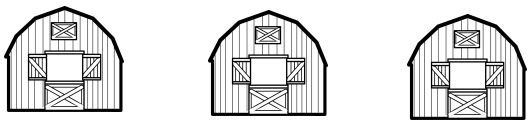

Use the number line to finish the page.

4 - 3 =

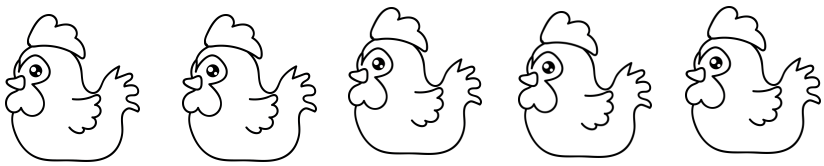

5 - 2 =

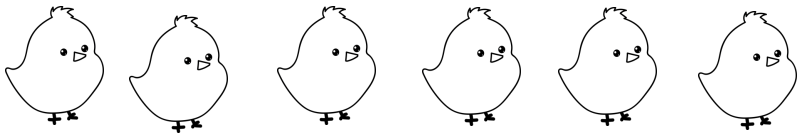

6 - 4 =

Subtraction

Name: _____ Date:_____

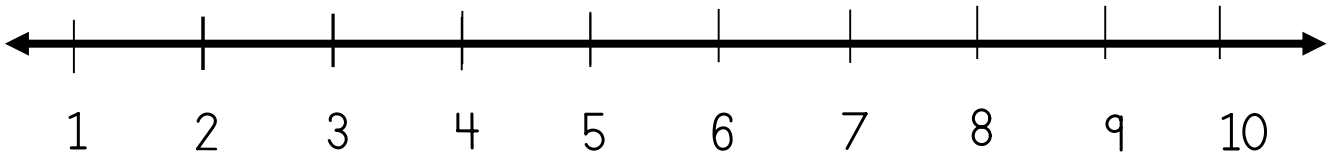

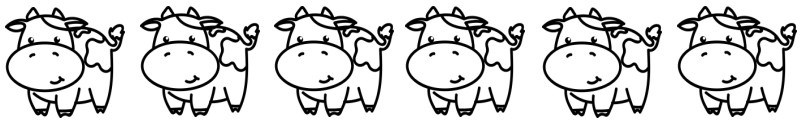

Use the number line to finish the page.

=

6 - 4

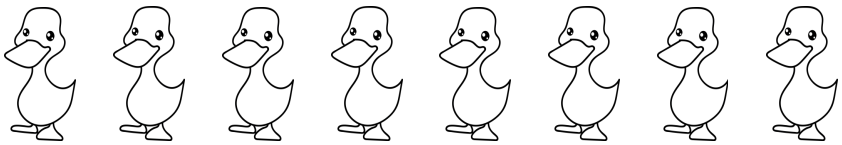

=

8 - 5

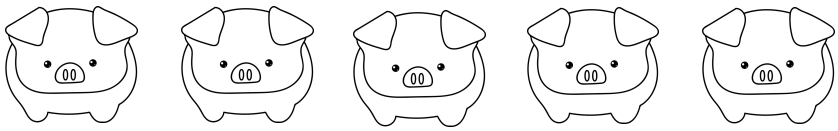

=

5 - 3

Subtraction

Name: _____ Date:_____

Draw your own images to find the differences.

6 - 2 =

8 - 4 =

7 - 5 =

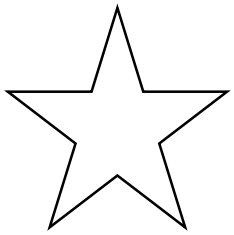

Review.

star

miniaturemasterminds.com

Subtraction

Name: _____ Date:_____

Draw your own images to find the differences.

9 - 5 =

5 - 4 =

3 - 1 =

Review.

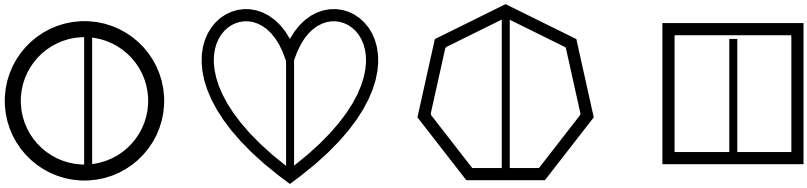

Color ½ of
each shape..

Subtraction

Name: _____ Date:_____

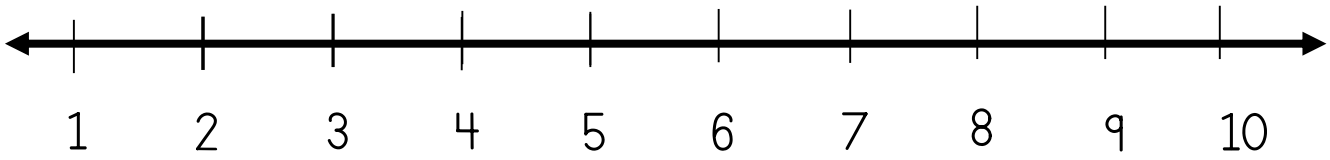

Use the number line to finish the page.

Place your finger on the first number and count backwards the amount of the second number to find your answer.

5 - 3 = 8 - 6 =

7 - 2 = 9 - 7 =

9 - 3 = 5 - 2 =

Review.

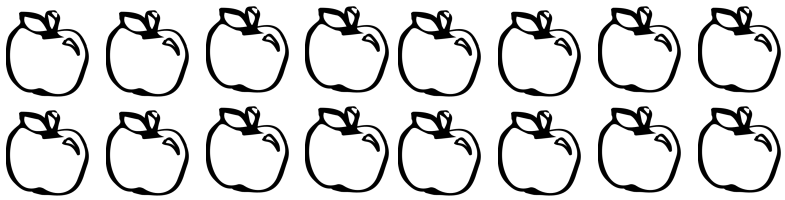

How many?

miniaturemasterminds.com

Subtraction

Name: _____ Date:_____

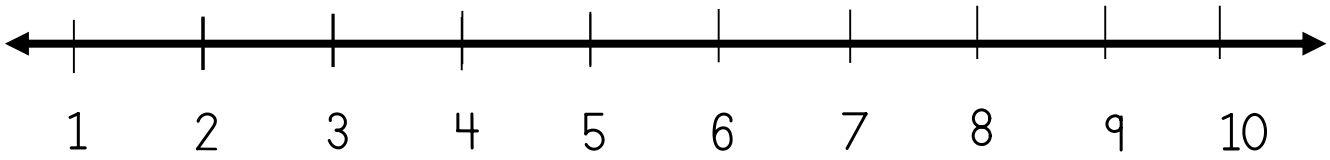

Use the number line to finish the page.

Place your finger on the first number and count backwards the amount of the second number to find your answer.

10 - 3 = 6 - 1 =

3 - 2 = 5 - 3 =

7 - 2 = 9 - 2 =

Review.

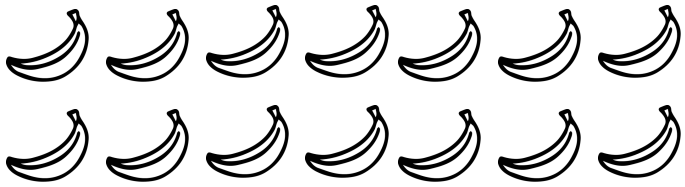

How many?

miniaturemasterminds.com

Subtraction

Name: _____ Date:_____

Use the number line to finish the page.

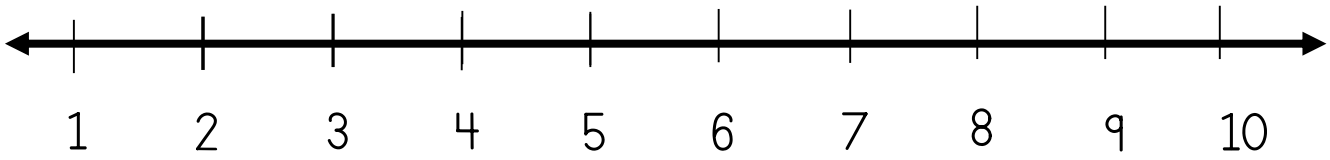

Place your finger on the first number and count backwards the amount of the second number to find your answer.

8 - 2 = 4 - 1 =

6 - 3 = 5 - 4 =

5 - 2 = 3 - 1 =

Review.

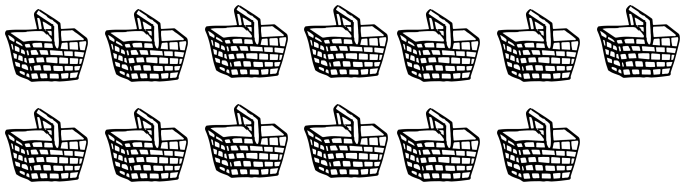

How many?

miniaturemasterminds.com

Subtraction

Name: _____ Date: _____

Use the number line to finish the page.

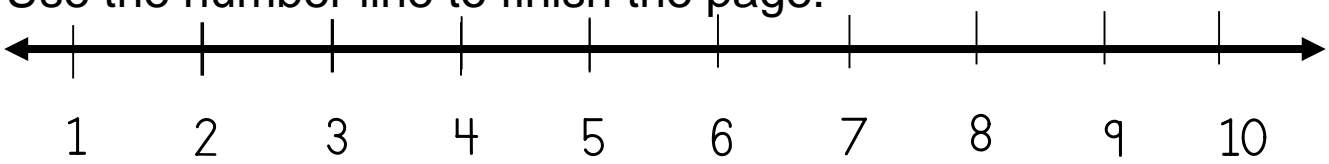

5	3	7	9
-3	-2	-4	-3
_____	_____	_____	_____

5	9	3	6
-2	-7	-1	-2
_____	_____	_____	_____

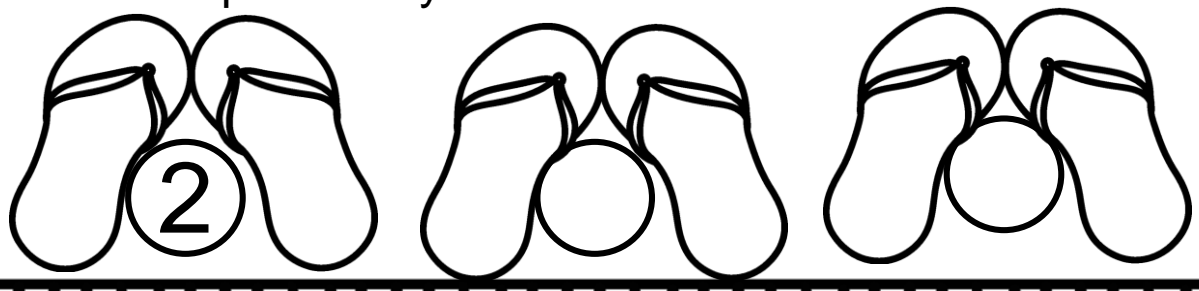

Review. Skip count by 2.

miniaturemasterminds.com

Word Problems

Name: _____ Date:_____

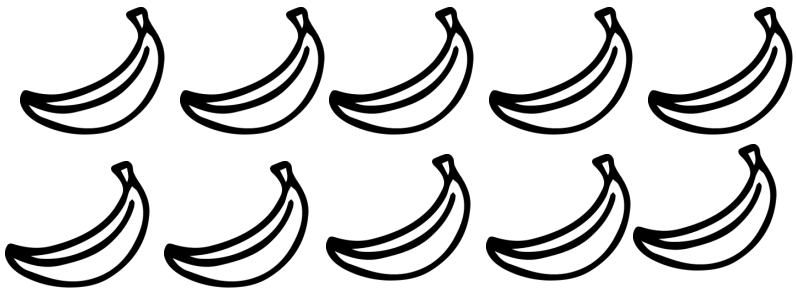

Kayla had 10 bananas. She gave 5 to Michael. How many does she have left?

10

bananas

She gave 5 away. Mark off 5 bananas. Count how many is left.

10 - 5 =

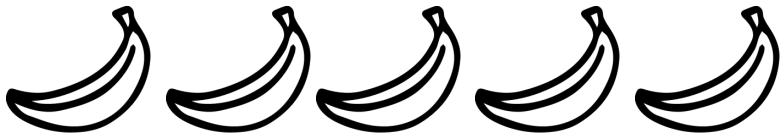

Michael had 5 bananas. He gave 2 to Beverly. How many did he have left?

5

bananas

5 - 2 =

miniaturemasterminds.com

Review Subtraction

Name: _____ Date:_____

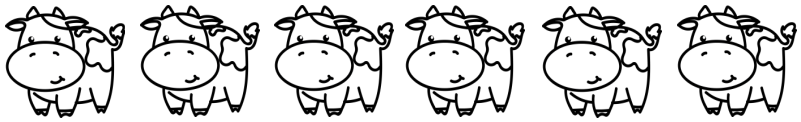

Find the differences.

6 - 3 =

10 - 3 _____	5 - 1 _____	8 - 7 _____	6 - 4 _____
7 - 4 _____	5 - 4 _____	3 - 2 _____	4 - 2 _____

miniaturemasterminds.com

Symmetry

Name: _____ Date:_____

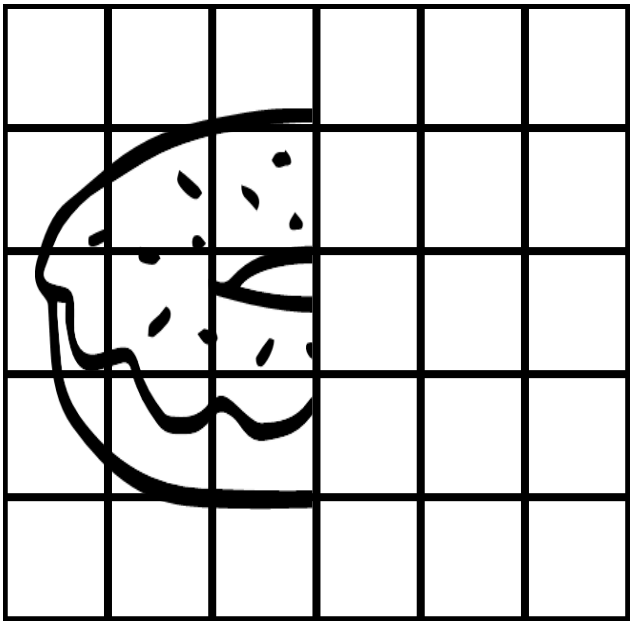

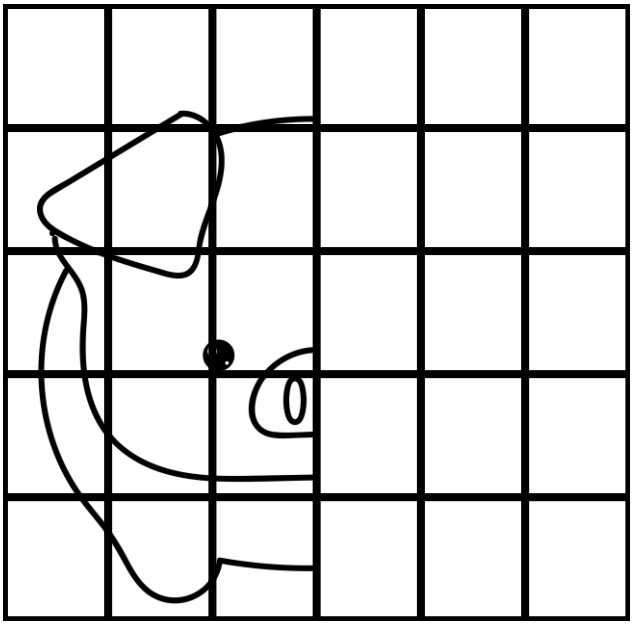

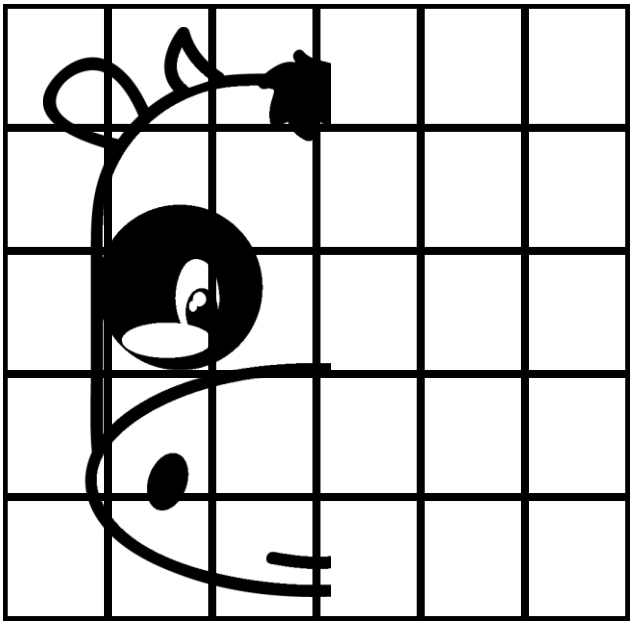

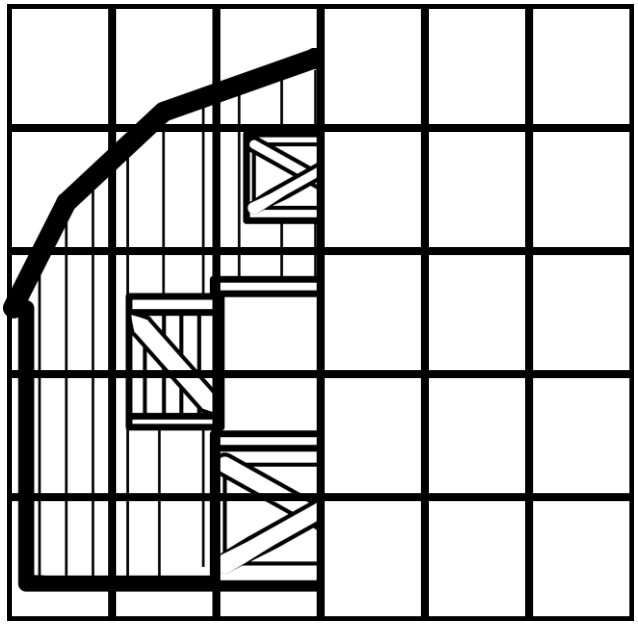

Finish the pictures.

miniaturemasterminds.com

Money - Pennies

Name: _____ Date:_____

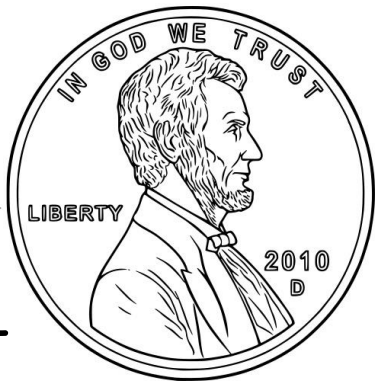

Color the Penny.

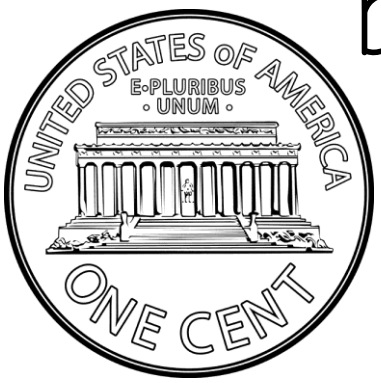

front

back

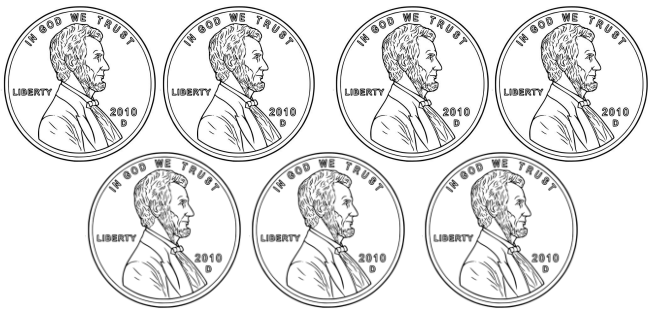

Penny equals
1 cent or 1¢

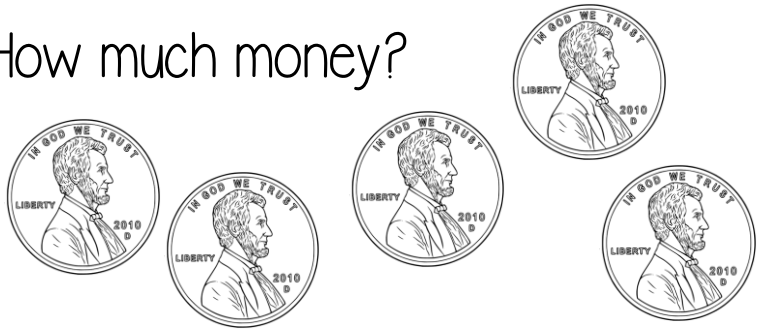

How many pennies? _____

How much money?

_____

Money - Nickels

Name: _____ Date:_____

Color the Nickel.

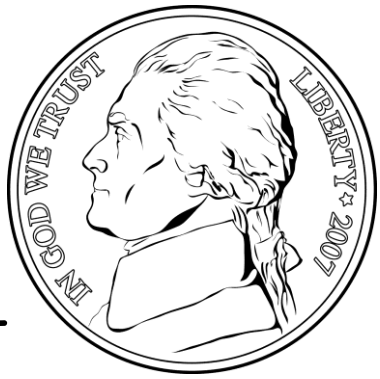

front

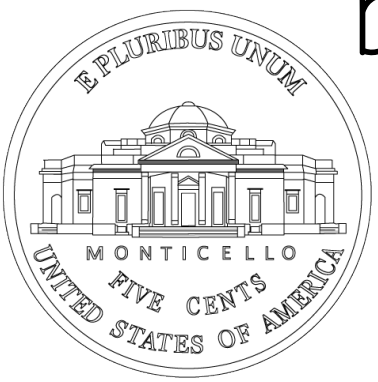

back

Nickel equals
5 cent or 5¢

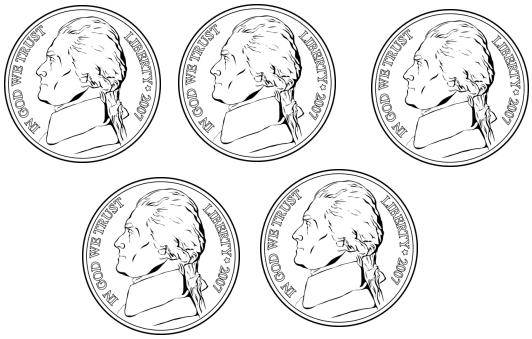

How many nickels? _____

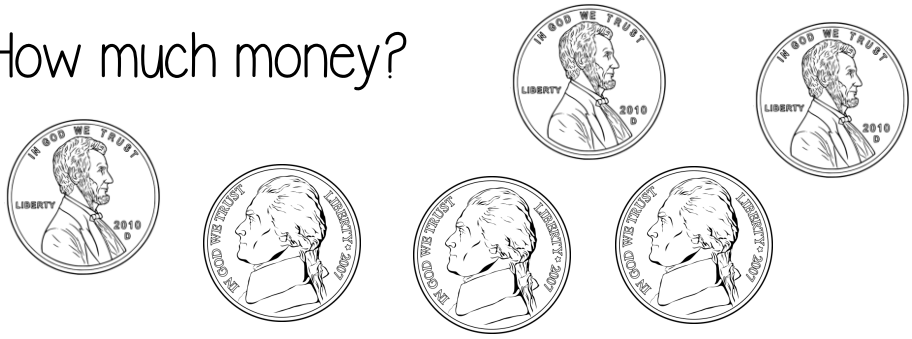

How much money?

_____

Money - Dimes

Name: _____ Date: _____

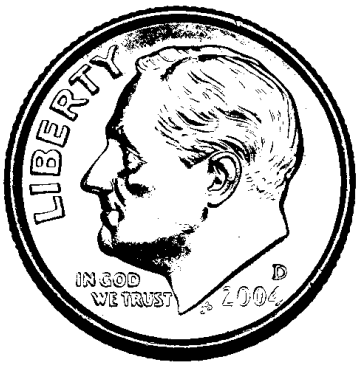

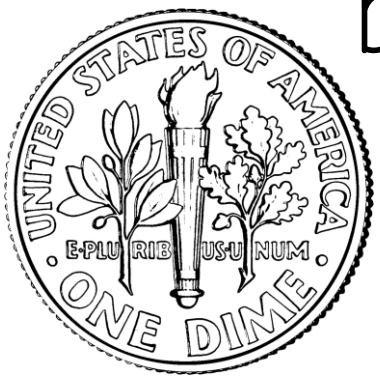

Color the Dime.

front

back

Dime equals
10 cent or 10¢

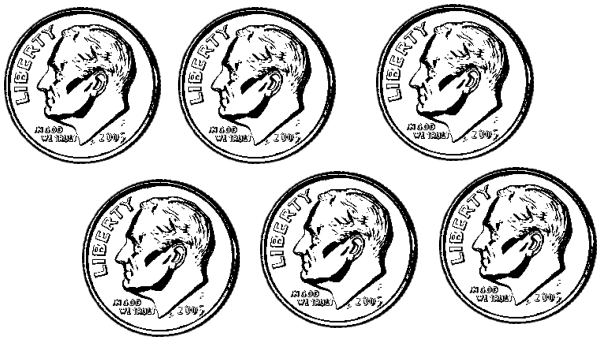

How many dimes? _____

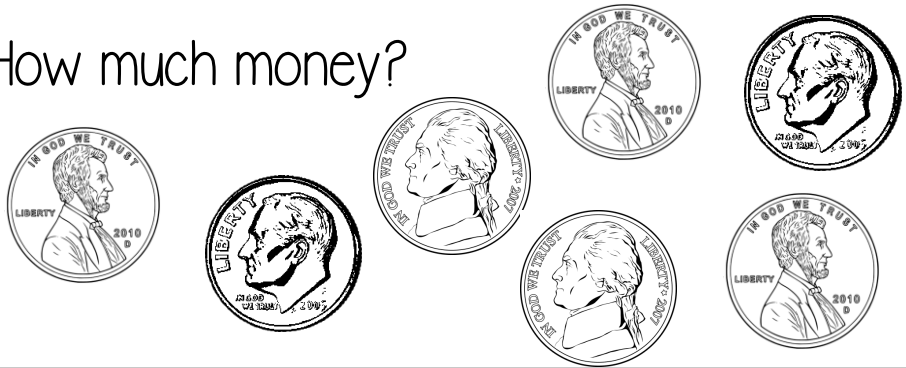

How much money?

_____

Money - Quarters

Name: _____ Date: _____

Color the Quarter.

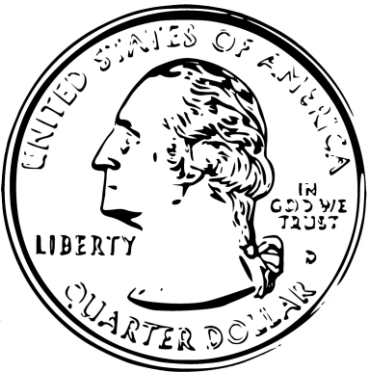

front

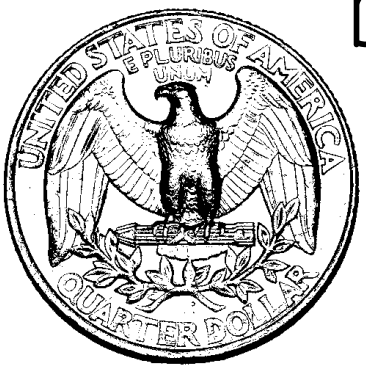

back

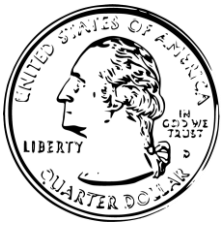

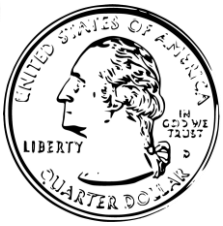

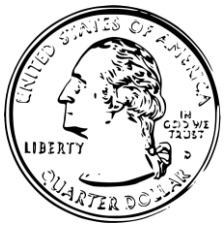

Quarter equals 25 cent or 25¢

How many quarters? _____

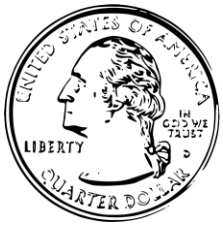

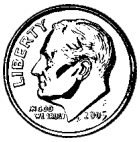

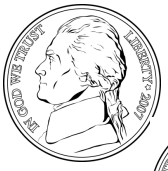

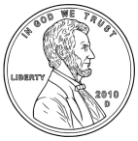

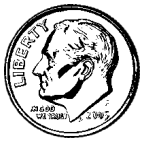

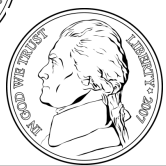

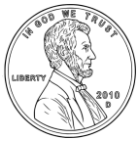

How much money?

_____

Money - Dollars

Name: _____ Date:_____

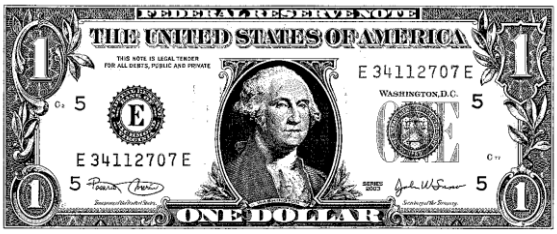

Color the Dollar.

front

back

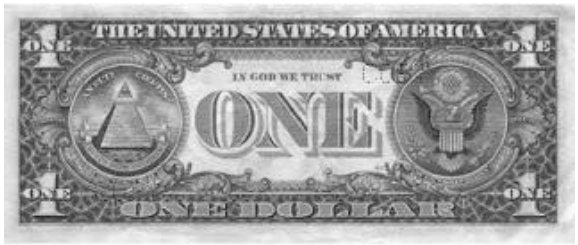

1 Dollar equals
100 pennies

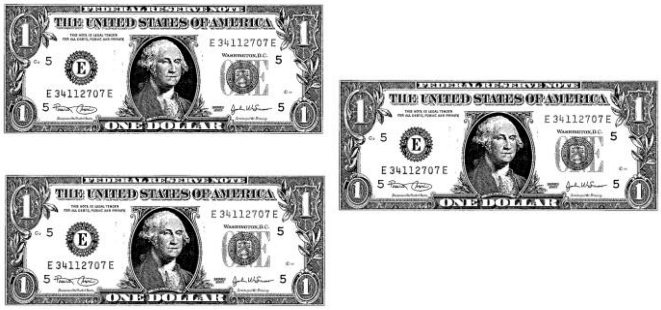

How many dollars? _____

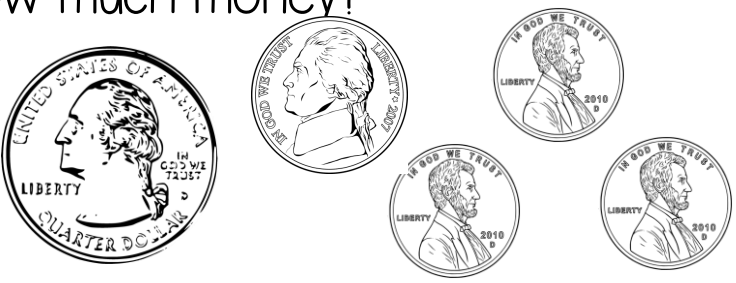

How much money?

_____

Money - Counting Pennies

Name: _____ Date:_____

Count how many pennies.

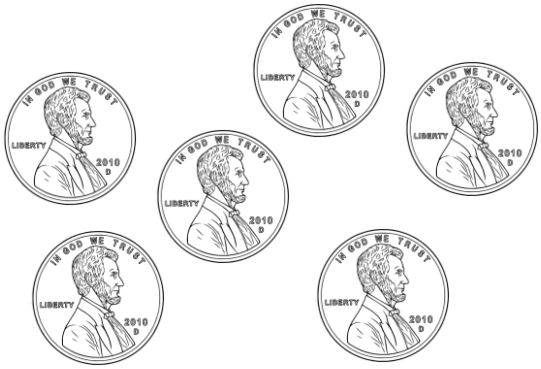

5 6 7

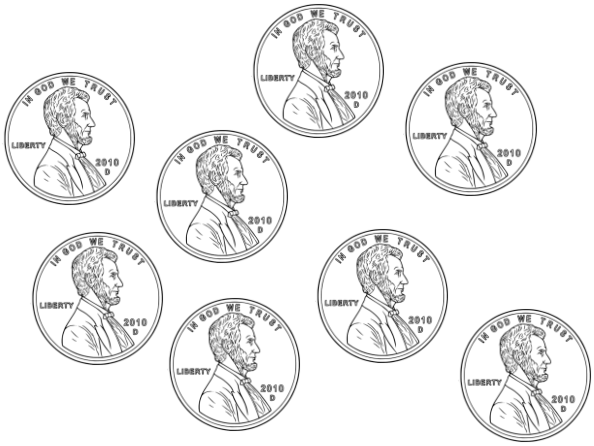

7 8 9

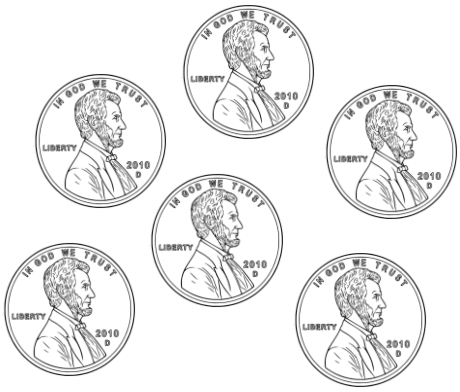

4 6 5

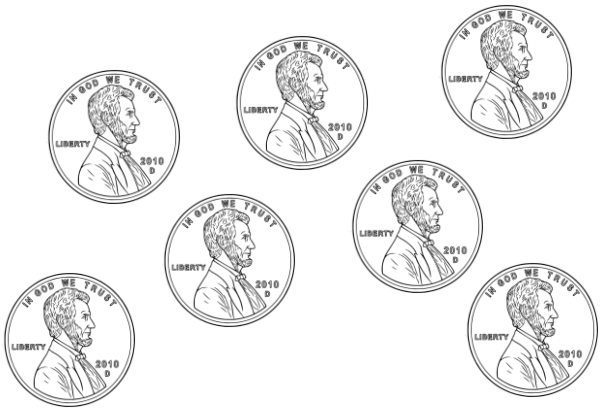

7 5 6

miniaturemasterminds.com

Money - Counting Coins

Name: _____ Date:_____

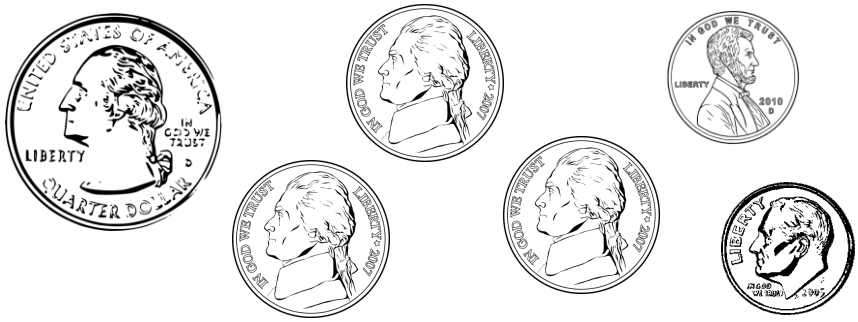

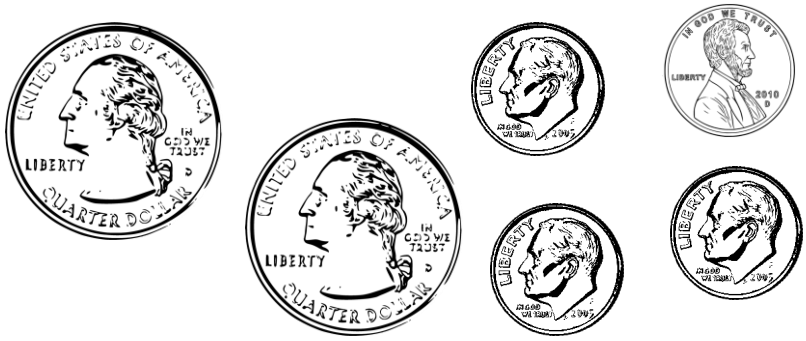

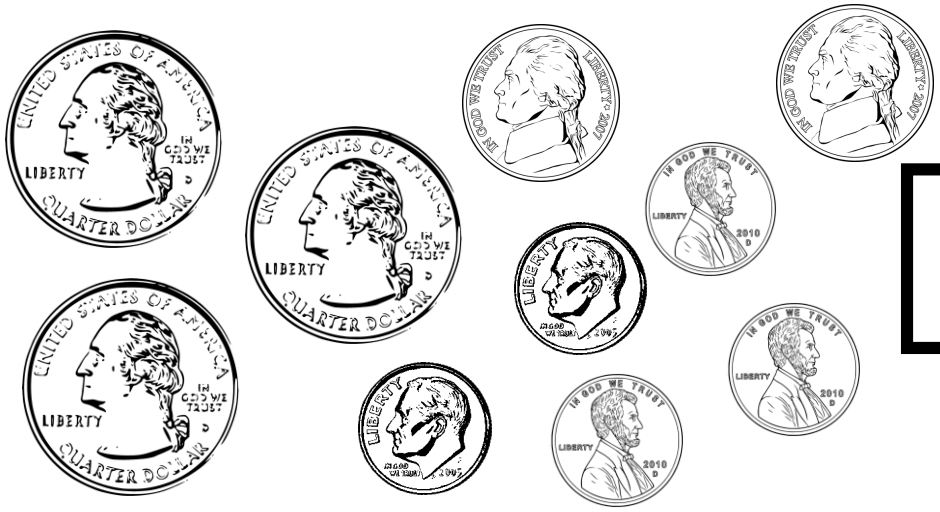

How much money on each row?

miniaturemasterminds.com

Money - Coin Exchange

Name: _____ Date:_____

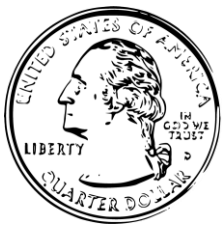

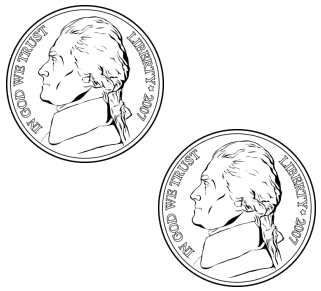

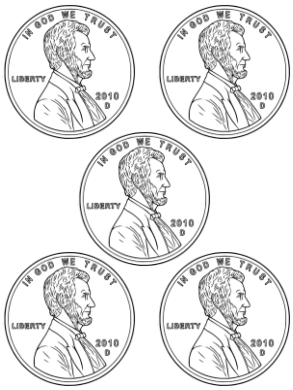

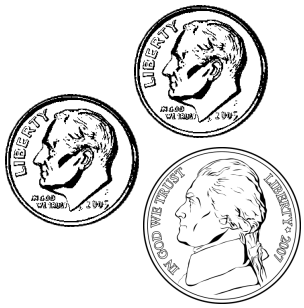

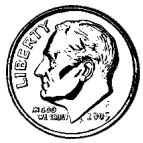

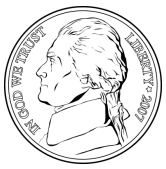

Draw a line to the group of coins that equals the same amount.

Money - Up to $1.00

Name: _____ Date: _____

Each child wants to get a snack. Do they have enough?

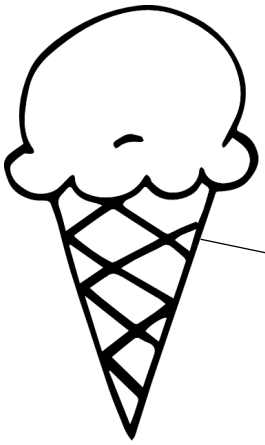

.50

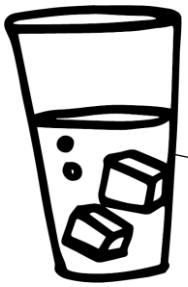

.75

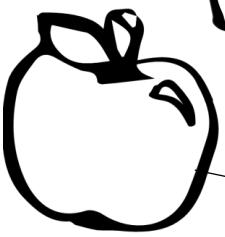

.25

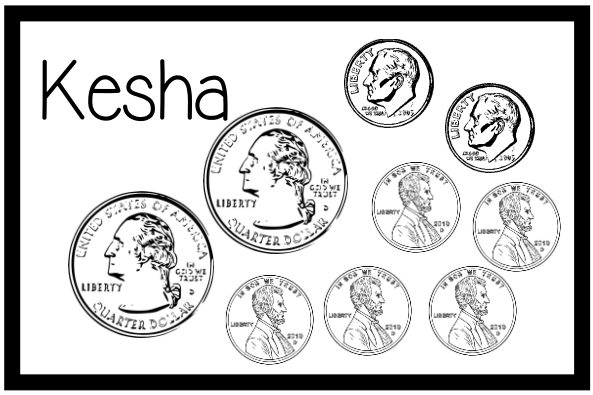

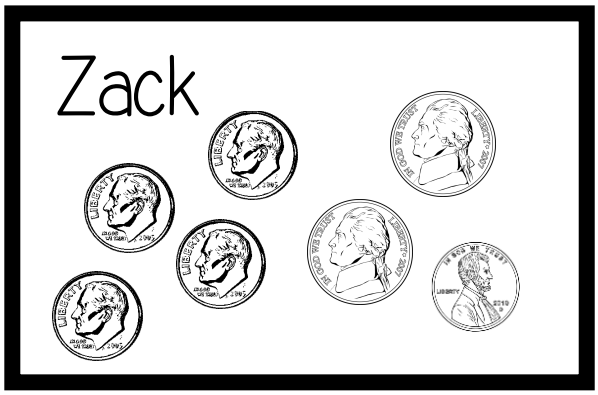

Does Kesha have enough to buy an apple and drink? _____

Does Zack have enough for an ice cream? _____

miniaturemasterminds.com

Short or Tall?

Name: _____ Date:_____

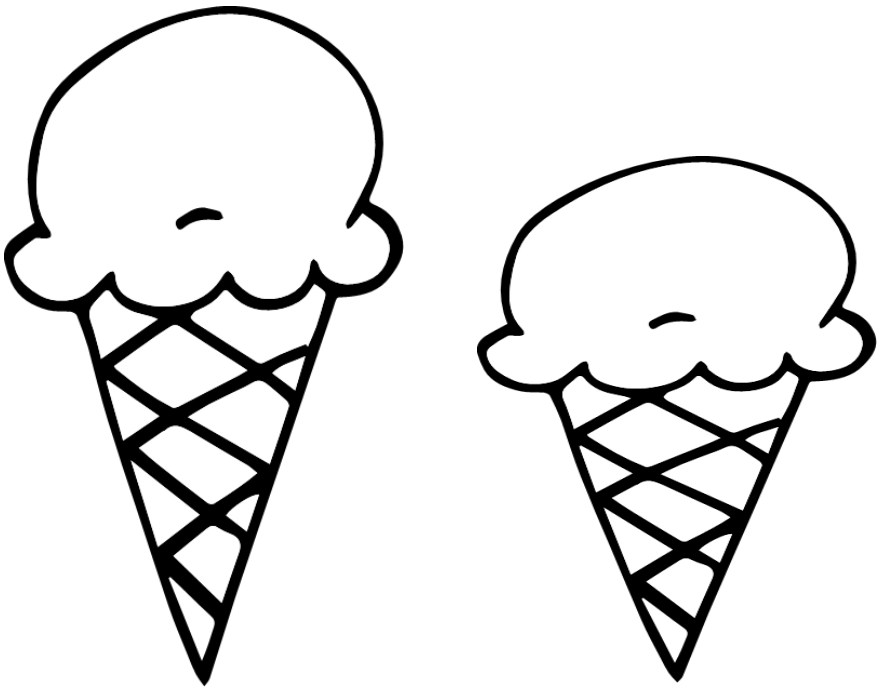

Color the ice cream that is taller.

Who is the tallest in your family? _____

Are you taller or shorter than the following things? Circle the word if you are taller.

door table cup chair

Short or Long?

Name: _____ Date:_____

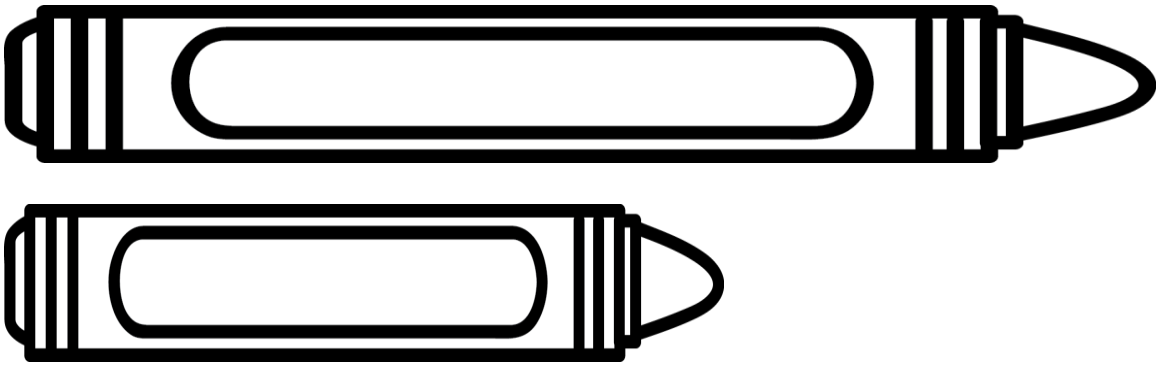

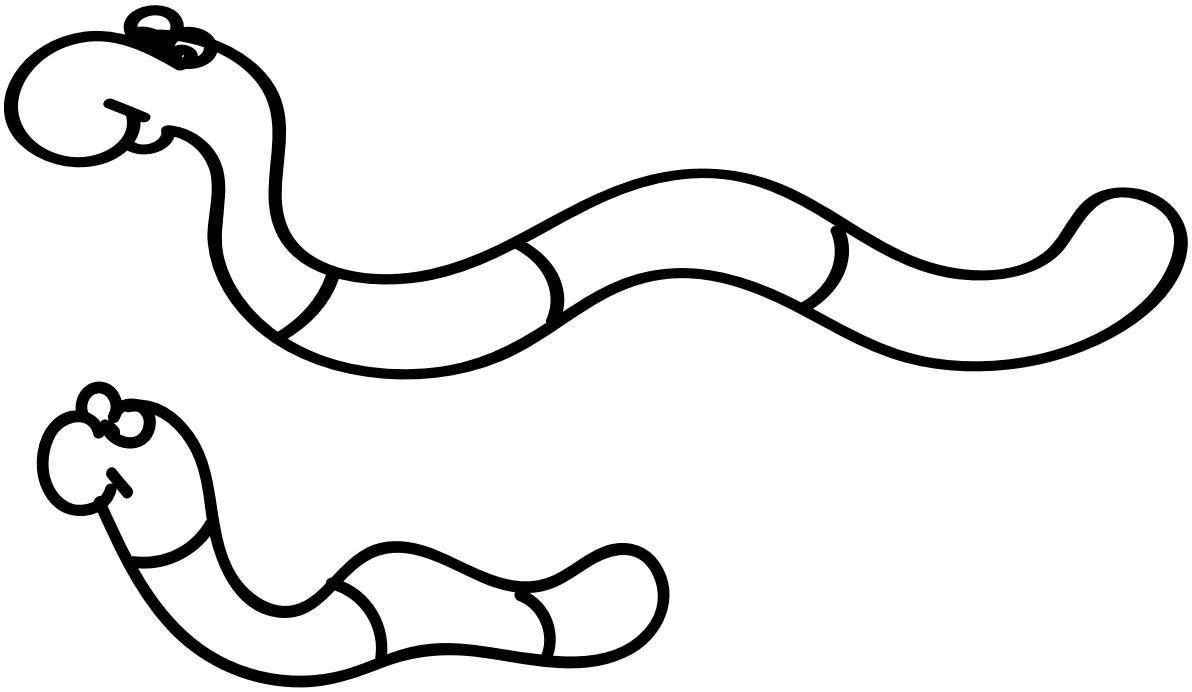

Color the longer one red.
Color the shorter one green.

miniaturemasterminds.com

Heavy or Light?

Name: _____ Date:_____

Which one is heavier? Color the one that is heaviest.

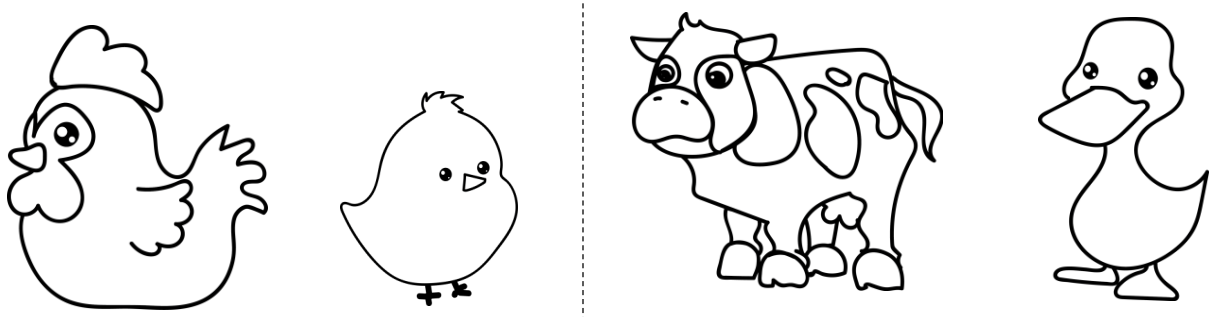

Which one is lighter? Color the one that is lightest.

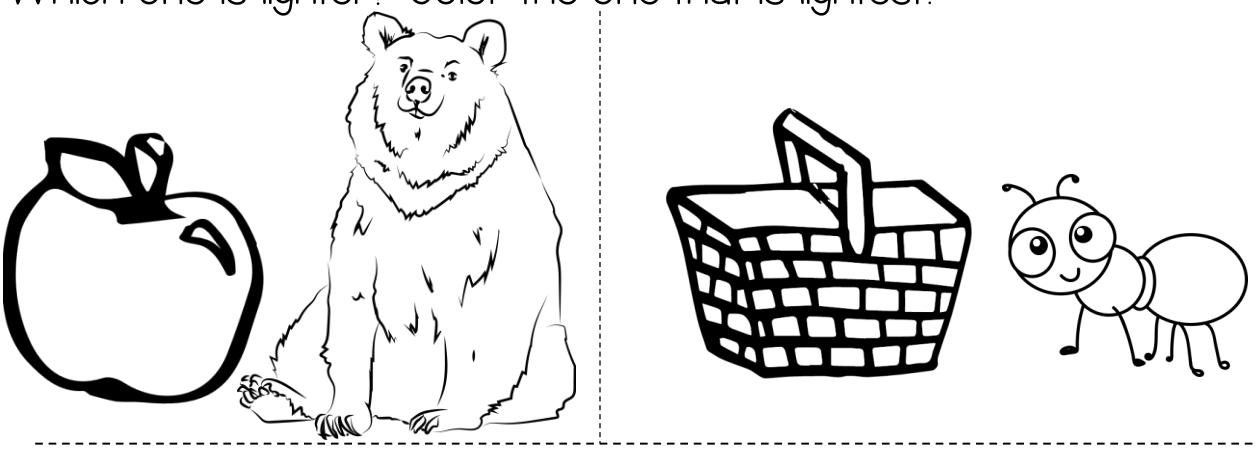

Review. Count and fill in the correct bubble.

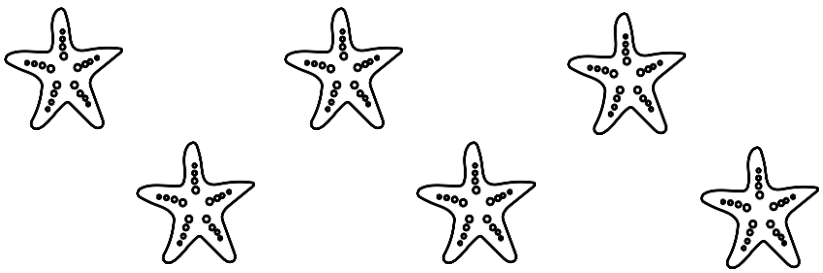

5

6

Time by the Hour

Name: _____ Date:_____

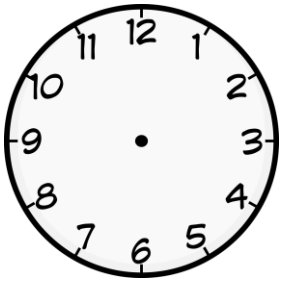

Draw the hands on the clock. Big hand toward the minute. Little hand toward the hour.

3:00

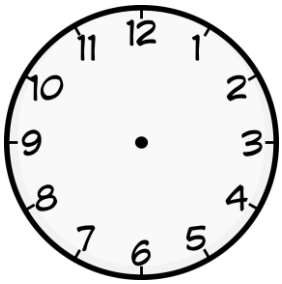

4:00

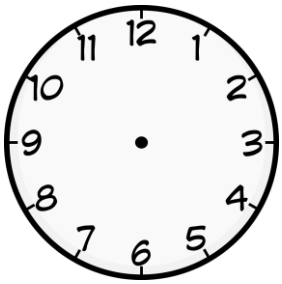

6:00

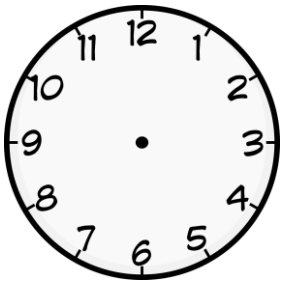

5:00

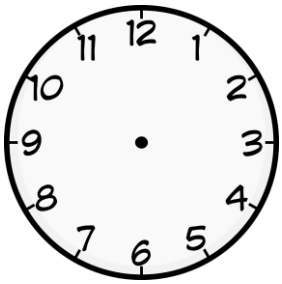

7:00

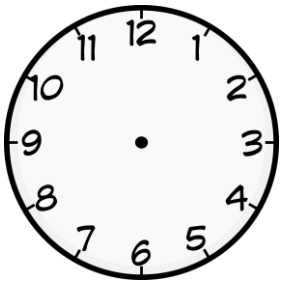

2:00

miniaturemasterminds.com

Time by the Half Hour

Name: _____ Date:_____

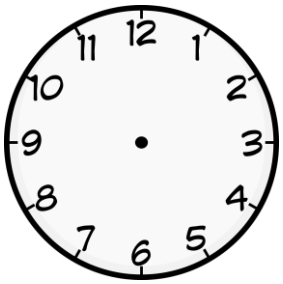

Draw the hands on the clock. Big hand toward the minute. Little hand toward the hour.

1:30

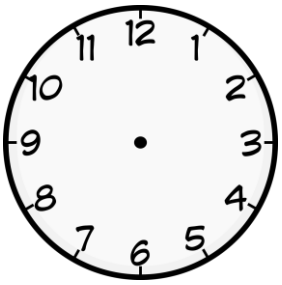

2:30

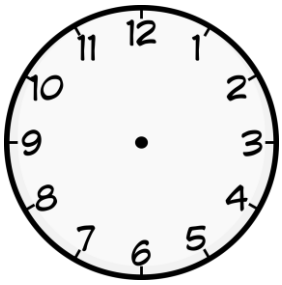

7:30

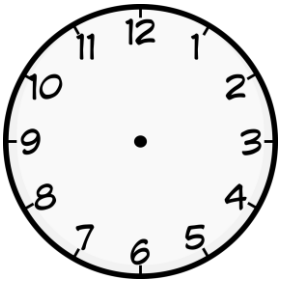

4:30

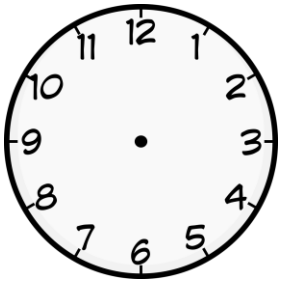

6:30

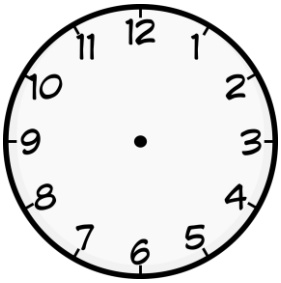

11:30

miniaturemasterminds.com

Days of the Week

Name: _____ Date: _____

Trace the days of the week.

Sunday Tuesday

Thursday Monday

Saturday Wednesday

Friday

Write the days of the week in order.

1 _____

2 _____

3 _____

4 _____

5 _____

6 _____

7 _____

miniaturemasterminds.com

Months of the Year

Name: _____ Date:_____

Rewrite the months in the correct order.

May	1
June	2
September	3
January	4
August	5
February	6
November	7
October	8
March	9
July	10
December	11
April	12

miniaturemasterminds.com

Same or Different?

Name: _____ Date:_____

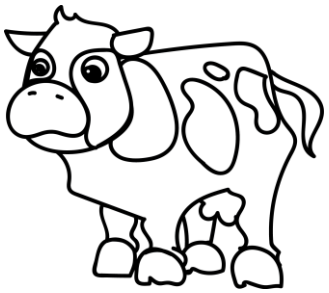

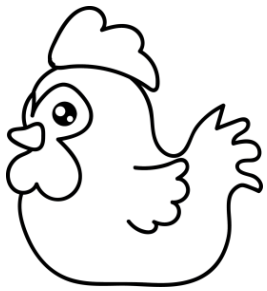

Is each item the same or different?

same

different

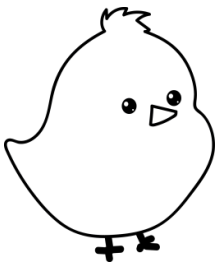
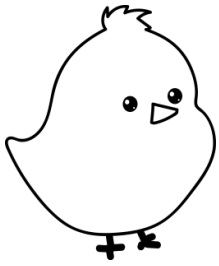

same

different

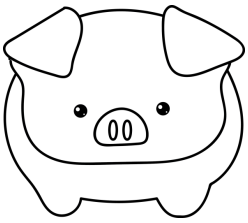
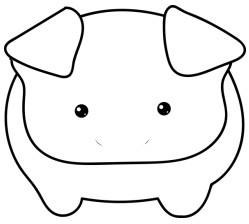

same

different

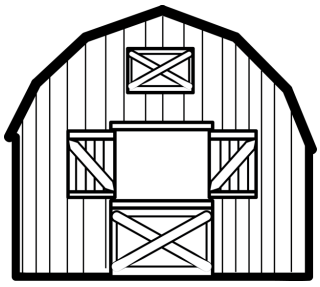
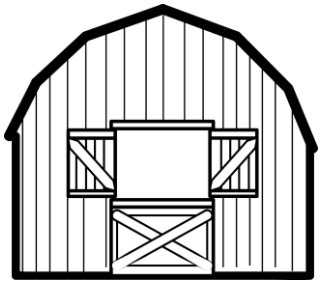

same

different

miniaturemasterminds.com

Which One Doesn't Belong?

Name: _____ Date:_____

Circle the one that doesn't belong in each row.

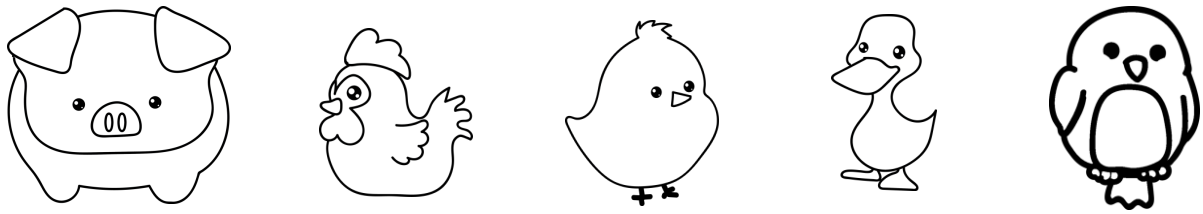

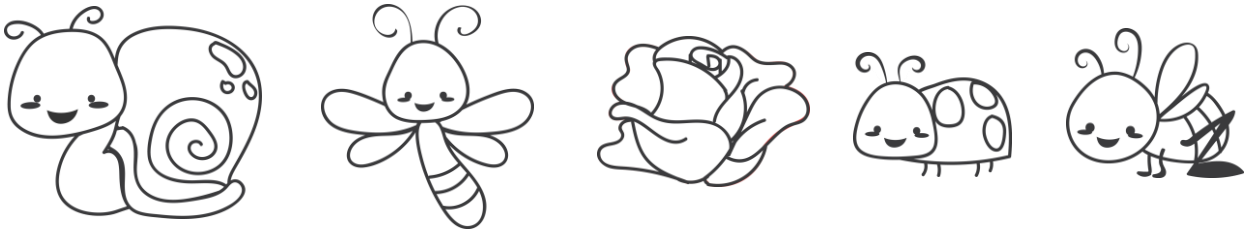

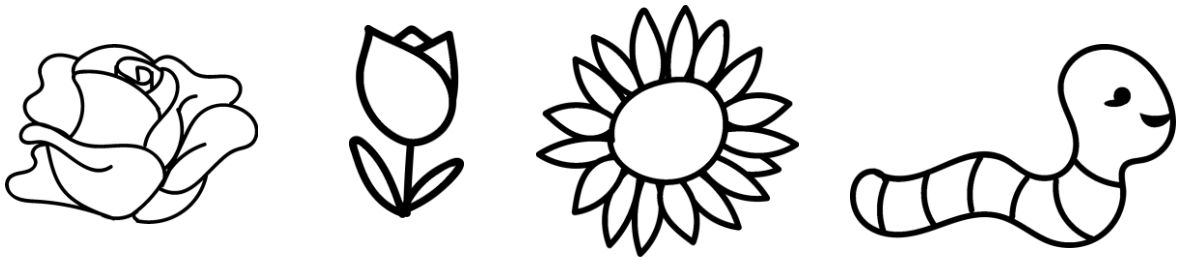

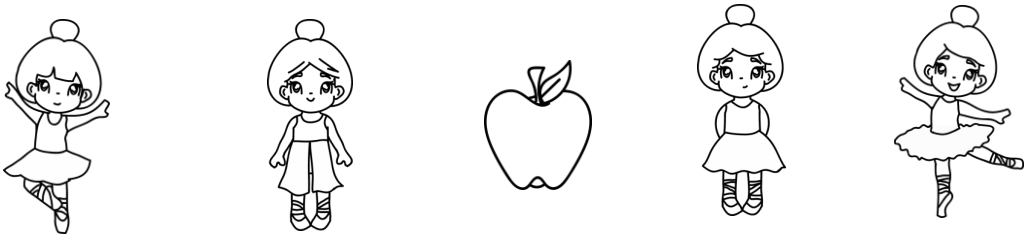

miniaturemasterminds.com

Find the Difference

Name: _____ Date:_____

Circle the one that is different in each line.

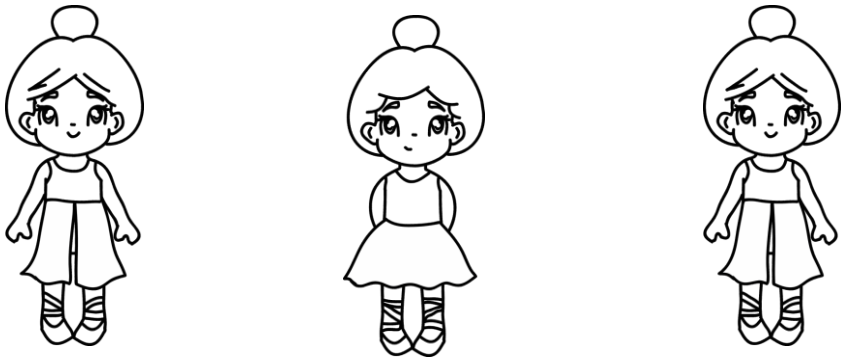

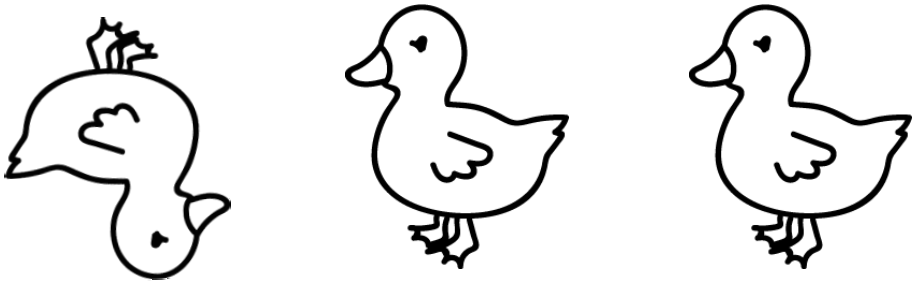

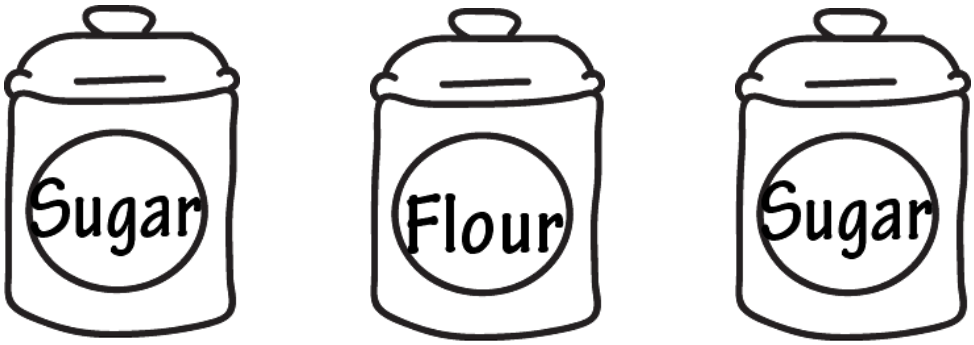

Number Order

Name: _____ Date: _____

Put the number is correct order.

7 8 9 10

_____ _____ _____ _____

_____ _____ _____ _____

10 9 7 8

_____ _____ _____ _____

_____ _____ _____ _____

3 5 2 4

_____ _____ _____ _____

_____ _____ _____ _____

Rewrite the number is numerical order.

5, 7, 10, 8, 9, 4

_____

_____

miniaturemasterminds.com

Math Review

Name: _____ Date:_____

1. Color the letter of the group that has 5.

a 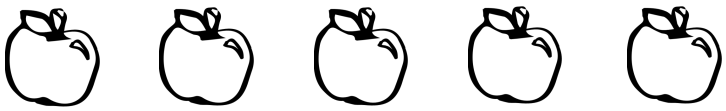

b 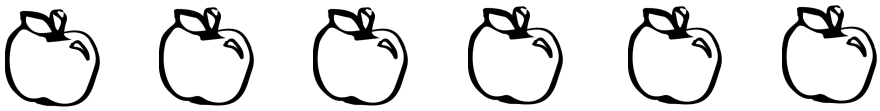

c 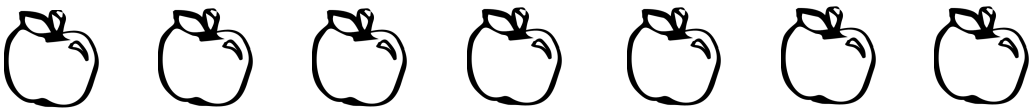

2. Color the letter of the group that has 6.

a 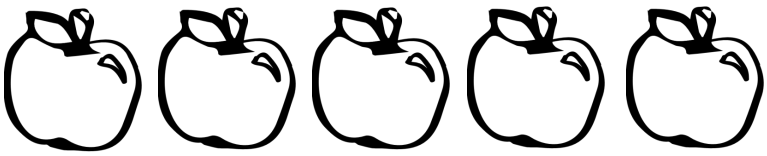

b 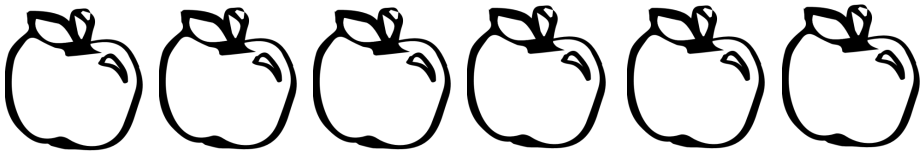

c 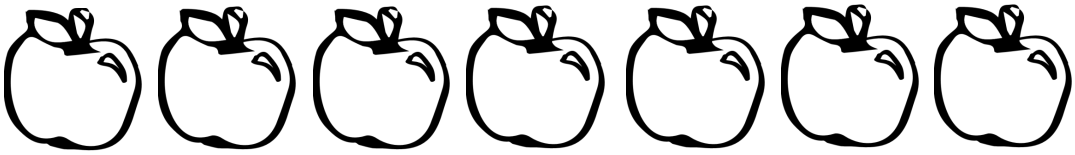

miniaturemasterminds.com

Math Review

Name: _____ Date:_____

1. Which one shows ½?

a

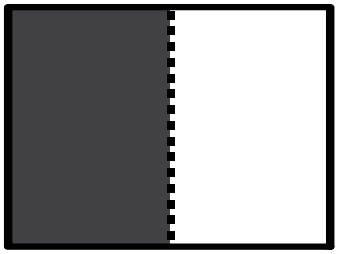

b

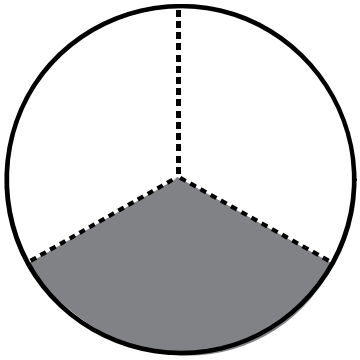

2. Which one shows 1/3?

a

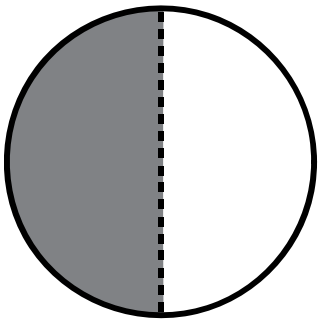

b

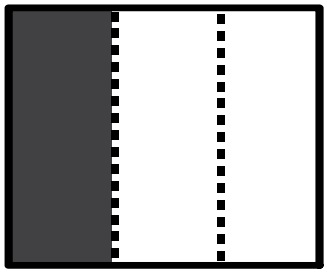

miniaturemasterminds.com

Math Review

Name: _____ Date: _____

Count and color the correct number of apples.

2

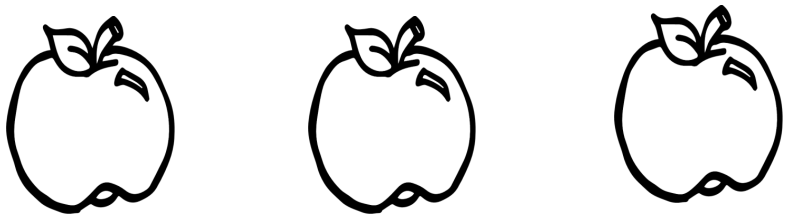

3

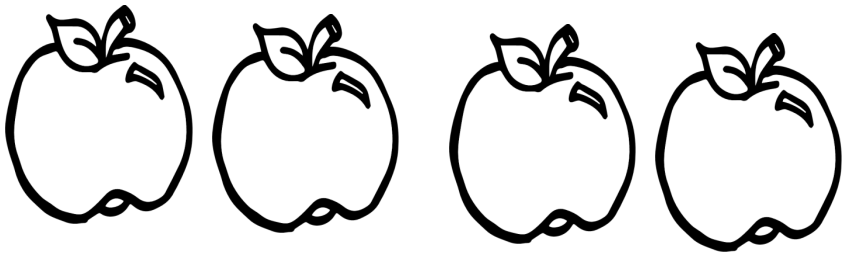

4

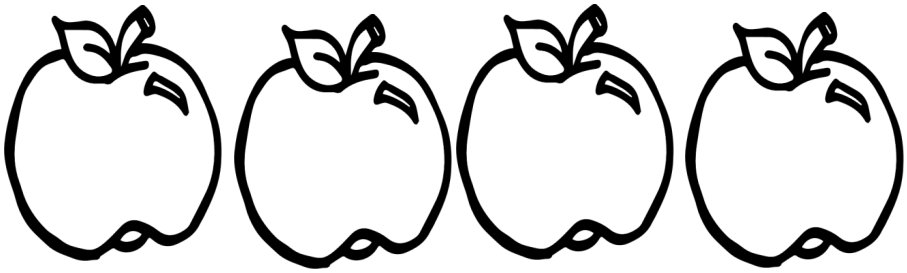

5

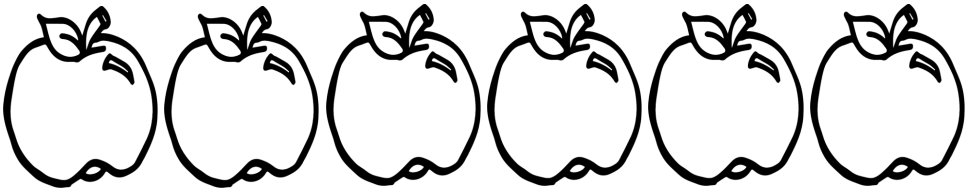

1

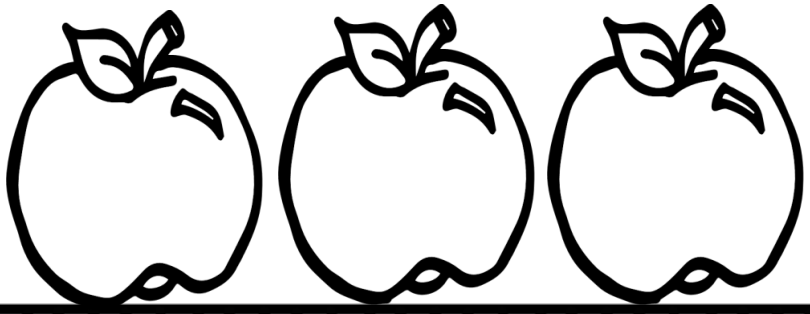

miniaturemasterminds.com

Math Review

Name: _____ Date: _____

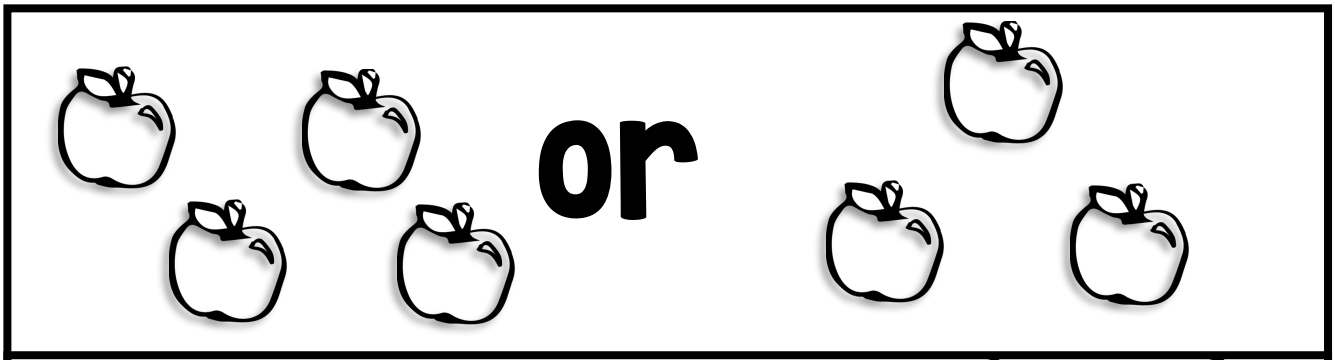

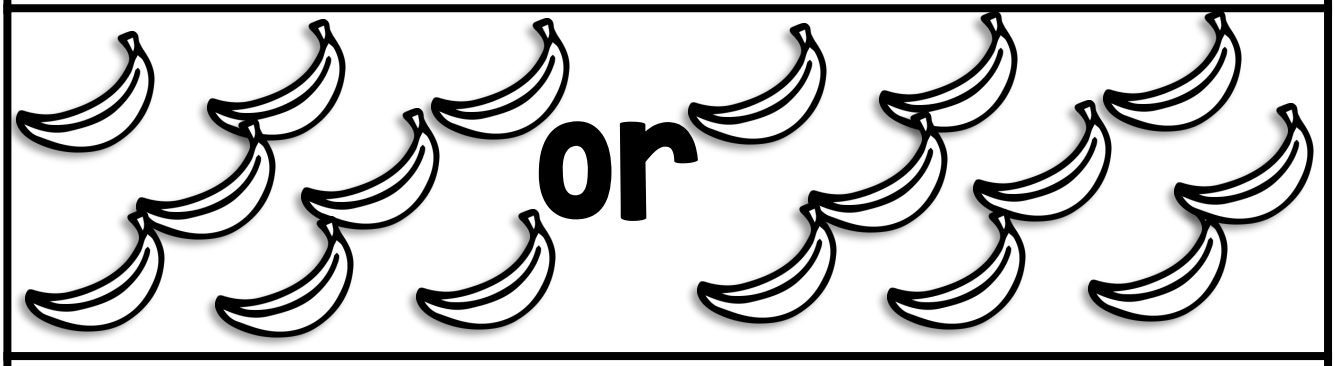

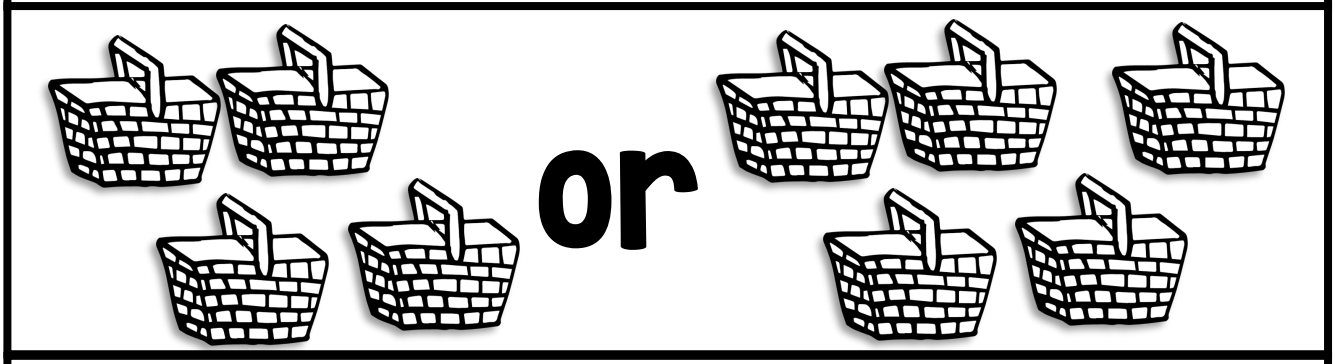

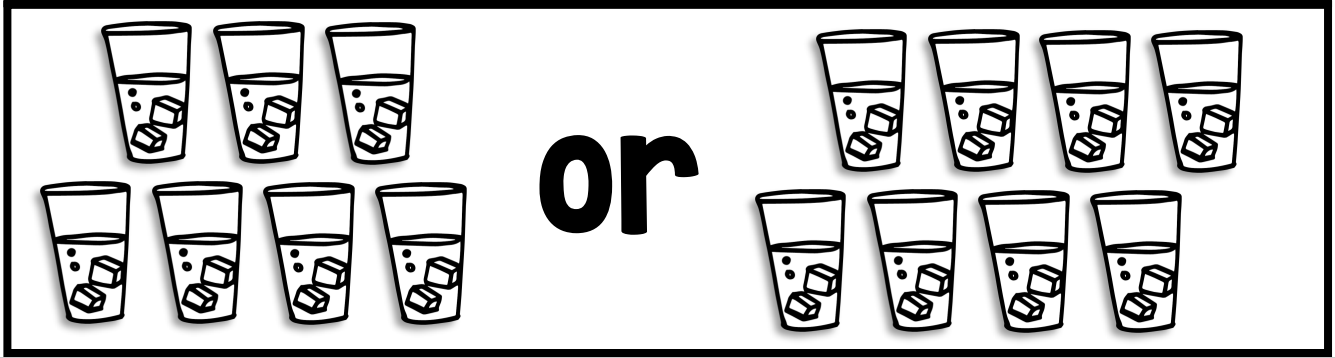

Circle the group with more. Put a box around the group with less.

miniaturemasterminds.com

Math Review

Name: _____ Date: _____

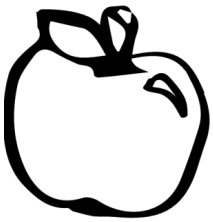

one

1 1 1 1 1 1 1

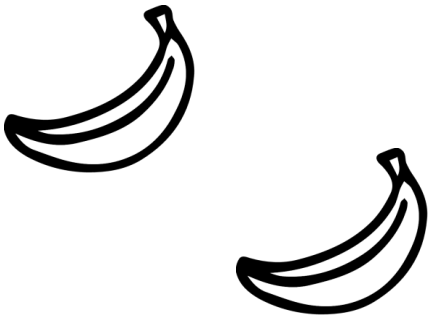

two

2 2 2 2 2 2

miniaturemasterminds.com

Math Review

Name: _____ Date: _____

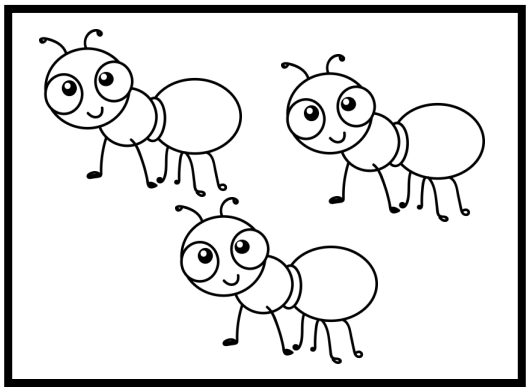

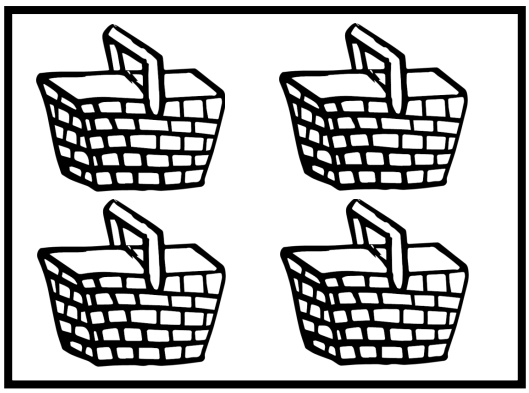

three

3 3 3 3 3 3

four

4 4 4 4 4

miniaturemasterminds.com

Math Review

Name: _____ Date: _____

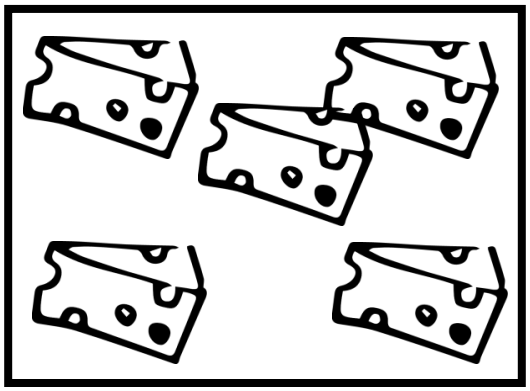

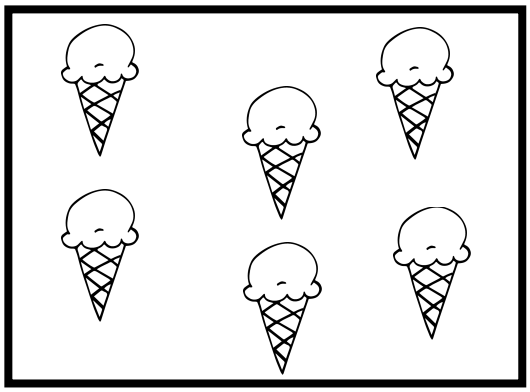

five

5 5 5 5 5 5

six

6 6 6 6 6

miniaturemasterminds.com

Math Review

Name: _____ Date: _____

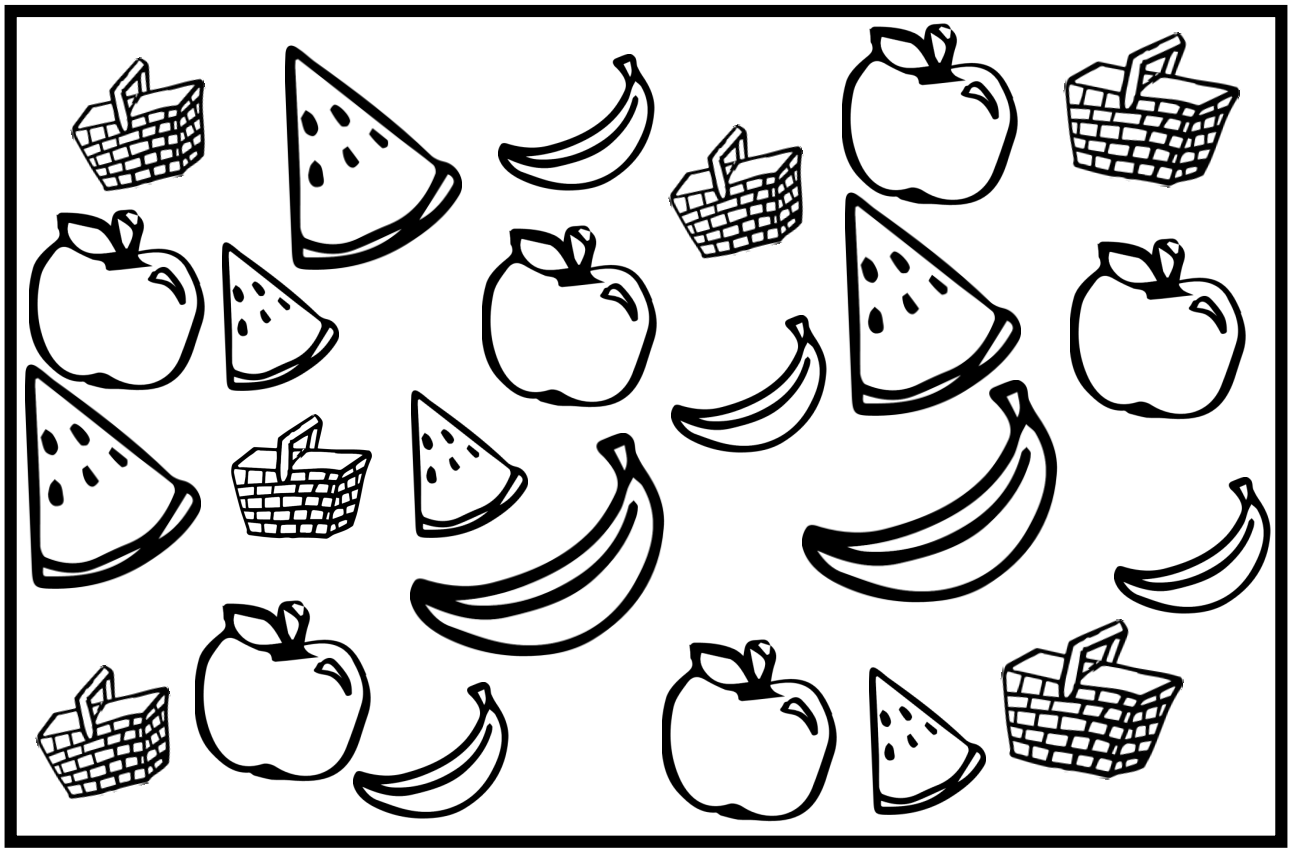

Color a box on the matching row for each object in the box.

	1	2	3	4	5	6	7	8	9	10

miniaturemasterminds.com

Math Review

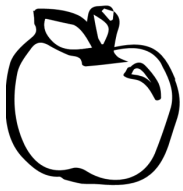

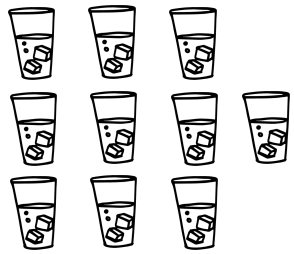

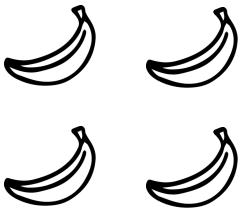

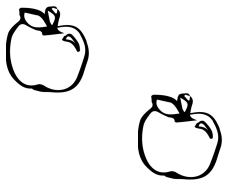

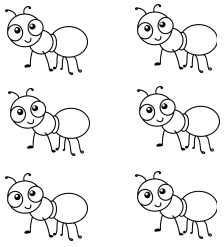

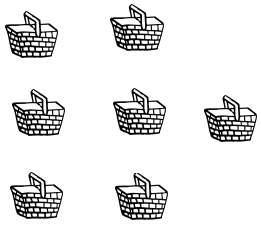

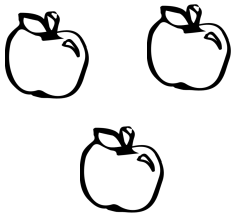

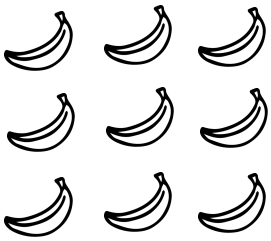

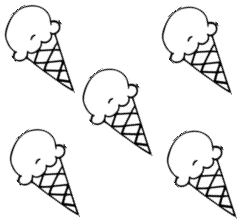

Name: _____ Date: _____

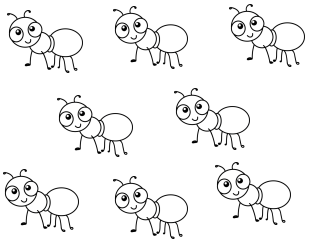

miniaturemasterminds.com

Math Review

Name: _____ Date: _____

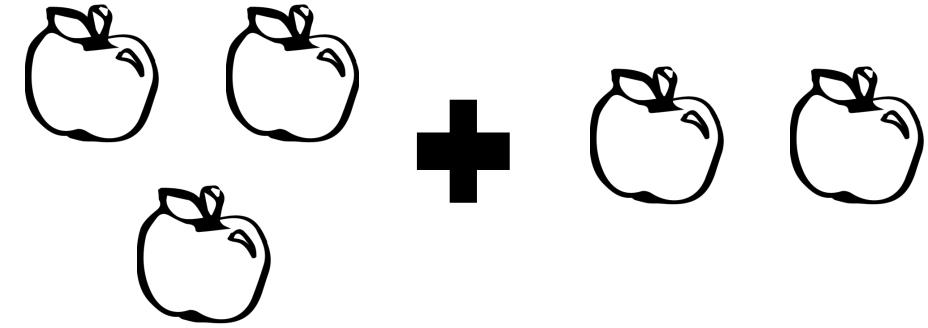	6 5
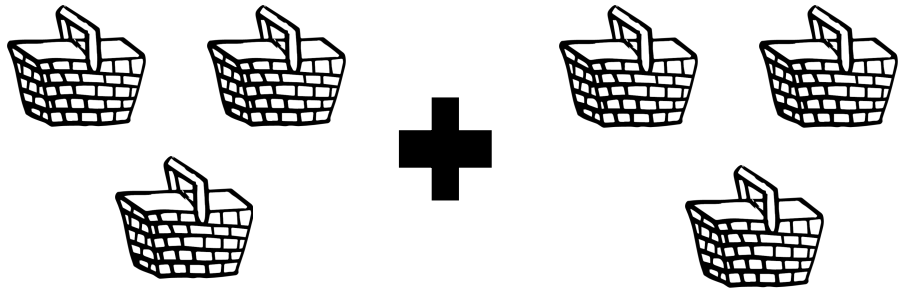	6 7
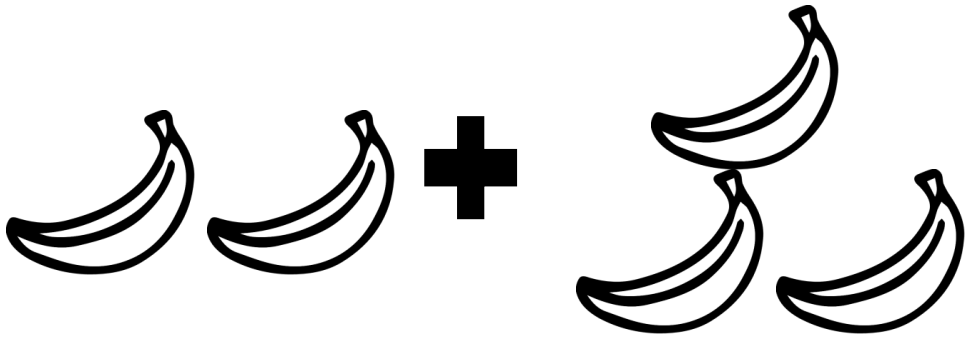	6 5
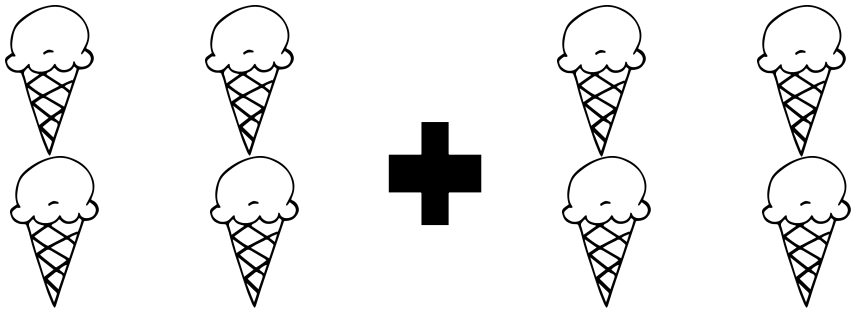	4 8

miniaturemasterminds.com

Math Review

Name: _____ Date: _____

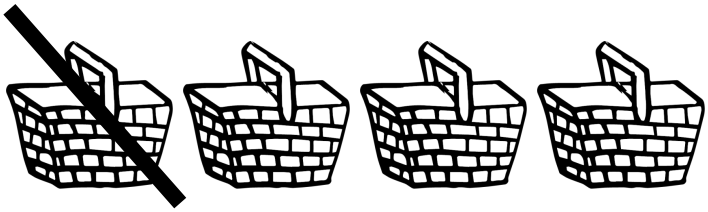	4 – 1=
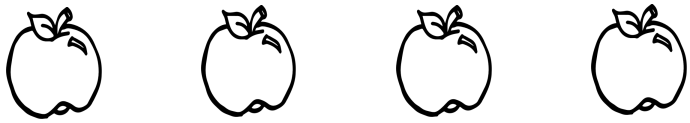	4 – 2=
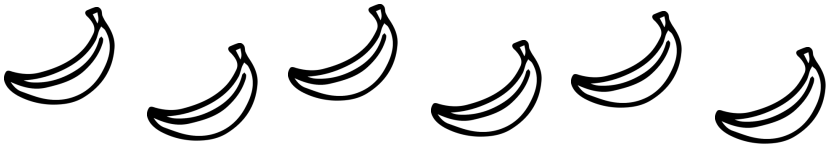	6 – 4=
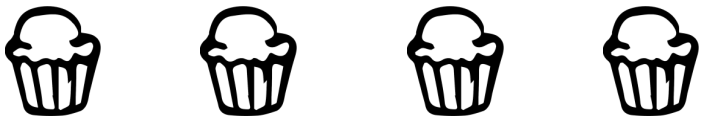	4 – 4=
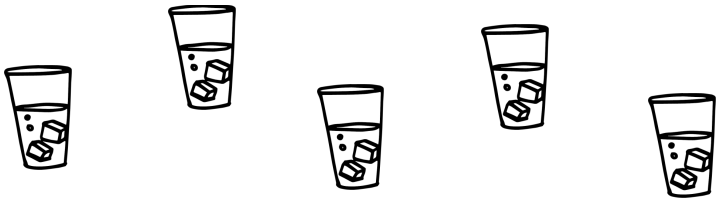	5 – 2=
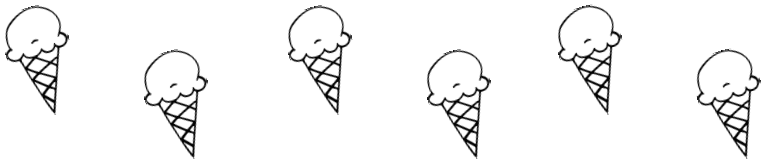	6 – 3=

miniaturemasterminds.com

Math Review

Name: _____ Date: _____

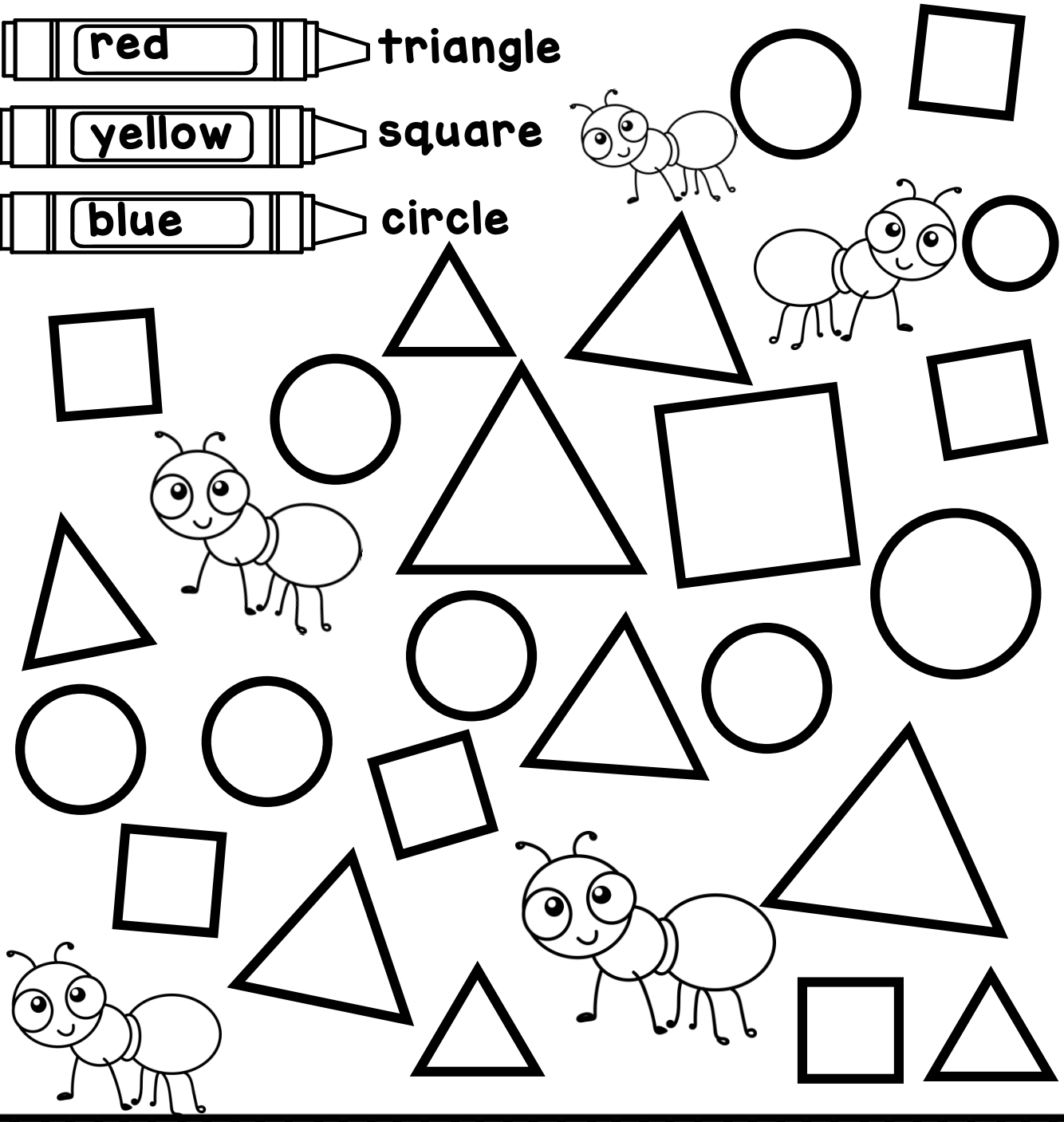

triangle

square

circle

miniaturemasterminds.com

Math Review

Name: _____ Date:_____

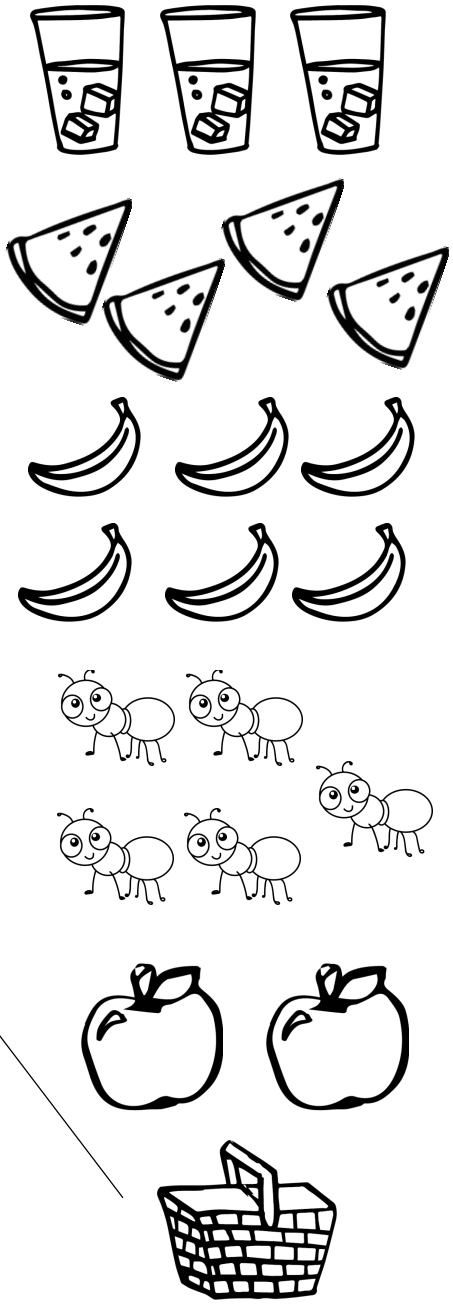

Draw a line to the correct number of pictures.

1

2

3

4

5

6

Math Review

Name: _____ Date:_____

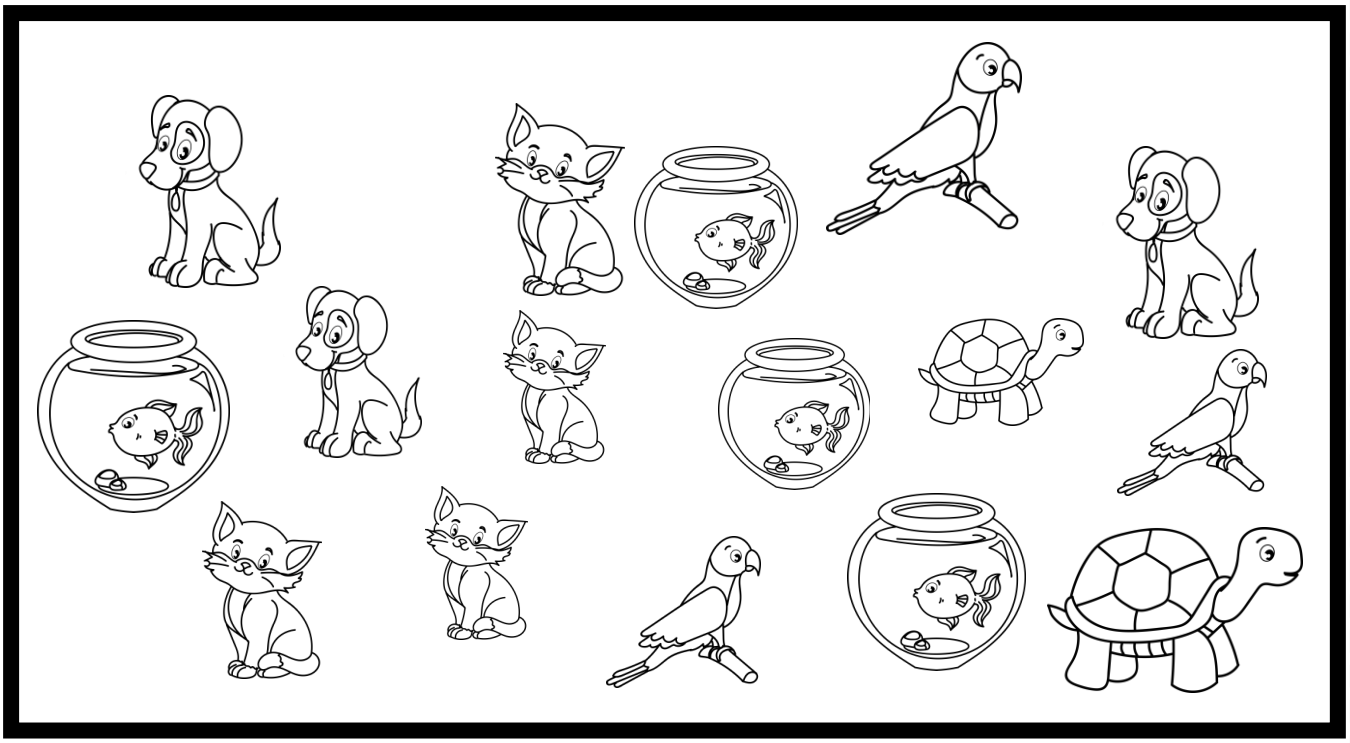

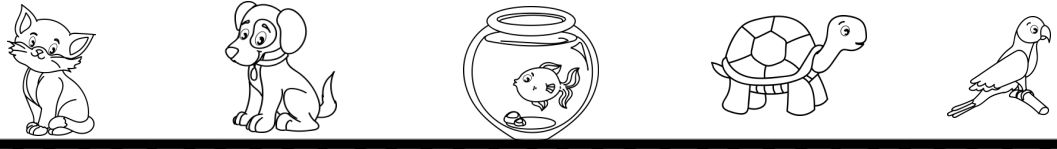

5					
4					
3					
2					
1					

miniaturemasterminds.com

Math Review

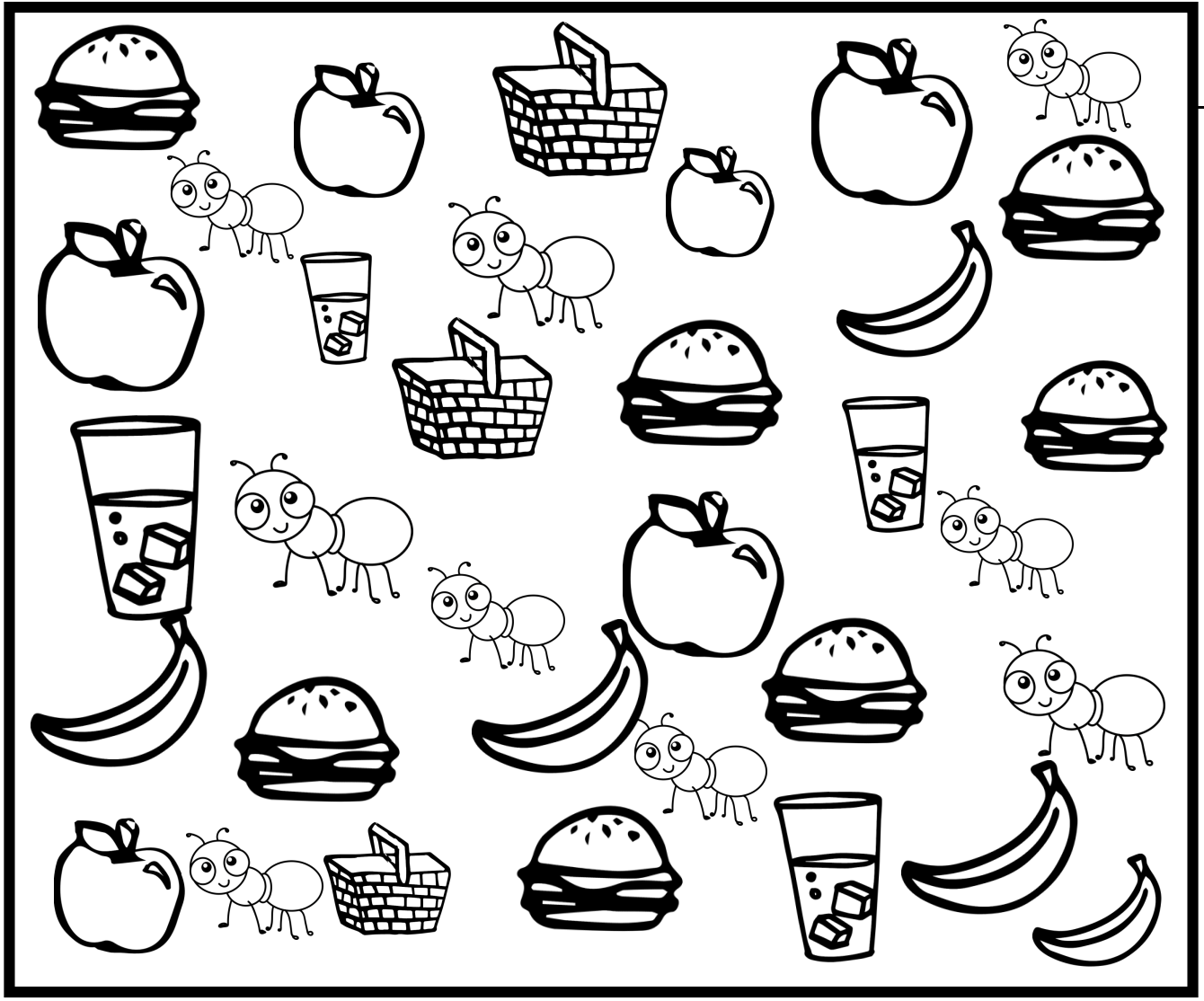

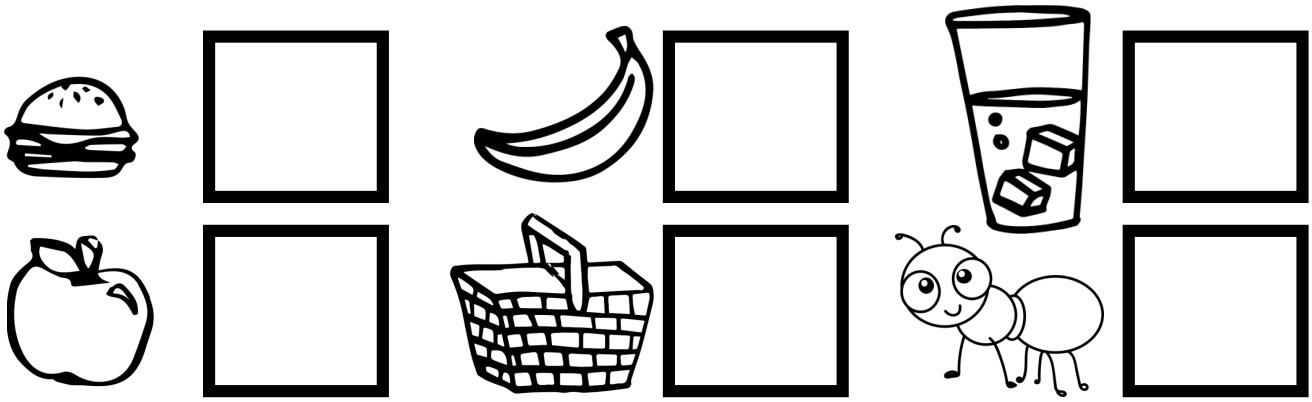

miniaturemasterminds.com

Math Review

Name: _____ Date:_____

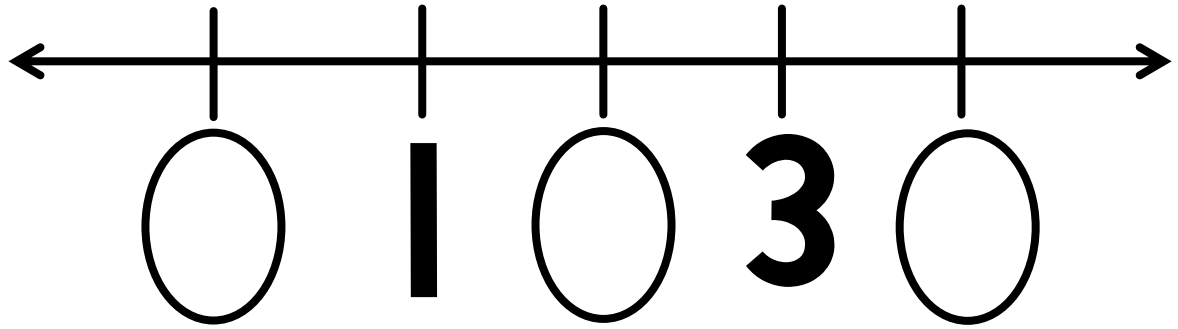

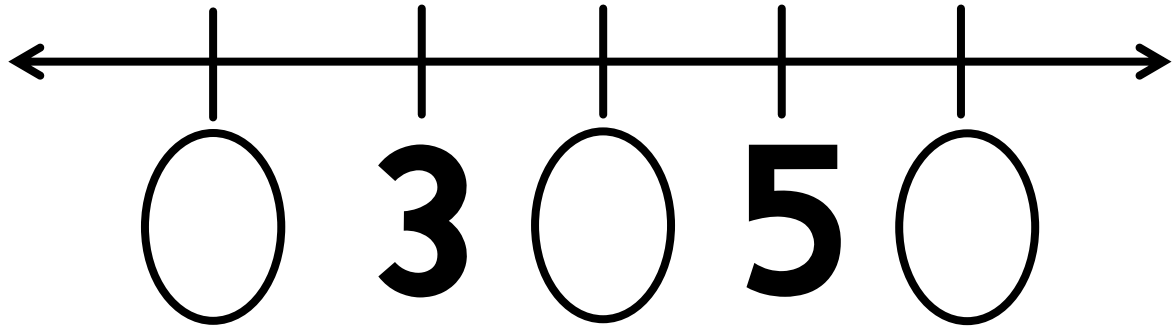

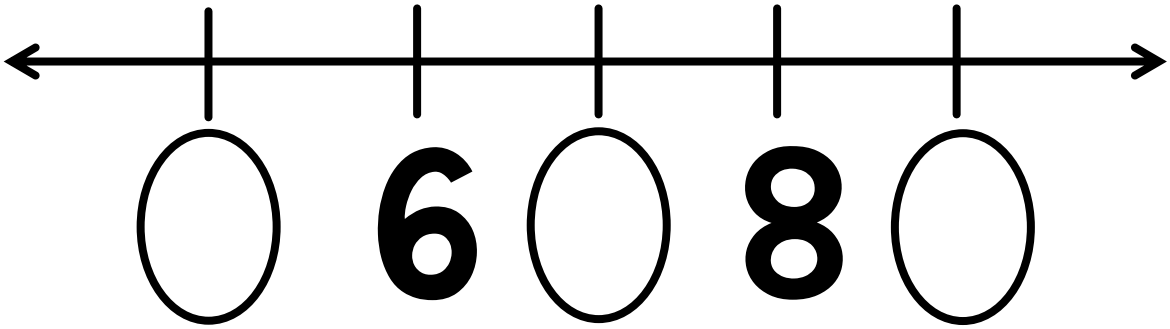

Fill in the missing numbers.

miniaturemasterminds.com

Math Review

Name: _____ Date:_____

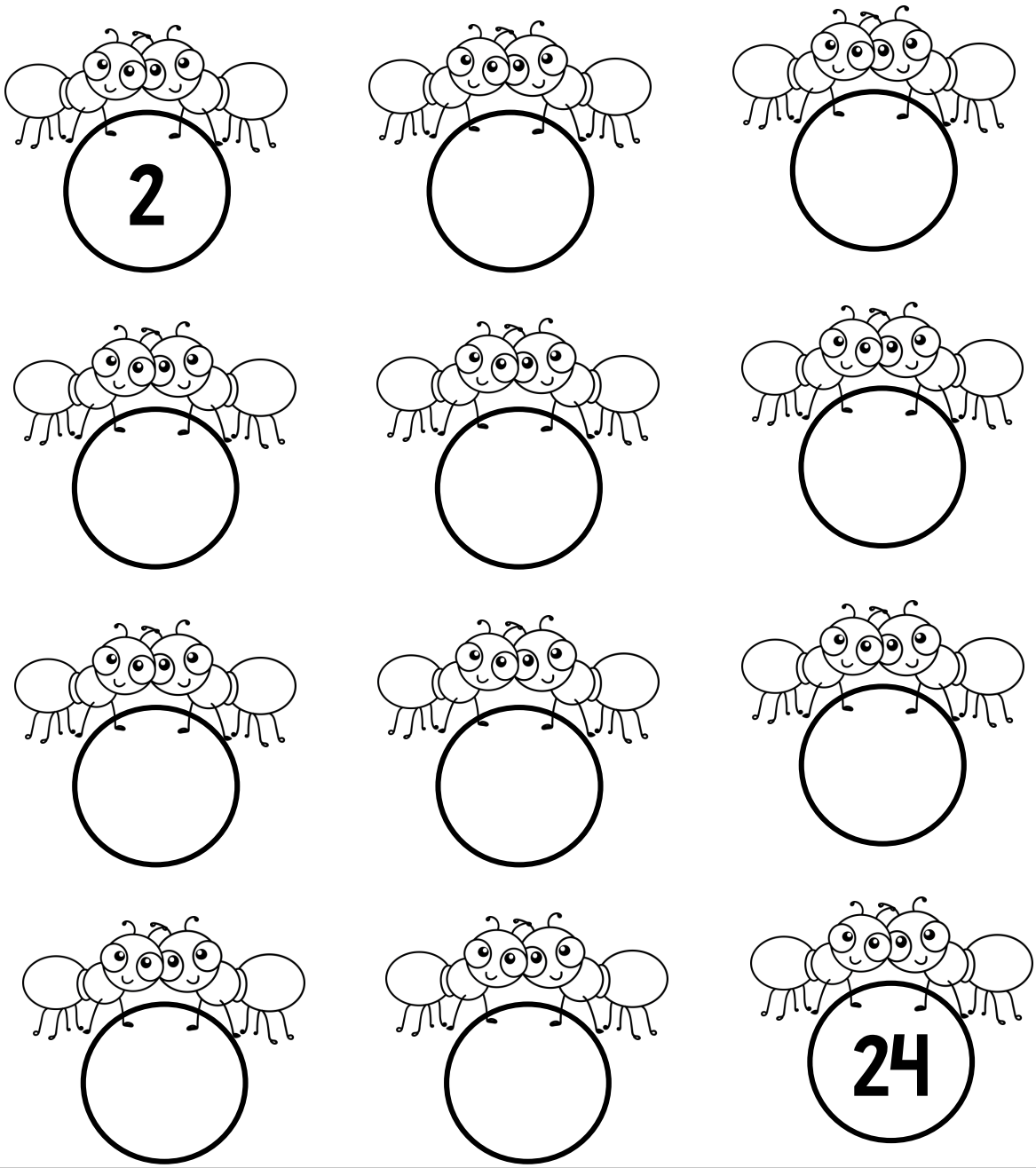

Count by 2.

miniaturemasterminds.com

Math Review

Name: _____ Date:_____

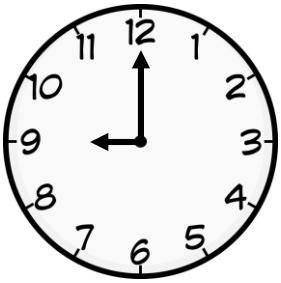

Fill in the time.

:

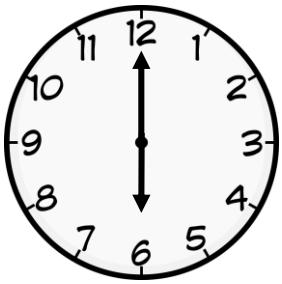

:

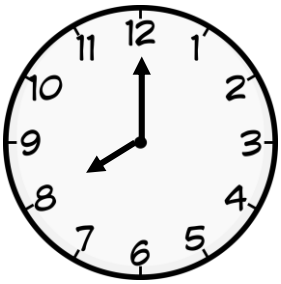

:

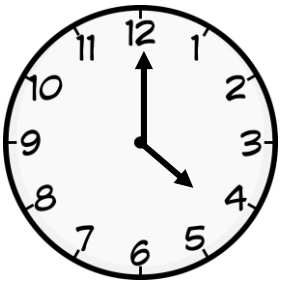

:

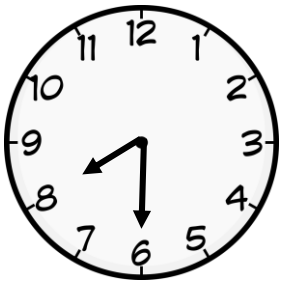

:

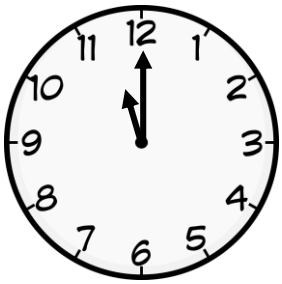

:

miniaturemasterminds.com

Math Review

Name: _____ Date:_____

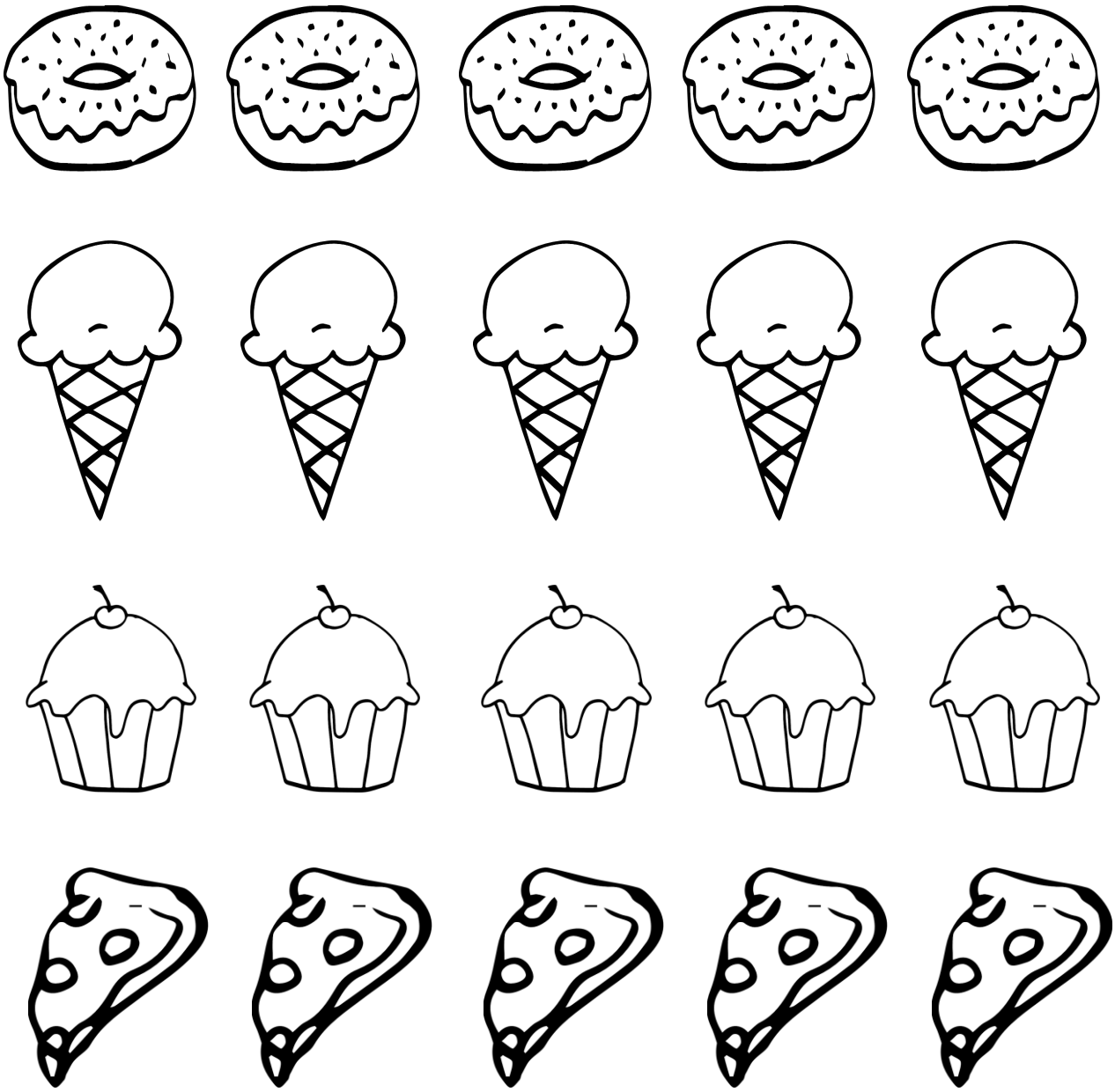

Color an ABAB pattern on each row.

miniaturemasterminds.com

Math Review

Name: _____ Date:_____

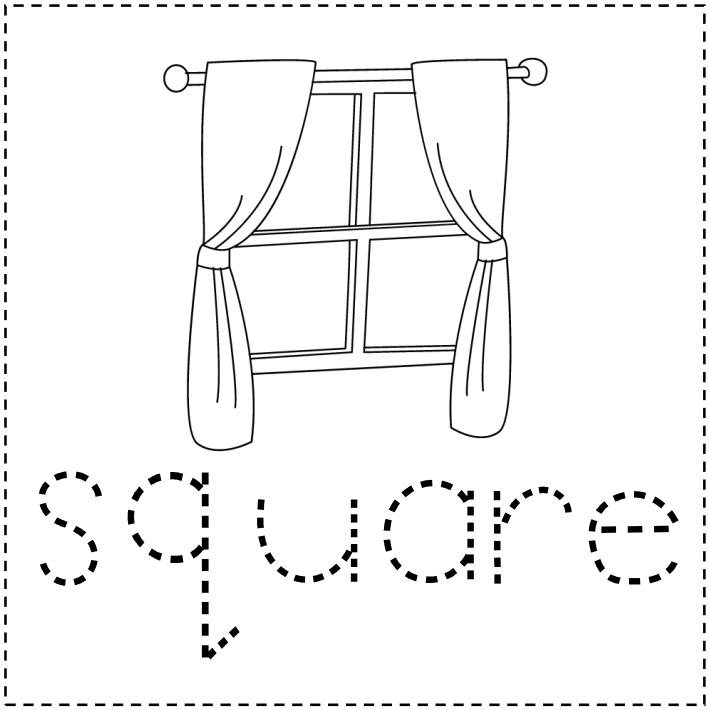

Trace the Shapes

Math Review

Name: _____ Date:_____

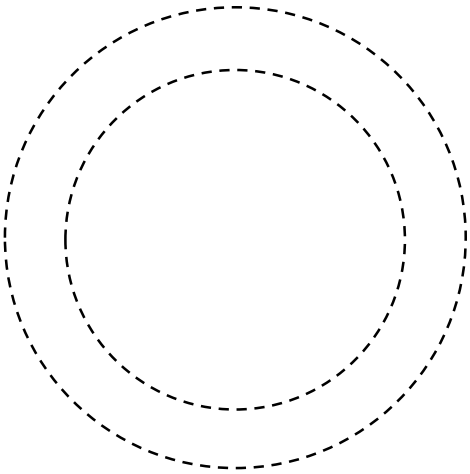

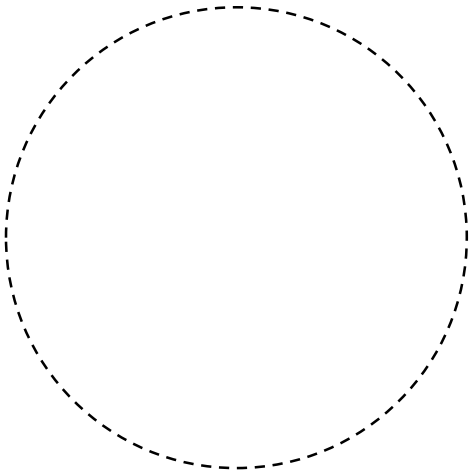

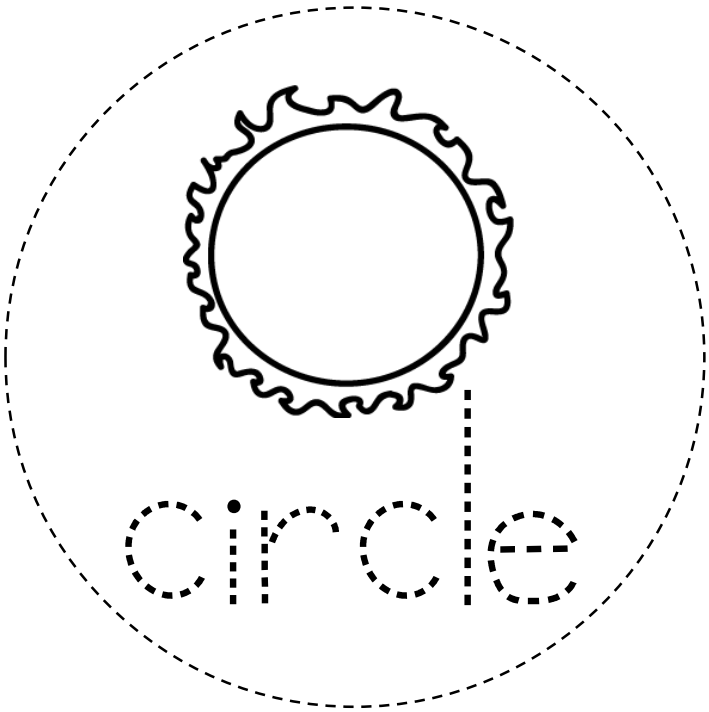

Trace the Shapes

miniaturemasterminds.com

Math Review

Name: _____ Date:_____

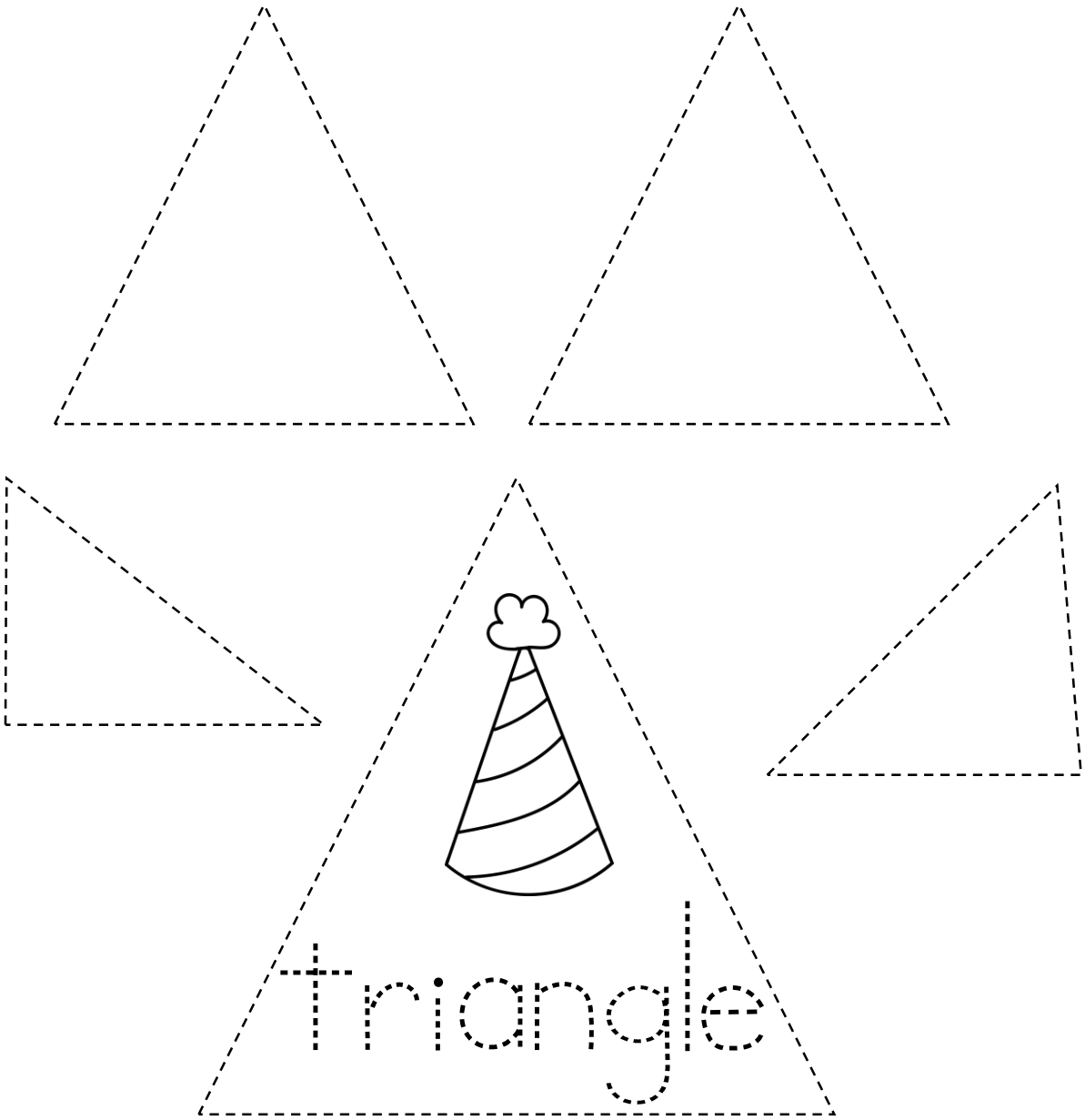

Trace the Shapes

Math Review

Name: _____ Date:_____

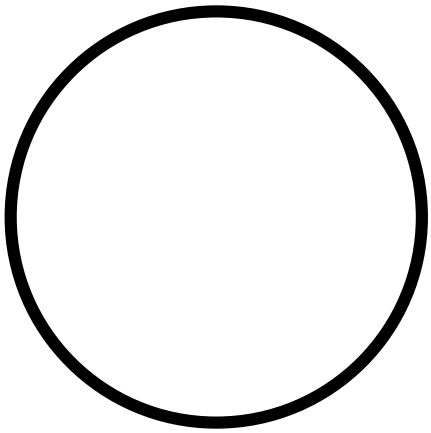

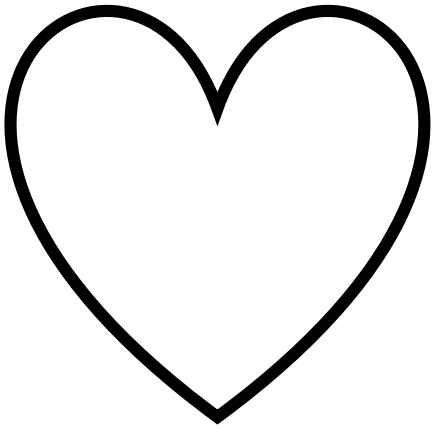

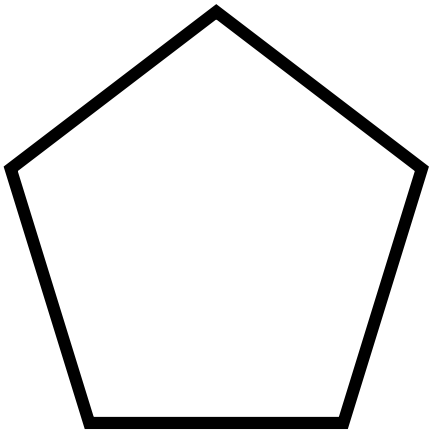

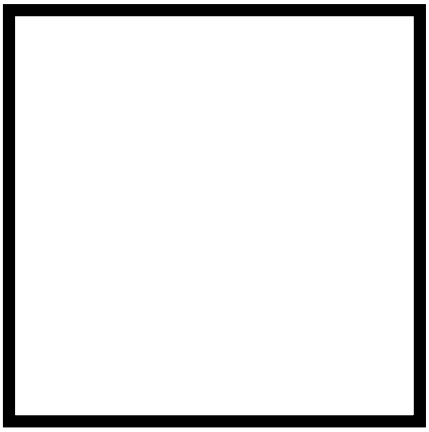

Draw a line and shade in ½ of each shape.

miniaturemasterminds.com

Math Review

Name: _____ Date:_____

Draw lines and shade in 1/3 of each shape.

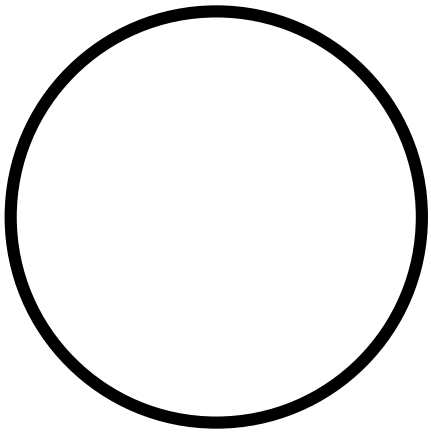

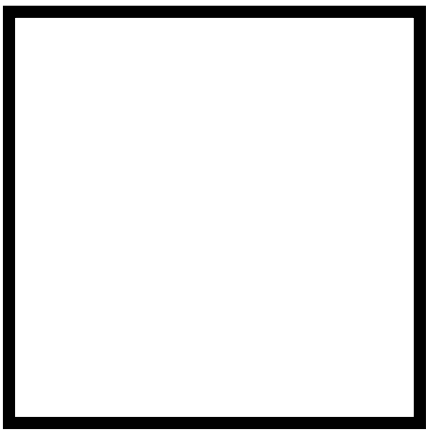

Draw lines and shade in 1/4 of each shape.

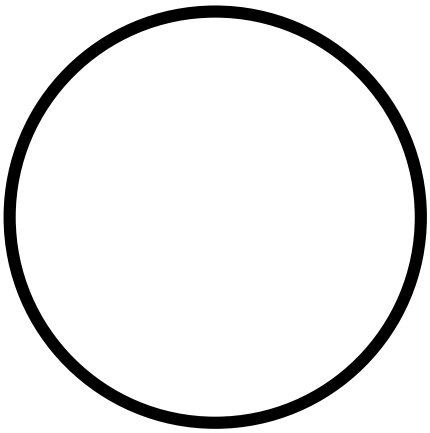

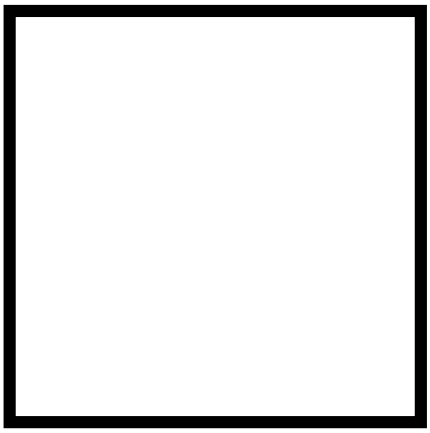

miniaturemasterminds.com

Math Review

Name: _____ Date:_____

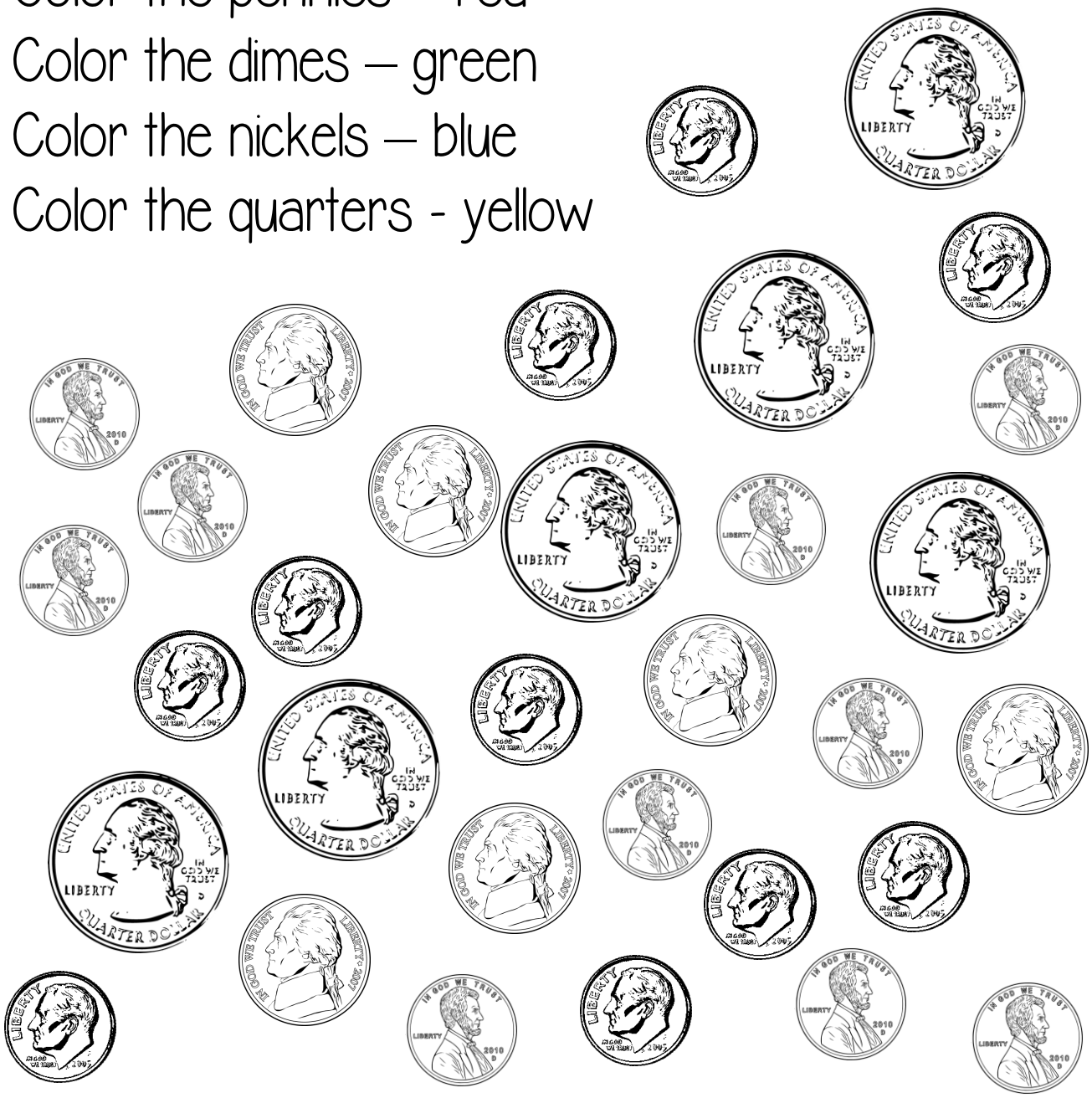

Color the pennies – red

Color the dimes – green

Color the nickels – blue

Color the quarters - yellow

Math Review

Name: _____ Date: _____

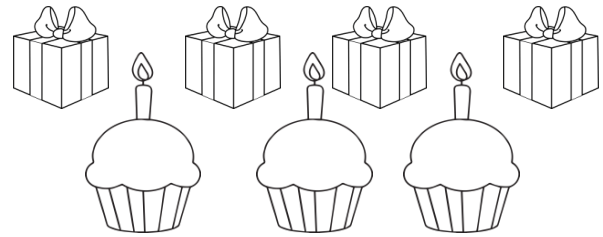

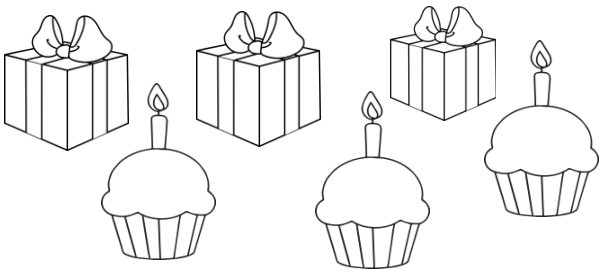

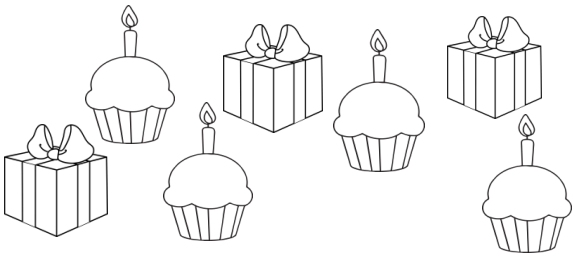

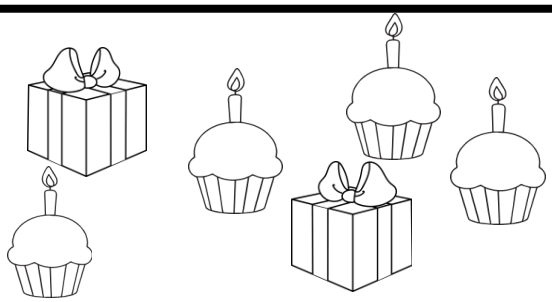

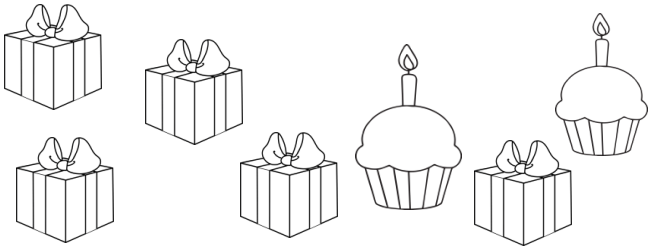

miniaturemasterminds.com

Math Review

Name: _____ Date:_____

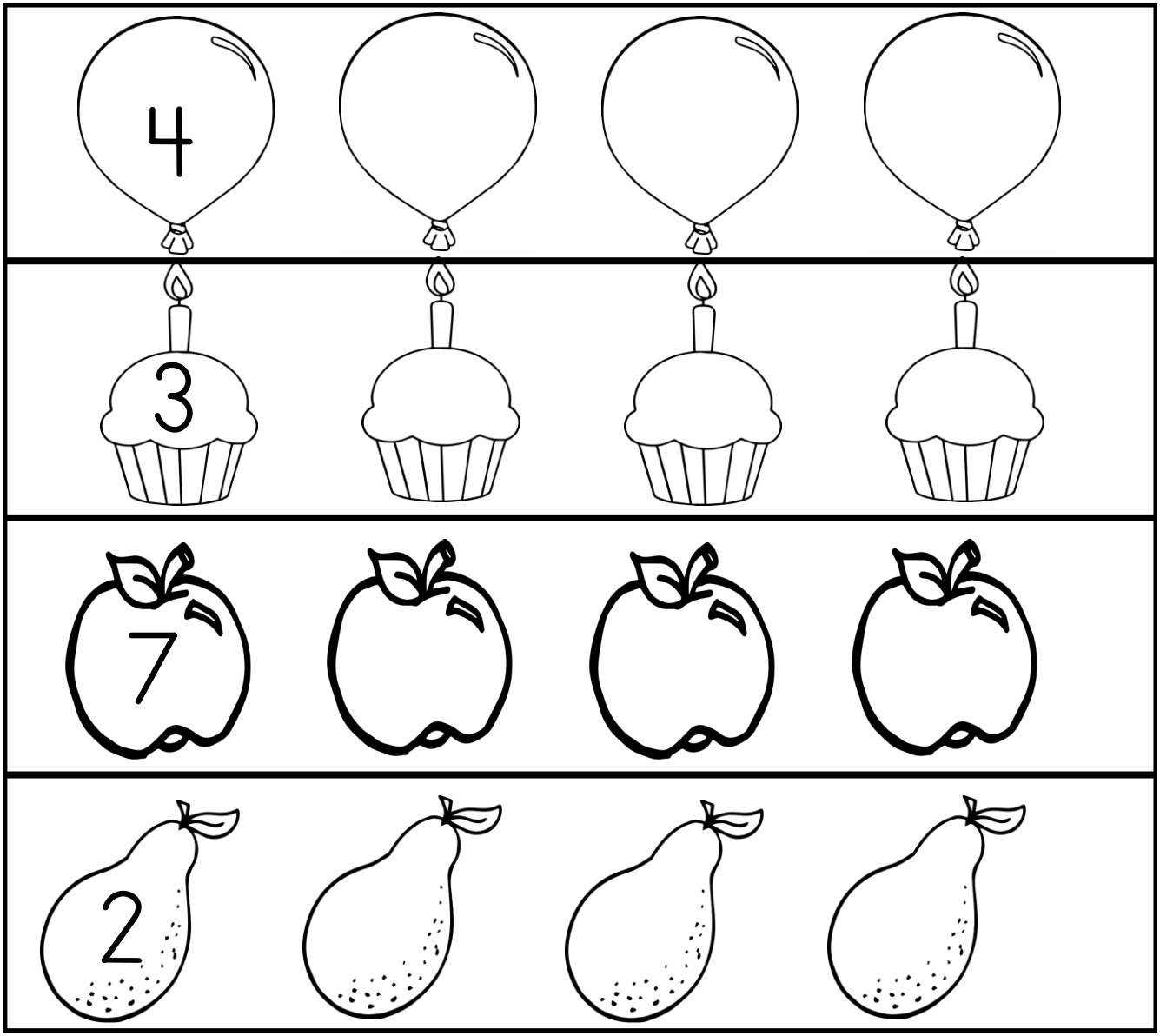

Write the next three numbers that come after each number.

miniaturemasterminds.com

Math Review

Name: _____ Date: _____

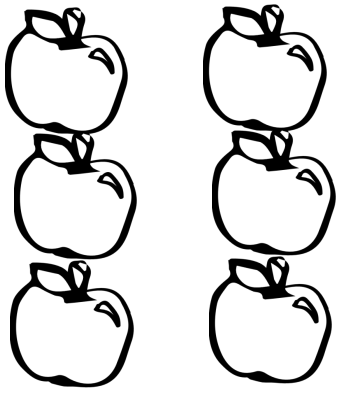

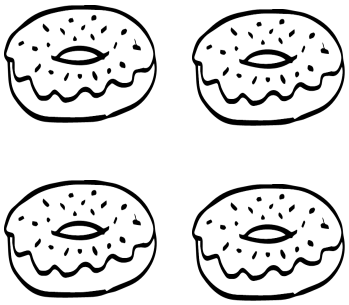

5

4

6

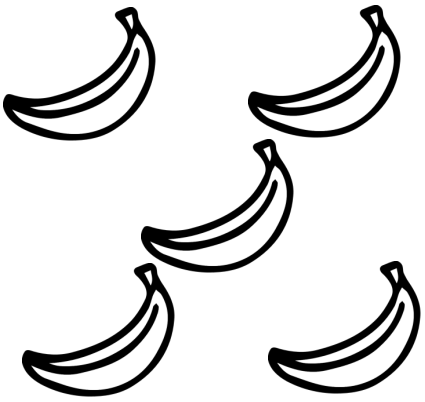

4

5

3

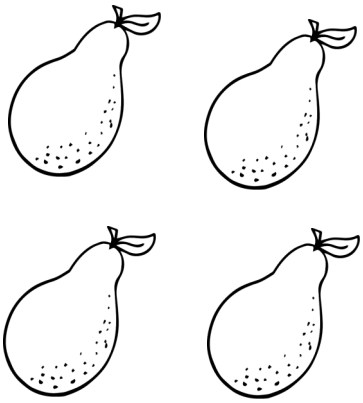

3

5

4

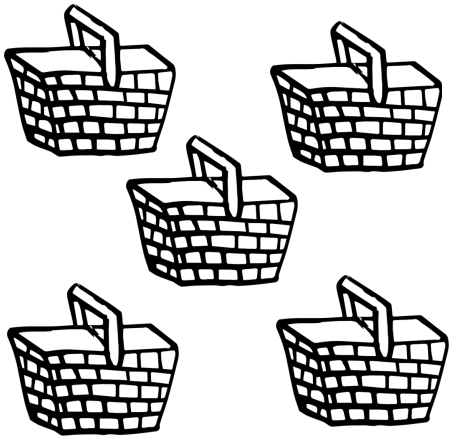

2

4

3

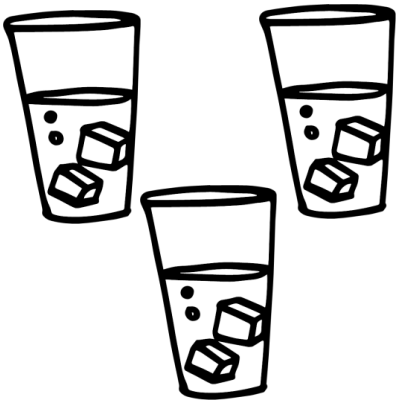

7

6

5

4

2

3

miniaturemasterminds.com

Math Review

Name: _____ Date: _____

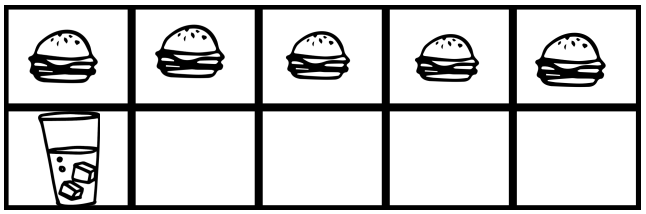

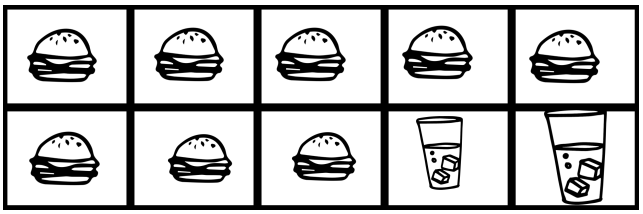

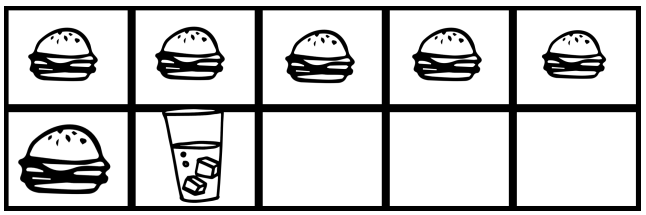

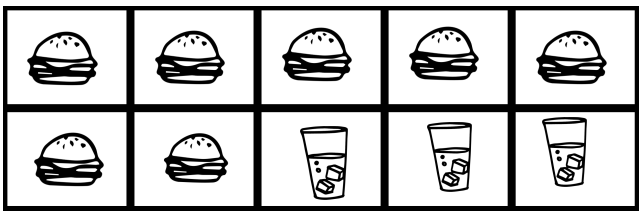

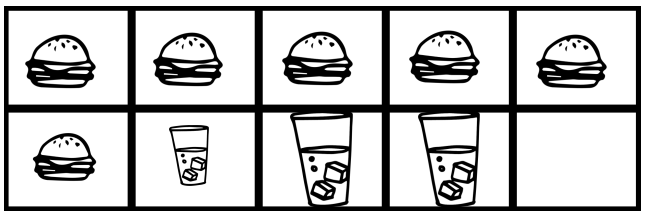

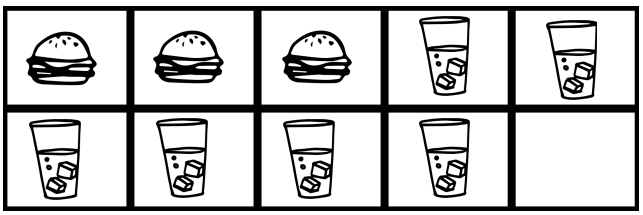

Write an addition sentence to match the ten frame.

Math Review

Name: _____ Date: _____

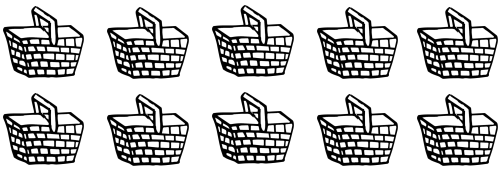

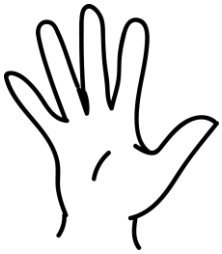

three

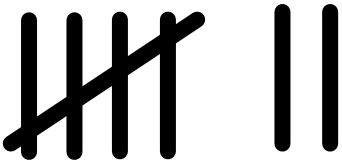

5

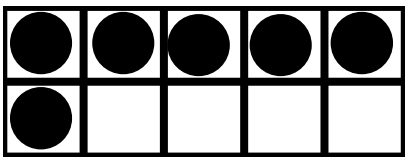

miniaturemasterminds.com

Math Review

Name: _____ Date: _____

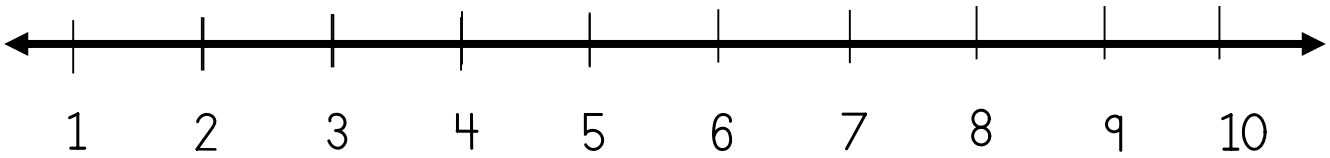

1	2	3
+9	+3	+1
4	7	2
+2	+2	+2
4	6	8
+3	+3	+2

miniaturemasterminds.com

Math Review

Name: _____ Date: _____

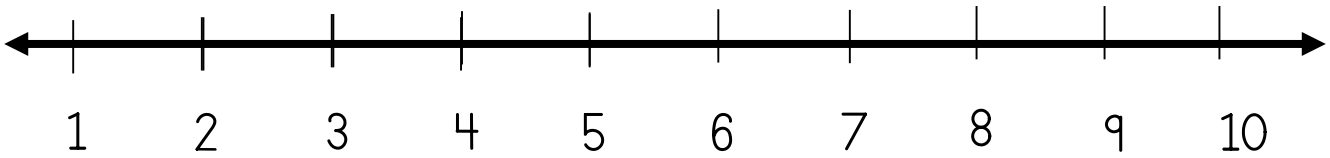

9	8	7
- 1	- 3	- 1
4	7	5
- 2	- 2	- 2
6	5	8
- 3	- 3	- 2

miniaturemasterminds.com

Math Review

Name: _____ Date: _____

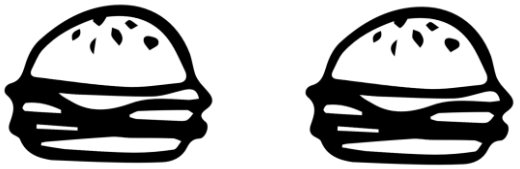

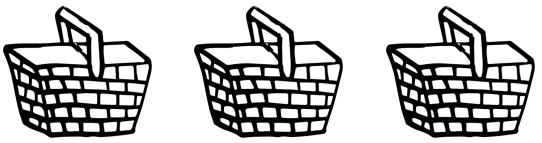

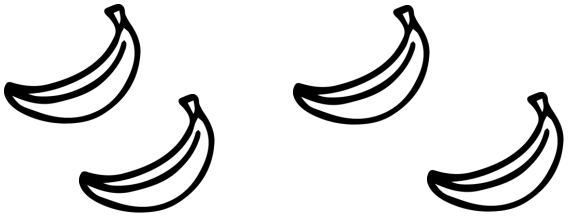

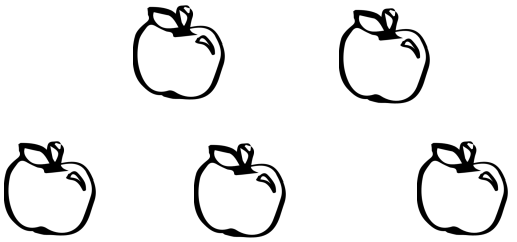

Draw 1 more. Write the new number in the box.

miniaturemasterminds.com